Conceitos básicos: INTEIRO - METADE

NÍvel I: Formas

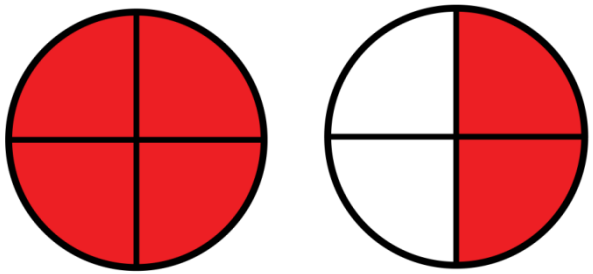

Contenido de https://educanea.wordpress.com/ | Material de distribución GRATUÍTA. PROHIBIDO su uso con FINES LUCRATIVOS
Autor pictogramas: Sergio Palao Procedencia: ARASAAC (http://arasaac.org) Licencia: CC (BY-NC-SA).

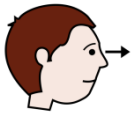

Olhe e aprenda.

INTEIRO

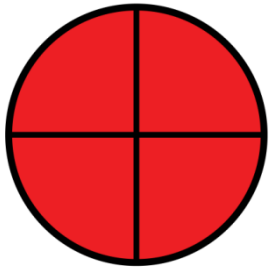

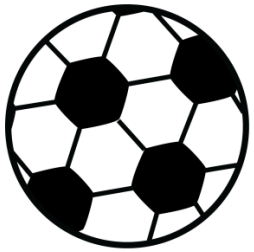

METADE

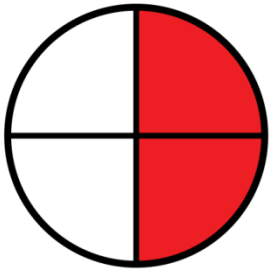

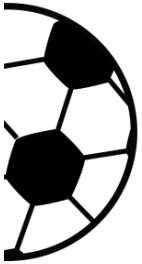

Contenido de https://educanea.wordpress.com/ | Material de distribución GRATUÍTA. PROHIBIDO su uso con FINES LUCRATIVOS
Autor pictogramas: Sergio Palao Procedencia: ARASAAC (http://arasaac.org) Licencia: CC (BY-NC-SA).

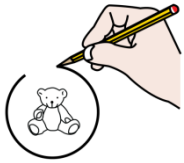

Circule a resposta correta:

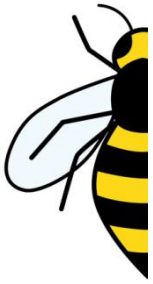

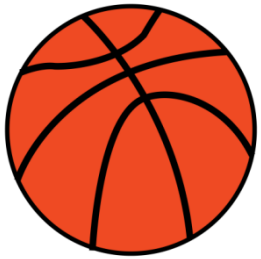

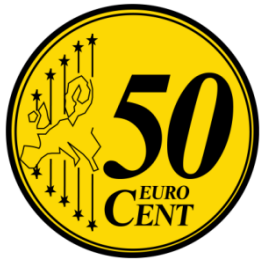

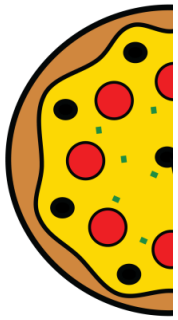

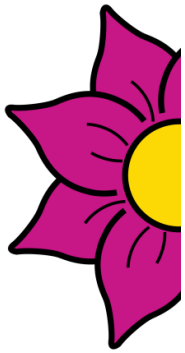

Contenido de https://educanea.wordpress.com/ | Material de distribución GRATUÍTA. PROHIBIDO su uso con FINES LUCRATIVOS
Autor pictogramas: Sergio Palao Procedencia: ARASAAC (http://arasaac.org) Licencia: CC (BY-NC-SA).

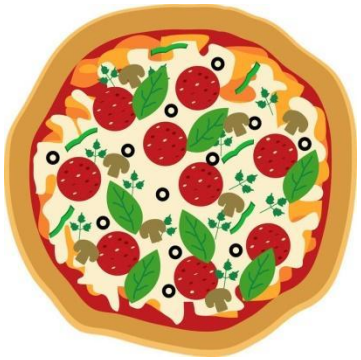

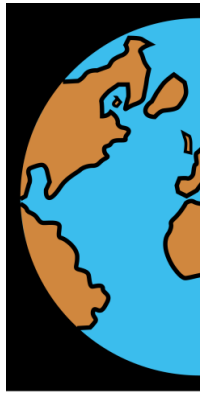

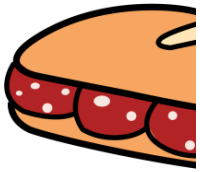

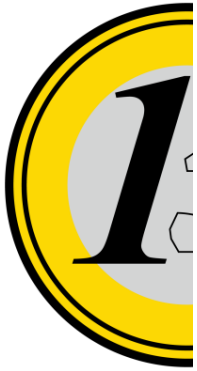

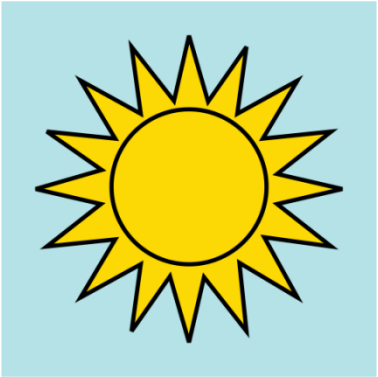

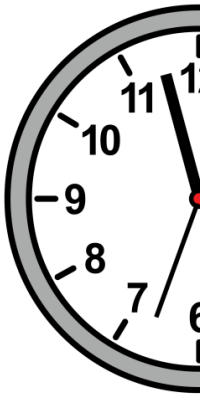

Contenido de https://educanea.wordpress.com/ | Material de distribución GRATUÍTA. PROHIBIDO su uso con FINES LUCRATIVOS
Autor pictogramas: Sergio Palao Procedencia: ARASAAC (http://arasaac.org) Licencia: CC (BY-NC-SA).

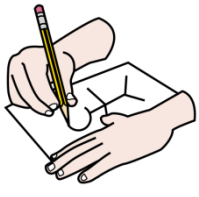

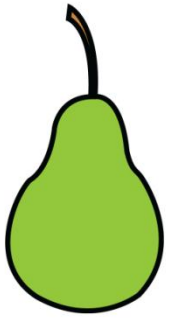

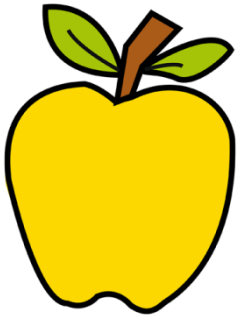

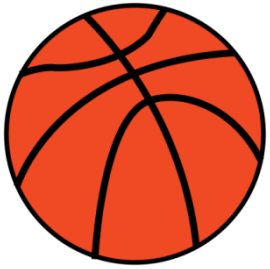

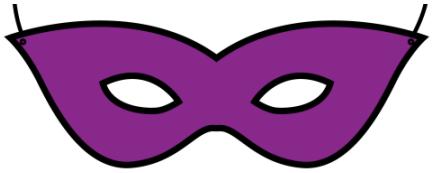

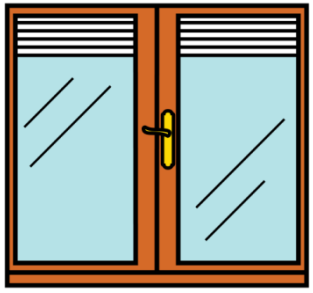

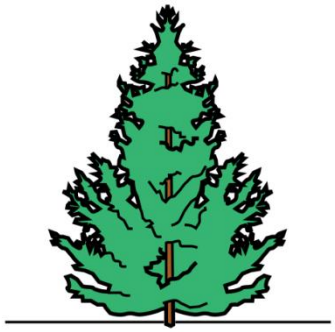

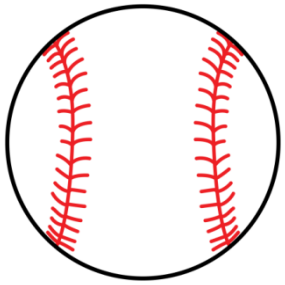

Faça uma linha reta para ver a metade dos objetos, como o exemplo:

Contenido de https://educanea.wordpress.com/ | Material de distribución GRATUÍTA. PROHIBIDO su uso con FINES LUCRATIVOS
Autor pictogramas: Sergio Palao Procedencia: ARASAAC (http://arasaac.org) Licencia: CC (BY-NC-SA).

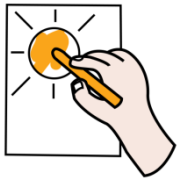

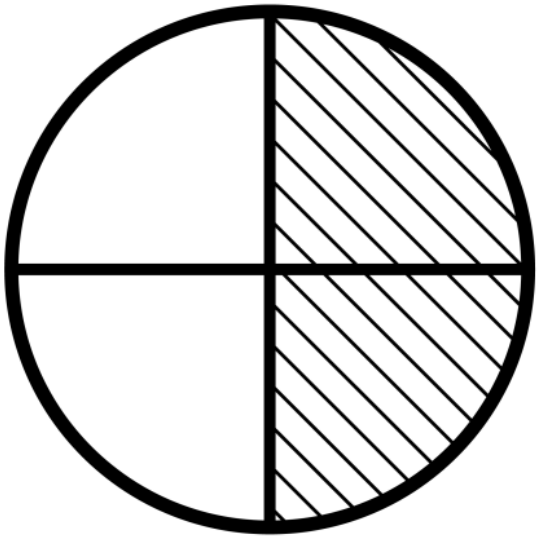

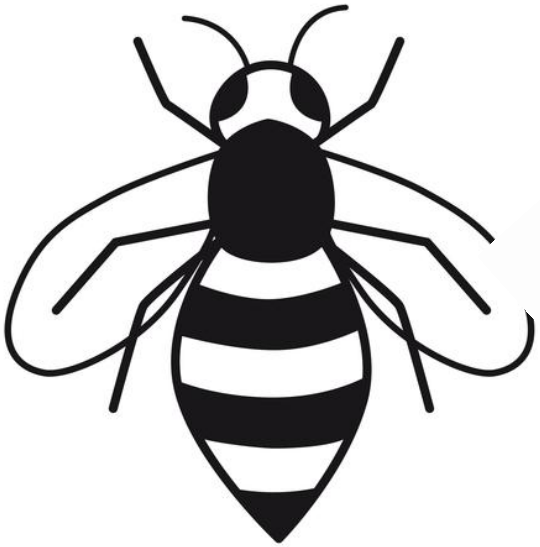

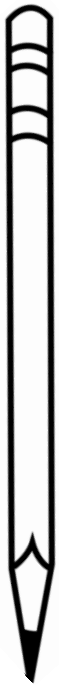

Pinte a metade dos objetos.

Contenido de https://educanea.wordpress.com/ | Material de distribución GRATUÍTA. PROHIBIDO su uso con FINES LUCRATIVOS
Autor pictogramas: Sergio Palao Procedencia: ARASAAC (http://arasaac.org) Licencia: CC (BY-NC-SA).

Contenido de https://educanea.wordpress.com/ | Material de distribución GRATUÍTA. PROHIBIDO su uso con FINES LUCRATIVOS
Autor pictogramas: Sergio Palao Procedencia: ARASAAC (http://arasaac.org) Licencia: CC (BY-NC-SA).

Conceitos básicos:
A METADE DE UM NÚMERO
Nível II

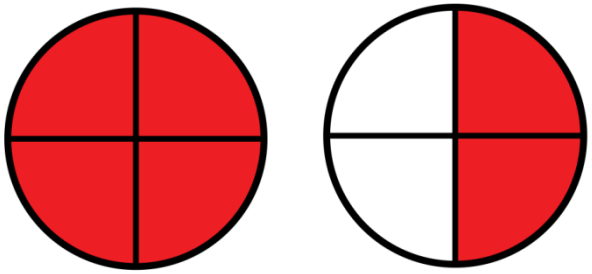

Contenido de https://educanea.wordpress.com/ | Material de distribución GRATUÍTA. PROHIBIDO su uso con FINES LUCRATIVOS
Autor pictogramas: Sergio Palao Procedencia: ARASAAC (http://arasaac.org) Licencia: CC (BY-NC-SA).

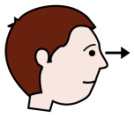

Olhe e aprenda.

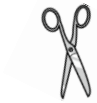

4

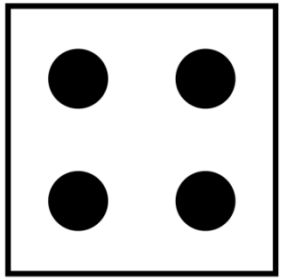

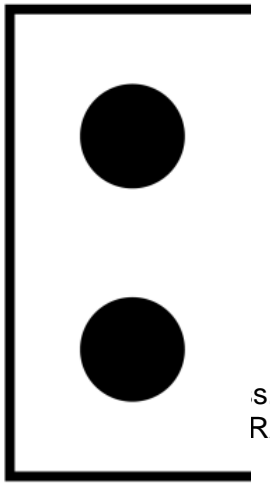

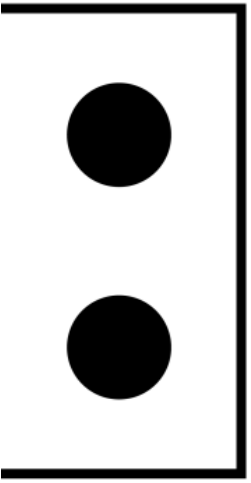

2

Contenido de https:/ s.com/ | Material de distribución IBIDO su uso con FINES LUCRATIVOS
Autor pictogramas: Sergio P RASAAC (http://arasaac.org) Lice).

2

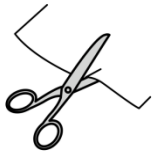

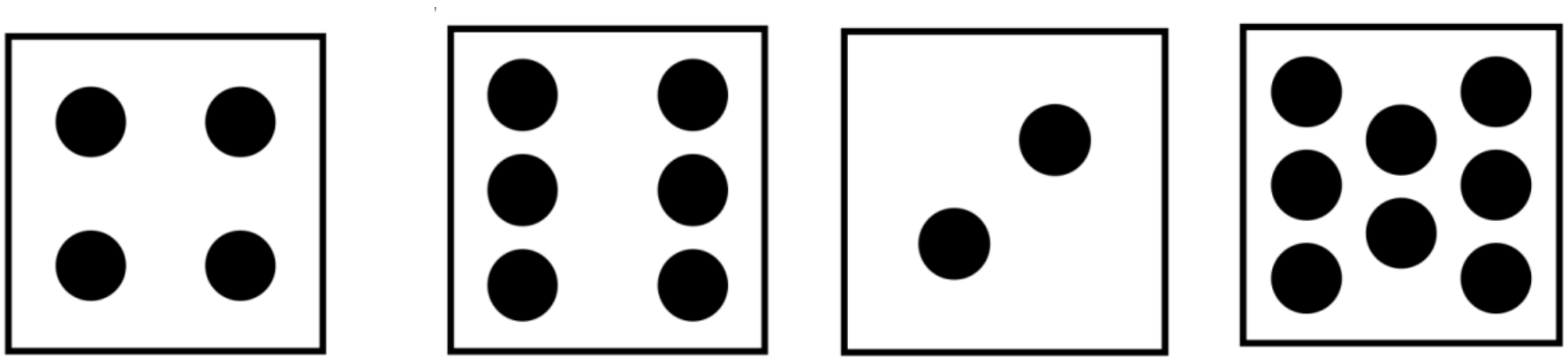

Recorte pela metade esses dados:

Contenido de https://educanea.wordpress.com/ | Material de distribución GRATUÍTA. PROHIBIDO su uso con FINES LUCRATIVOS
Autor pictogramas: Sergio Palao Procedencia: ARASAAC (http://arasaac.org) Licencia: CC (BY-NC-SA).

Contenido de https://educanea.wordpress.com/ | Material de distribución GRATUÍTA. PROHIBIDO su uso con FINES LUCRATIVOS
Autor pictogramas: Sergio Palao Procedencia: ARASAAC (http://arasaac.org) Licencia: CC (BY-NC-SA).

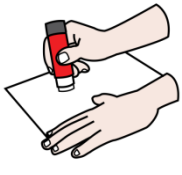

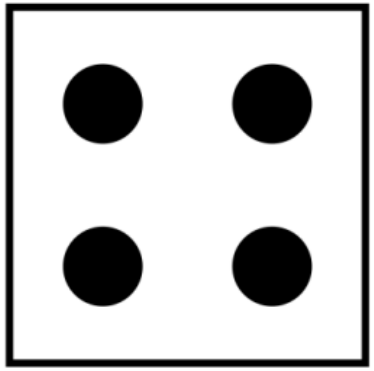

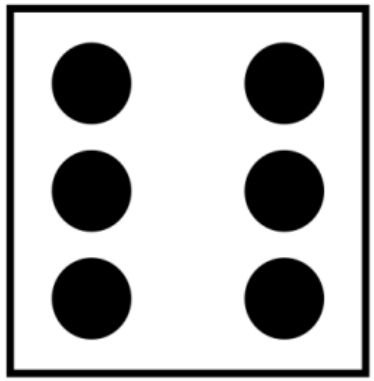

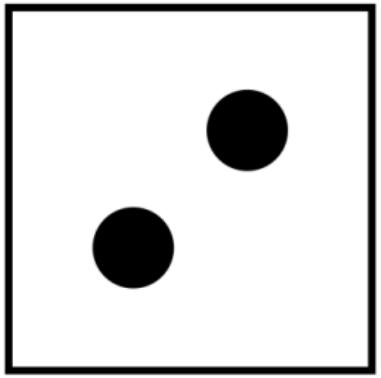

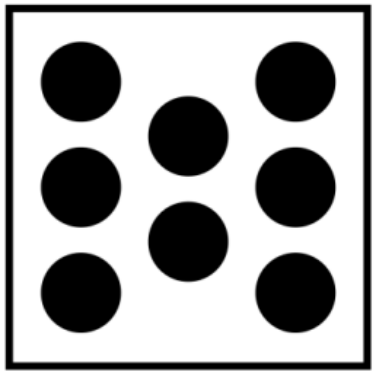

Pegue a metade dos dados:

Contenido de https://educanea.wordpress.com/ | Material de distribución GRATUÍTA. PROHIBIDO su uso con FINES LUCRATIVOS
Autor pictogramas: Sergio Palao Procedencia: ARASAAC (http://arasaac.org) Licencia: CC (BY-NC-SA).

Contenido de https://educanea.wordpress.com/ | Material de distribución GRATUÍTA. PROHIBIDO su uso con FINES LUCRATIVOS
Autor pictogramas: Sergio Palao Procedencia: ARASAAC (http://arasaac.org) Licencia: CC (BY-NC-SA).

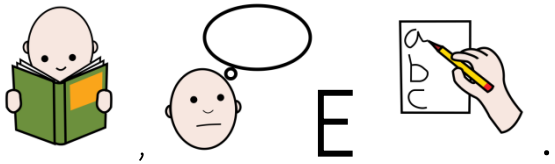

Leia, pense e escreva

Marta 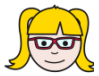 tem um bolo 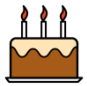 de **6** pedaços 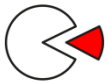 . Ontem 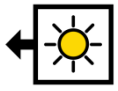 , Marta 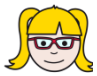

comeu 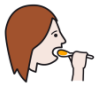 a metade 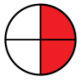 do bolo 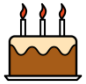 .

Quantos 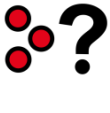 pedaços 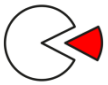 Marta 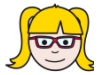 comeu 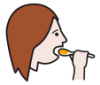 ontem? 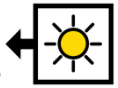

Contenido de https://educanea.wordpress.com/ | Material de distribución GRATUÍTA. PROHIBIDO su uso con FINES LUCRATIVOS
Autor pictogramas: Sergio Palao Procedencia: ARASAAC (http://arasaac.org) Licencia: CC (BY-NC-SA).

Resposta:

Quantos ? pedaços tem ? essa pizza ? Qual é a metade ?

Contenido de https://educanea.wordpress.com/ | Material de distribución GRATUÍTA. PROHIBIDO su uso con FINES LUCRATIVOS
Autor pictogramas: Sergio Palao Procedencia: ARASAAC (http://arasaac.org) Licencia: CC (BY-NC-SA).

Resposta:

Em uma sala de aula tem 14 meninos A metade tem ? bolas de futebol , e a outra metade tem ? bonecas .

Quantas ? bolas de futebol tem? ? Quantas ? bonecas tem ?

Metade de 14 ?

Separe as e as

Contenido de https://educanea.wordpress.com/ | Material de distribución GRATUÍTA. PROHIBIDO su uso con FINES LUCRATIVOS
Autor pictogramas: Sergio Palao Procedencia: ARASAAC (http://arasaac.org) Licencia: CC (BY-NC-SA).

Resposta:

Contenido de https://educanea.wordpress.com/ | Material de distribución GRATUÍTA. PROHIBIDO su uso con FINES LUCRATIVOS
Autor pictogramas: Sergio Palao Procedencia: ARASAAC (http://arasaac.org) Licencia: CC (BY-NC-SA).