Concepts de base : ENTIER-MOITIE

Niveau I: Formes

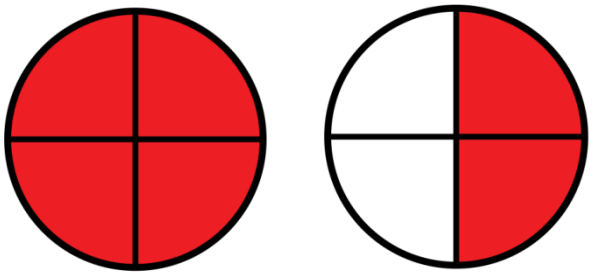

Contenido de https://educanea.wordpress.com/ | Material de distribución GRATUÍTA. PROHIBIDO su uso con FINES LUCRATIVOS
Autor pictogramas: Sergio Palao Procedencia: ARASAAC (http://arasaac.org) Licencia: CC (BY-NC-SA). Traduction: Lescaut Sophie

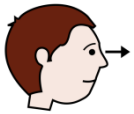

Observe et apprends.

ENTIER

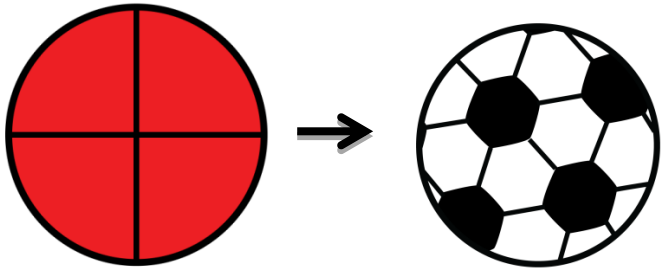

MOITIE

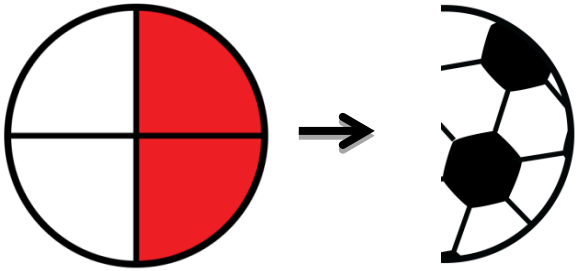

Contenido de https://educanea.wordpress.com/ | Material de distribución GRATUÍTA. PROHIBIDO su uso con FINES LUCRATIVOS
Autor pictogramas: Sergio Palao Procedencia: ARASAAC (http://arasaac.org) Licencia: CC (BY-NC-SA). Traduction: Lescaut Sophie

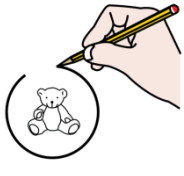

Entoure la bonne réponse :

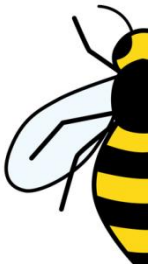

Entier/Moitié

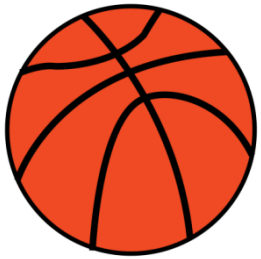

Entier/Moitié

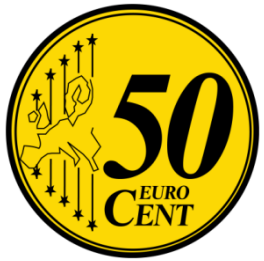

Entier/Moitié

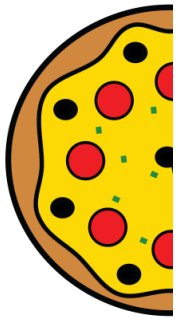

Entier/Moitié

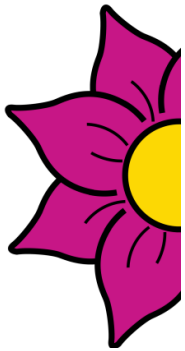

Entier/Moitié

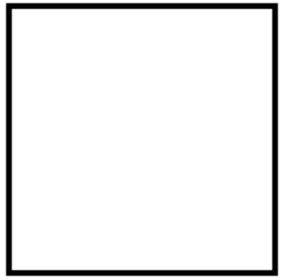

Entier/Moitié

Contenido de https://educanea.wordpress.com/ | Material de distribución GRATUÍTA. PROHIBIDO su uso con FINES LUCRATIVOS
Autor pictogramas: Sergio Palao Procedencia: ARASAAC (http://arasaac.org) Licencia: CC (BY-NC-SA). Traduction: Lescaut Sophie

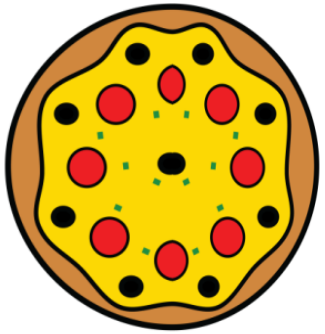

Entier/Moitié

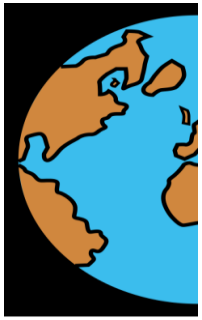

Entier/Moitié

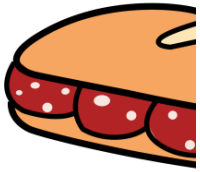

Entier/Moitié

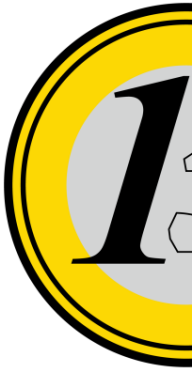

Entier/Moitié

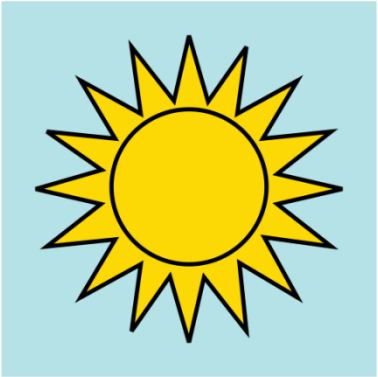

Entier/Moitié

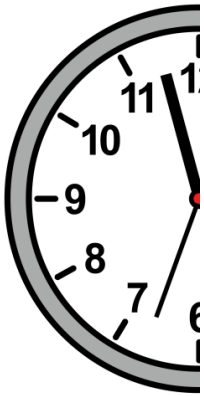

Entier/Moitié

Contenido de https://educanea.wordpress.com/ | Material de distribución GRATUÍTA. PROHIBIDO su uso con FINES LUCRATIVOS
Autor pictogramas: Sergio Palao Procedencia: ARASAAC (http://arasaac.org) Licencia: CC (BY-NC-SA). Traduction: Lescaut Sophie

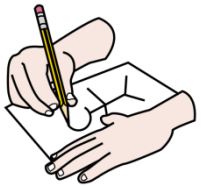

Dessine une ligne pour trouver la moitié de ces objets, comme dans l'exemple.

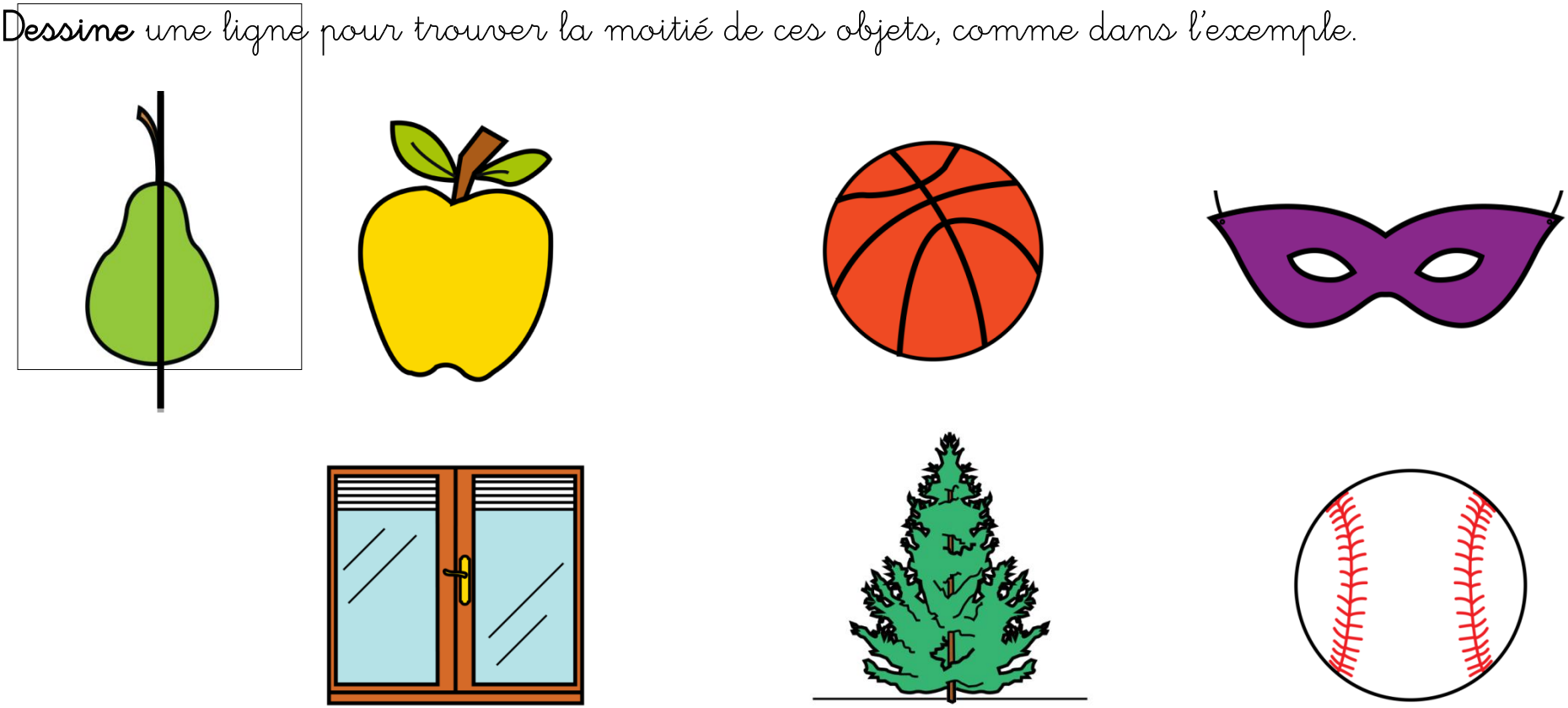

Contenido de https://educanea.wordpress.com/ | Material de distribución GRATUÍTA. PROHIBIDO su uso con FINES LUCRATIVOS
Autor pictogramas: Sergio Palao Procedencia: ARASAAC (http://arasaac.org) Licencia: CC (BY-NC-SA). Traduction: Lescaut Sophie

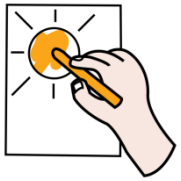

Colorie la moitié de ces dessins.

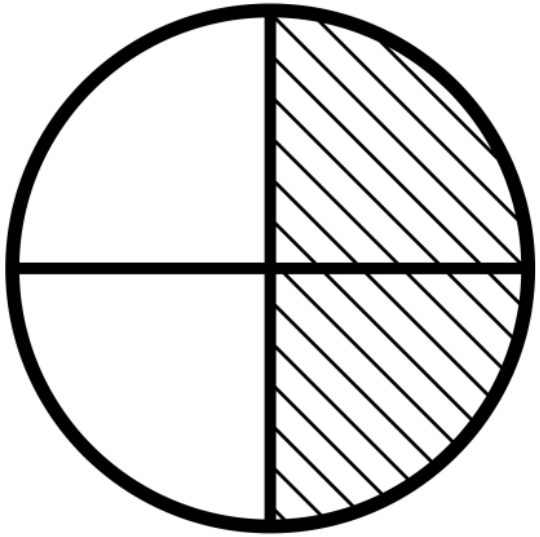

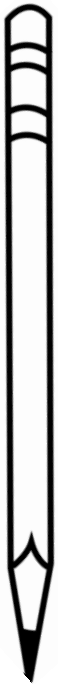

Contenido de https://educanea.wordpress.com/ | Material de distribución GRATUÍTA. PROHIBIDO su uso con FINES LUCRATIVOS
Autor pictogramas: Sergio Palao Procedencia: ARASAAC (http://arasaac.org) Licencia: CC (BY-NC-SA). Traduction: Lescaut Sophie

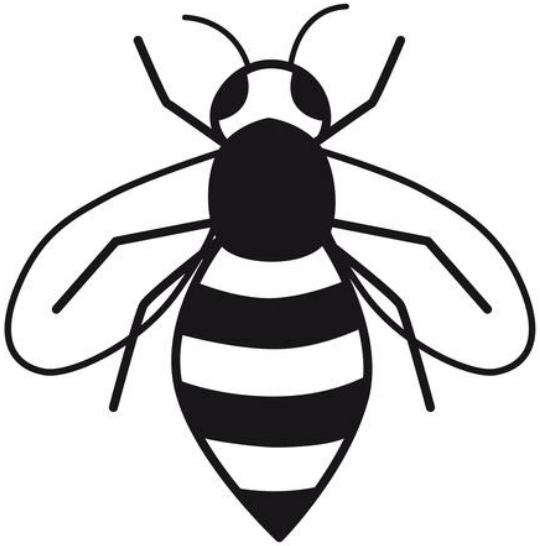

Concepts de base :
LA MOITIE D'UN NOMBRE

Contenido de https://educanea.wordpress.com/ | Material de distribución GRATUÍTA. PROHIBIDO su uso con FINES LUCRATIVOS
Autor pictogramas: Sergio Palao Procedencia: ARASAAC (http://arasaac.org) Licencia: CC (BY-NC-SA). Traduction: Lescaut Sophie

Niveau II

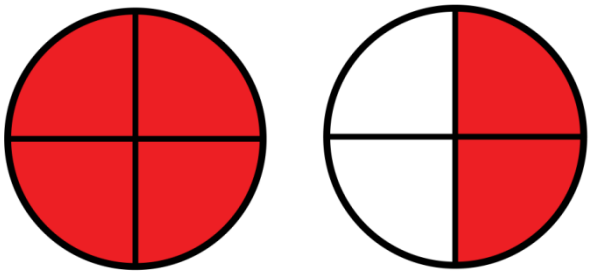

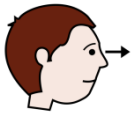

Observe et apprends.

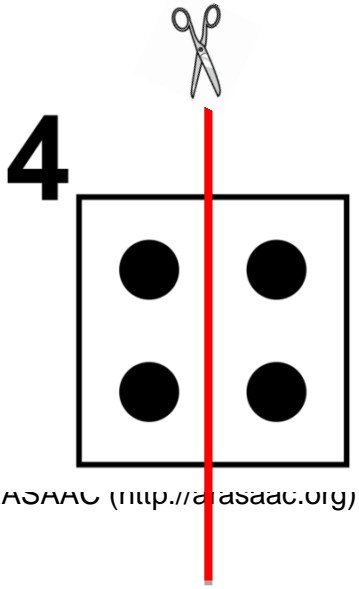

Contenido de https://educanea.wordpres ón GRATUÍTA. PROHIBIDO su uso con FINES LUCRATIVOS
Autor pictogramas: Sergio Palao Procedencia: ARASAAC (http://arasaac.org) Licencia: CC (BY-NC-SA). Traduction: Lescaut Sophie

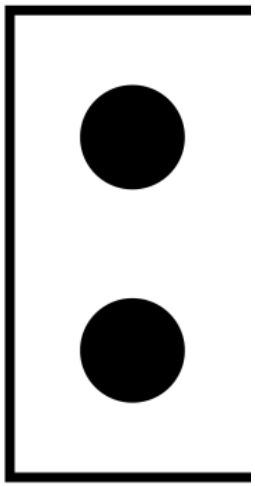

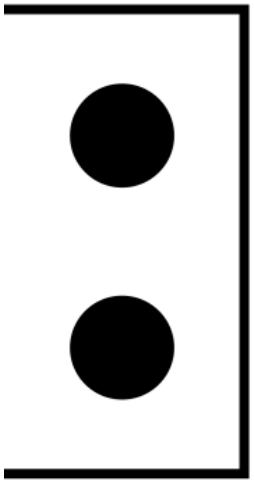

Combien y en a-t-il ?

2

Combien y en a-t-il ?

2

PAREIL

Contenido de https://educanea.wordpress.com/ | Material de distribución GRATUÍTA. PROHIBIDO su uso con FINES LUCRATIVOS
Autor pictogramas: Sergio Palao Procedencia: ARASAAC (http://arasaac.org) Licencia: CC (BY-NC-SA). Traduction: Lescaut Sophie

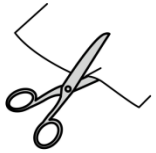

Coupe ces dés en deux moitiés égales.

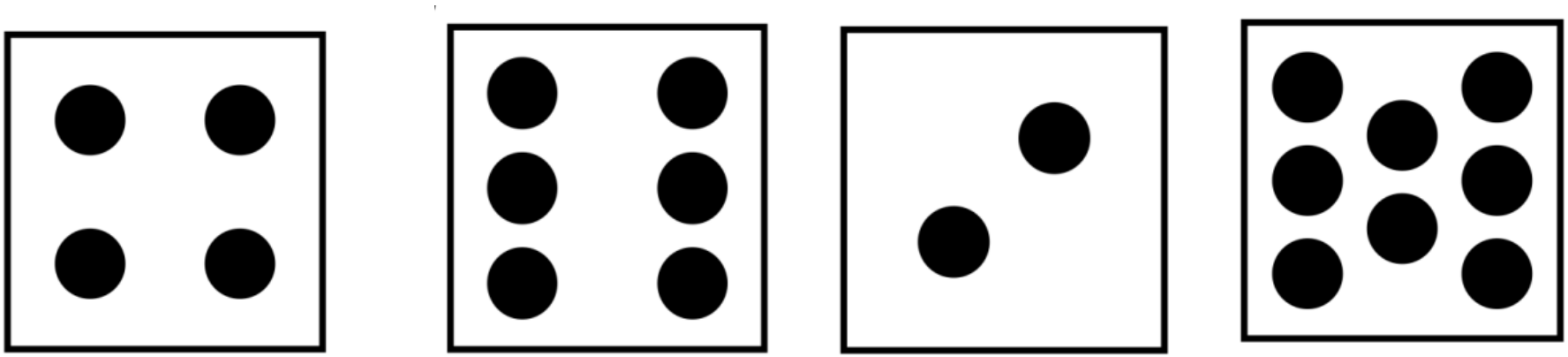

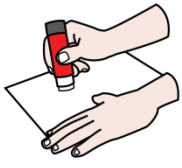

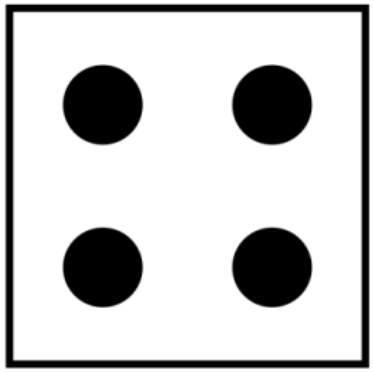

Colle les moitiés de dé.

Contenido de https://educanea.wordpress.com/ | Material de distribución GRATUÍTA. PROHIBIDO su uso con FINES LUCRATIVOS
Autor pictogramas: Sergio Palao Procedencia: ARASAAC (http://arasaac.org) Licencia: CC (BY-NC-SA). Traduction: Lescaut Sophie

MOITIE 1 ICI

MOITIE 2 ICI

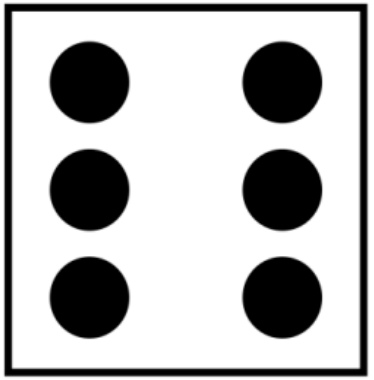

MOITIE 1 ICI

MOITIE 2 ICI

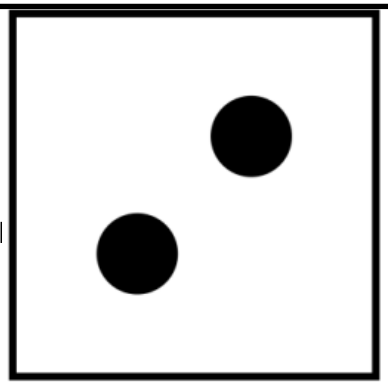

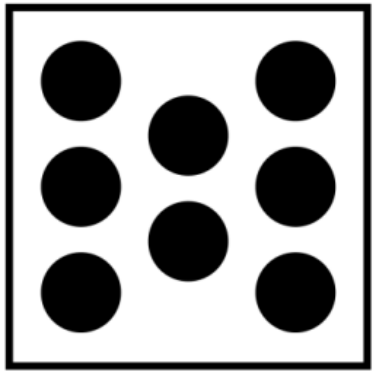

Contenido de | ı/ | Material de distribución GRATUÍTA. PR UCRATIVOS
Autor pictogramas: Se AC (http://arasaac.org) Licencia: CC (BY-NC ıie

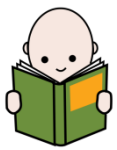
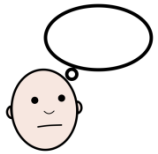
et
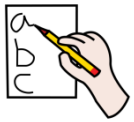

Contenido de https://educanea.wordpress.com/ | Material de distribución GRATUÍTA. PROHIBIDO su uso con FINES LUCRATIVOS
Autor pictogramas: Sergio Palao Procedencia: ARASAAC (http://arasaac.org) Licencia: CC (BY-NC-SA). Traduction: Lescaut Sophie

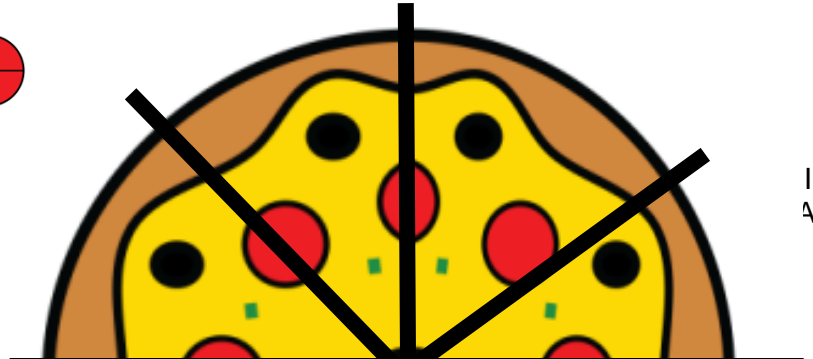

Lis, réfléchis et écris.

Marta a un gâteau de **6** parts. Hier, Marta a mangé la moitié du gâteau.

Combien de ? parts a mangé Marta hier ?

Solution:

Combien ? de parts contient ? cette nizza ?

Quelle est la moitié ? ?

Contenido de https://educane IBIDO su uso con FINES LUCRATIVOS
Autor pictogramas: Sergio Palao Proc A). Traduction: Lescaut Sophie

Solution:

Contenido de https://educanea.wordpress.com/ | Material de distribución GRATUÍTA. PROHIBIDO su uso con FINES LUCRATIVOS
Autor pictogramas: Sergio Palao Procedencia: ARASAAC (http://arasaac.org) Licencia: CC (BY-NC-SA). Traduction: Lescaut Sophie

Dans la classe il y a 14 élèves. La moitié a ? des ballons de foot, y l'autre moitié a ? des poupées. Combien ? de ballons de foot y a-t-il ? Combien ? de poupées y a-t-il ?

Indice

La moitié de 14 ?

Dessine les et les

Solution:

Contenido de https://educanea.wordpress.com/ | Material de distribución GRATUÍTA. PROHIBIDO su uso con FINES LUCRATIVOS
Autor pictogramas: Sergio Palao Procedencia: ARASAAC (http://arasaac.org) Licencia: CC (BY-NC-SA). Traduction: Lescaut Sophie