Основни поими:

ЦЕЛА-ПОЛОВИНА

Ниво I: Форми

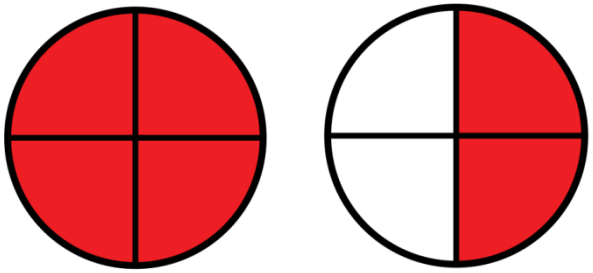

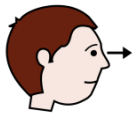

Гледајте и учете.

Contenido de https://educanea.wordpress.com/ | Material de distribución GRATUÍTA. PROHIBIDO su uso con FINES LUCRATIVOS
Autor pictogramas: Sergio Palao Procedencia: ARASAAC (http://arasaac.org) Licencia: CC (BY-NC-SA). Превод: Фанија Блажевска

целина

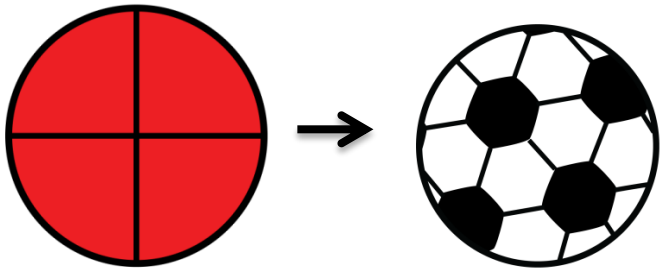

половина

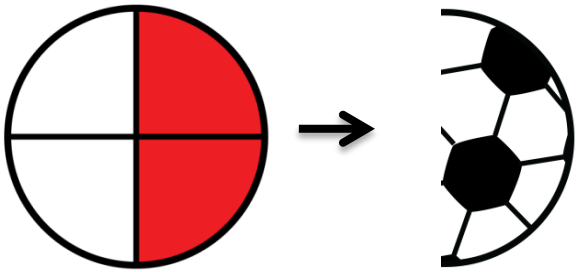

Contenido de https://educanea.wordpress.com/ | Material de distribución GRATUÍTA. PROHIBIDO su uso con FINES LUCRATIVOS
Autor pictogramas: Sergio Palao Procedencia: ARASAAC (http://arasaac.org) Licencia: CC (BY-NC-SA). Превод: Фанија Блажевска

Заокружи го точниот одговор:

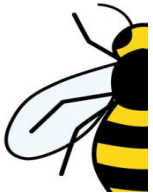

цело/половина

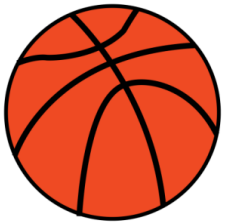

Цело / половина

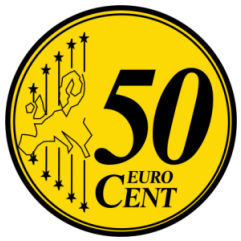

Цело / половина

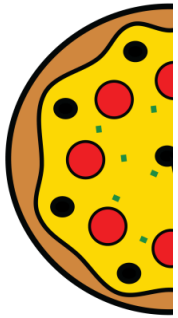

Цело / половина

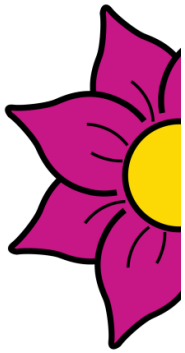

Цело / половина

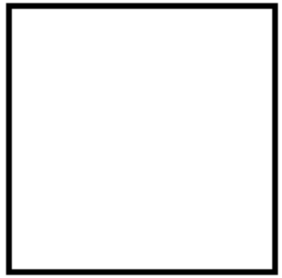

Цело / половина

Contenido de https://educanea.wordpress.com/ | Material de distribución GRATUÍTA. PROHIBIDO su uso con FINES LUCRATIVOS
Autor pictogramas: Sergio Palao Procedencia: ARASAAC (http://arasaac.org) Licencia: CC (BY-NC-SA). Превод: Фанија Блажевска

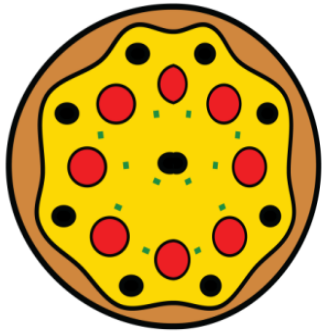

Цело / половина

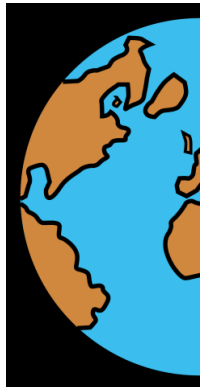

Цело / половина

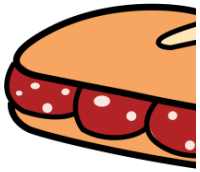

Цело / половина

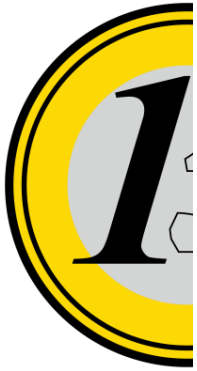

Цело / половина

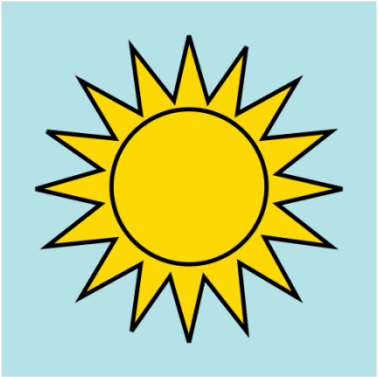

Цело / половина

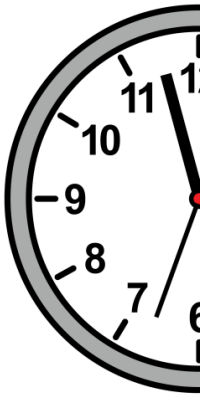

Цело / половина

Contenido de https://educanea.wordpress.com/ | Material de distribución GRATUÍTA. PROHIBIDO su uso con FINES LUCRATIVOS
Autor pictogramas: Sergio Palao Procedencia: ARASAAC (http://arasaac.org) Licencia: CC (BY-NC-SA). Превод: Фанија Блажевска

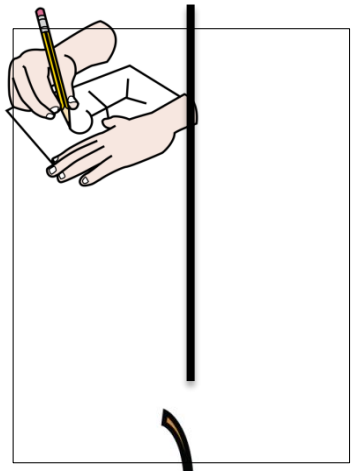

Нацртајте права линија за да видите половина од овие предмети, како во примерот.

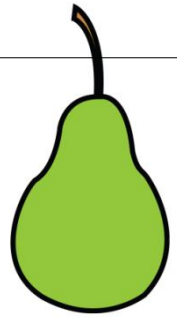

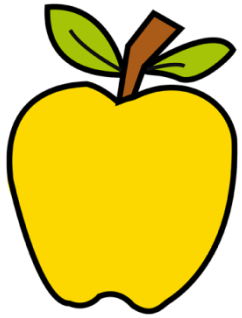

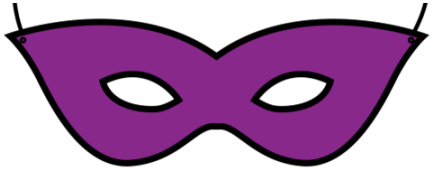

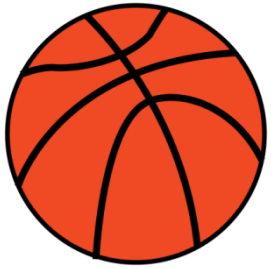

Contenido de https://educanea.wordpress.com/ | Material de distribución GRATUÍTA. PROHIBIDO su uso con FINES LUCRATIVOS
Autor pictogramas: Sergio Palao Procedencia: ARASAAC (http://arasaac.org) Licencia: CC (BY-NC-SA). Превод: Фанија Блажевска

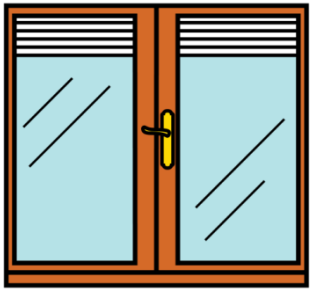

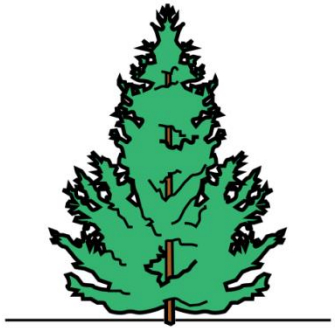

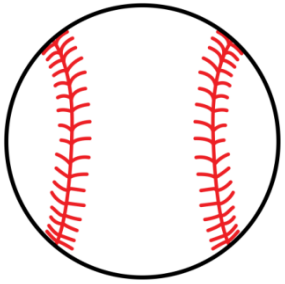

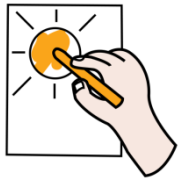

Обојте половина од овие цртежи.

Contenido de https://educanea.wordpress.com/ | Material de distribución GRATUÍTA. PROHIBIDO su uso con FINES LUCRATIVOS
Autor pictogramas: Sergio Palao Procedencia: ARASAAC (http://arasaac.org) Licencia: CC (BY-NC-SA). Превод: Фанија Блажевска

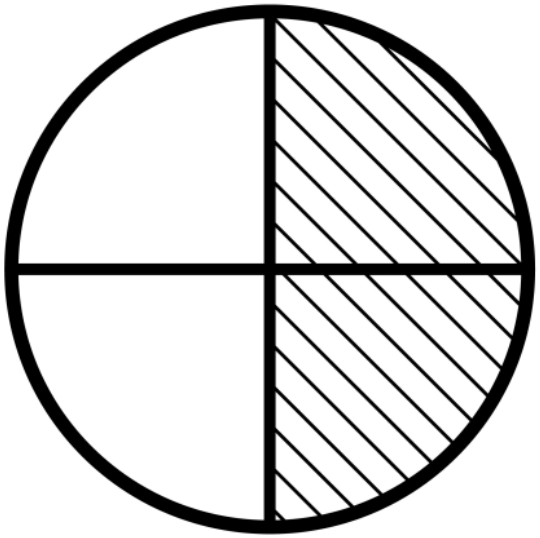

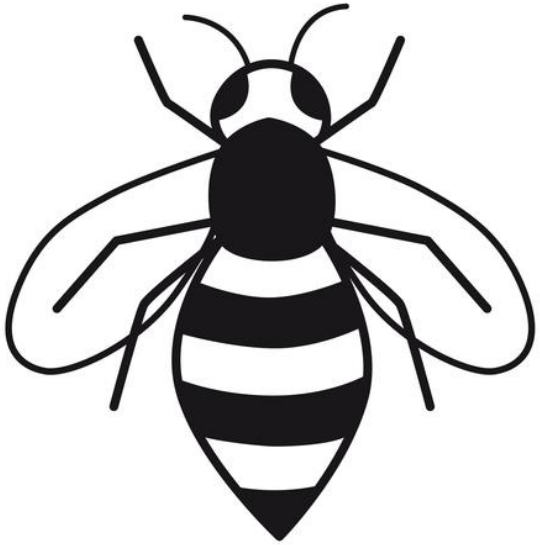

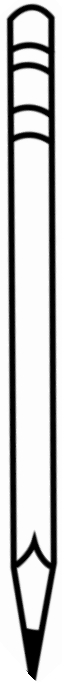

Основни концепти:

ПОЛОВИНА БРОЈ – ниво 2

Contenido de https://educanea.wordpress.com/ | Material de distribución GRATUÍTA. PROHIBIDO su uso con FINES LUCRATIVOS
Autor pictogramas: Sergio Palao Procedencia: ARASAAC (http://arasaac.org) Licencia: CC (BY-NC-SA). Превод: Фанија Блажевска

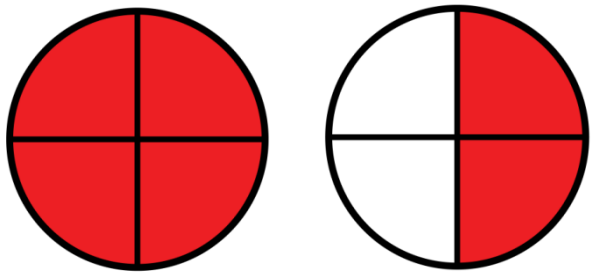

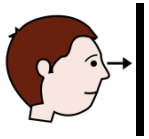

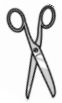

Гледајте и учете

Contenido de https://educanea.wordpress.com/ | Material de distribución GRATUÍTA. PROHIBIDO su uso con FINES LUCRATIVOS
Autor pictogramas: Sergio Palao Procedencia: ARASAAC (http://arasaac.org) Licencia: CC (BY-NC-SA). Превод: Фанија Блажевска

Колку ги има?

2

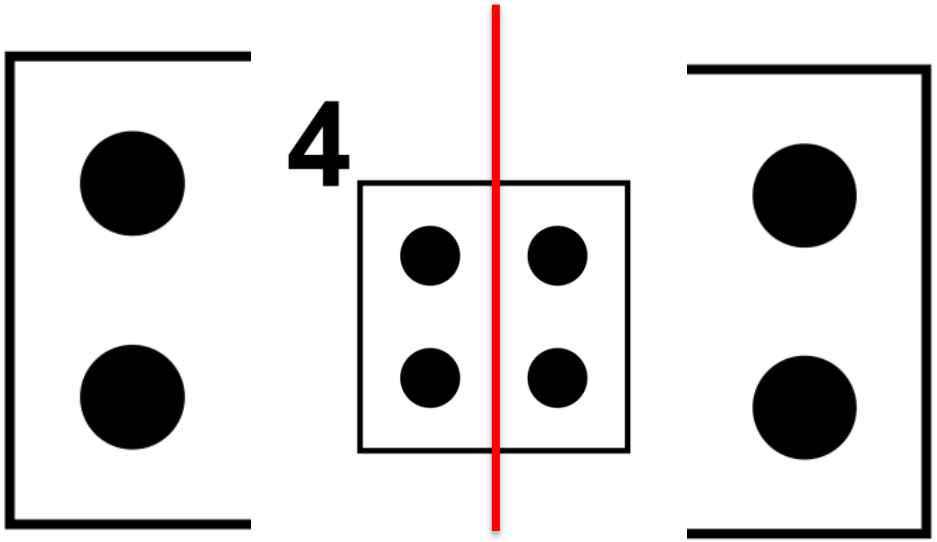

Колку ги има?

2

ЕДНАКВИ

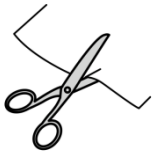

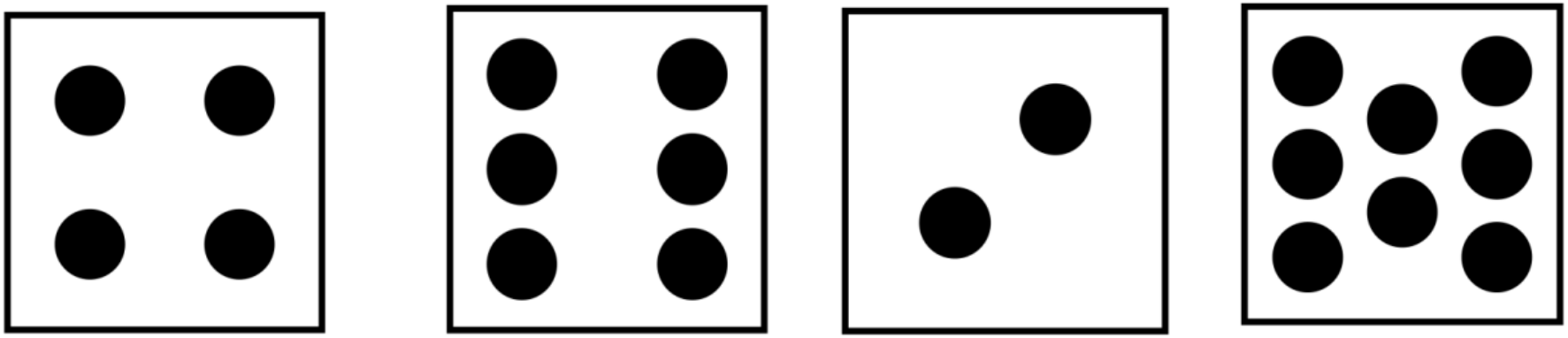

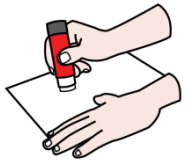

Исечете ги овие коцки на половина.

Contenido de https://educanea.wordpress.com/ | Material de distribución GRATUÍTA. PROHIBIDO su uso con FINES LUCRATIVOS
Autor pictogramas: Sergio Palao Procedencia: ARASAAC (http://arasaac.org) Licencia: CC (BY-NC-SA). Превод: Фанија Блажевска

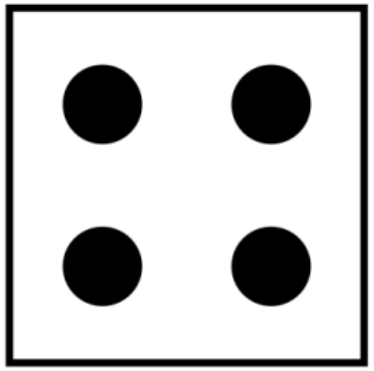

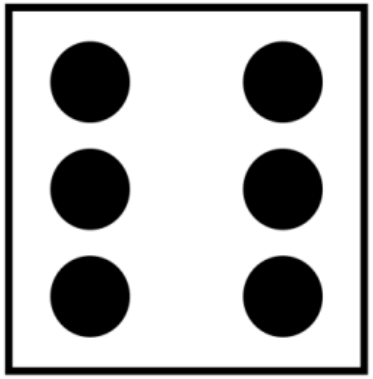

Залепете ги половините од коцките..

Contenido de https://educanea.wordpress.com/ | Material de distribución GRATUÍTA. PROHIBIDO su uso con FINES LUCRATIVOS
Autor pictogramas: Sergio Palao Procedencia: ARASAAC (http://arasaac.org) Licencia: CC (BY-NC-SA). Превод: Фанија Блажевска

Половина овде

Половина овде

Половина овде

Половина овде

Contenido de https://educanea.wordpress.com/ | Material de distribución GRATUÍTA. PROHIBIDO su uso con FINES LUCRATIVOS
Autor pictogramas: Sergio Palao Procedencia: ARASAAC (http://arasaac.org) Licencia: CC (BY-NC-SA). Превод: Фанија Блажевска

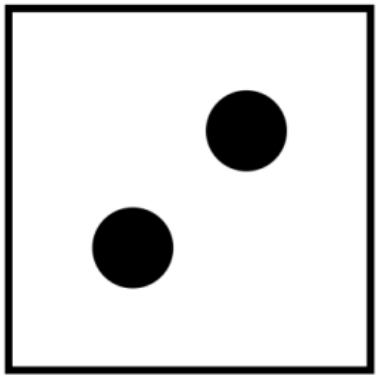

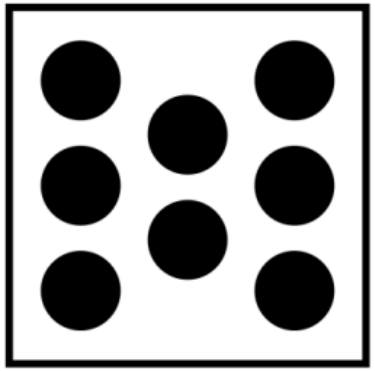

Половина
овде

Половина
овде

Половина
овде

Половина
овде

Contenido de https://educanea.wordpress.com/ | Material de distribución GRATUÍTA. PROHIBIDO su uso con FINES LUCRATIVOS
Autor pictogramas: Sergio Palao Procedencia: ARASAAC (http://arasaac.org) Licencia: CC (BY-NC-SA). Превод: Фанија Блажевска

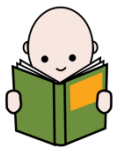 , 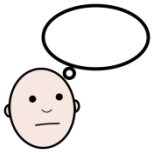 **у** 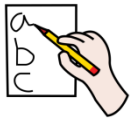 .

Читајте, размислувајте и пишувајте.

Марта 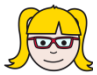 има торта 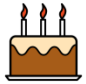 со **6** парчиња 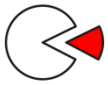 . Вчера 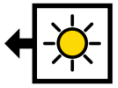 ,

Marta 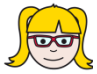

изеде 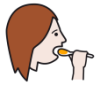 половина 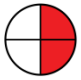 од тортата 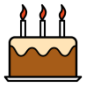 .

Колку 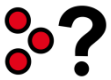 парчиња 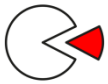 изела 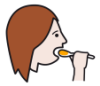 вчера 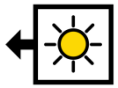 Марта 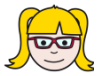 ?

Contenido de https://educanea.wordpress.com/ | Material de distribución GRATUÍTA. PROHIBIDO su uso con FINES LUCRATIVOS
Autor pictogramas: Sergio Palao Procedencia: ARASAAC (http://arasaac.org) Licencia: CC (BY-NC-SA). Превод: Фанија Блажевска

Решение:

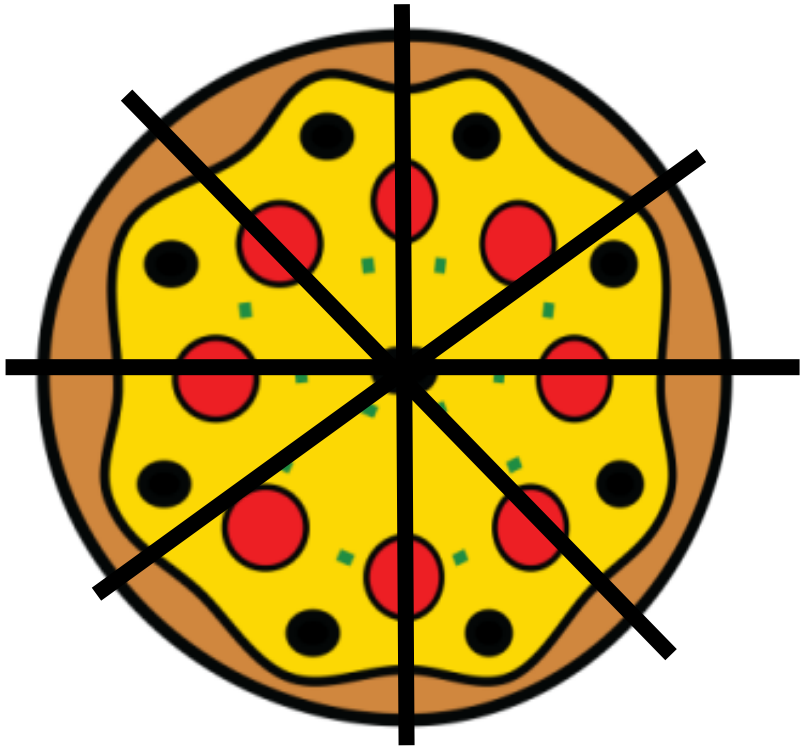

Колку ? парчиња имa ? оваа пица ? Која е половината ?

Contenido de https://educanea.wordpress.com/ | Material de distribución GRATUITA. PROHIBIDO su uso con FINES LUCRATIVOS
Autor pictogramas: Sergio Palao Procedencia: ARASAAC (http://arasaac.org) Licencia: CC (BY-NC-SA). Превод: Фанија Блажевска

Решение:

Во еден клас има 14 деца Половина имаат ? фудбалски топки , а другата половина имаат ? кукли .

Колку ? фудбалски топки има ? Колку ? кукли има ?

Pistas

Contenido de https://educanea.wordpress.com/ | Material de distribución GRATUÍTA. PROHIBIDO su uso con FINES LUCRATIVOS
Autor pictogramas: Sergio Palao Procedencia: ARASAAC (http://arasaac.org) Licencia: CC (BY-NC-SA). Превод: Фанија Блажевска

Половина 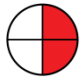 од **14 ?**

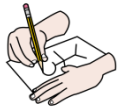 Нацртајте го 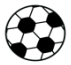 и 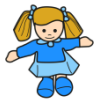

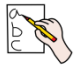 Решение:

Contenido de https://educanea.wordpress.com/ | Material de distribución GRATUÍTA. PROHIBIDO su uso con FINES LUCRATIVOS
Autor pictogramas: Sergio Palao Procedencia: ARASAAC (http://arasaac.org) Licencia: CC (BY-NC-SA). Превод: Фанија Блажевска