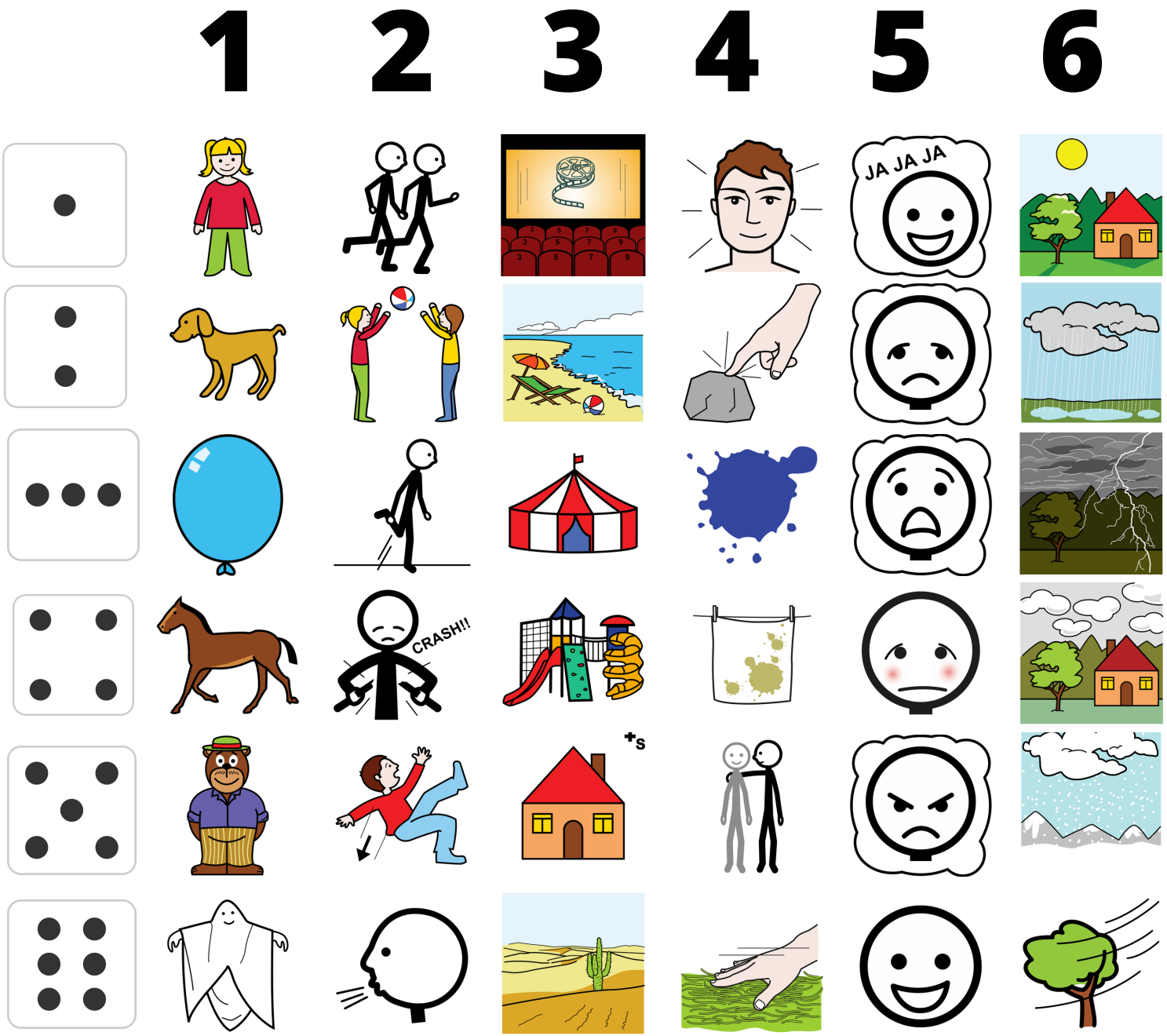

Tira los dados y realiza la oración que corresponde a los números obtenidos

Autor pictogramas: Sergio Palao Procedencia: ARASAAC (http://arasaac.org) Licencia: CC (BY-NC-SA) Propiedad: Gobierno de Aragón

Material elaborado por: @derechoavolar y @rocioptsevilla

Crea las oraciones

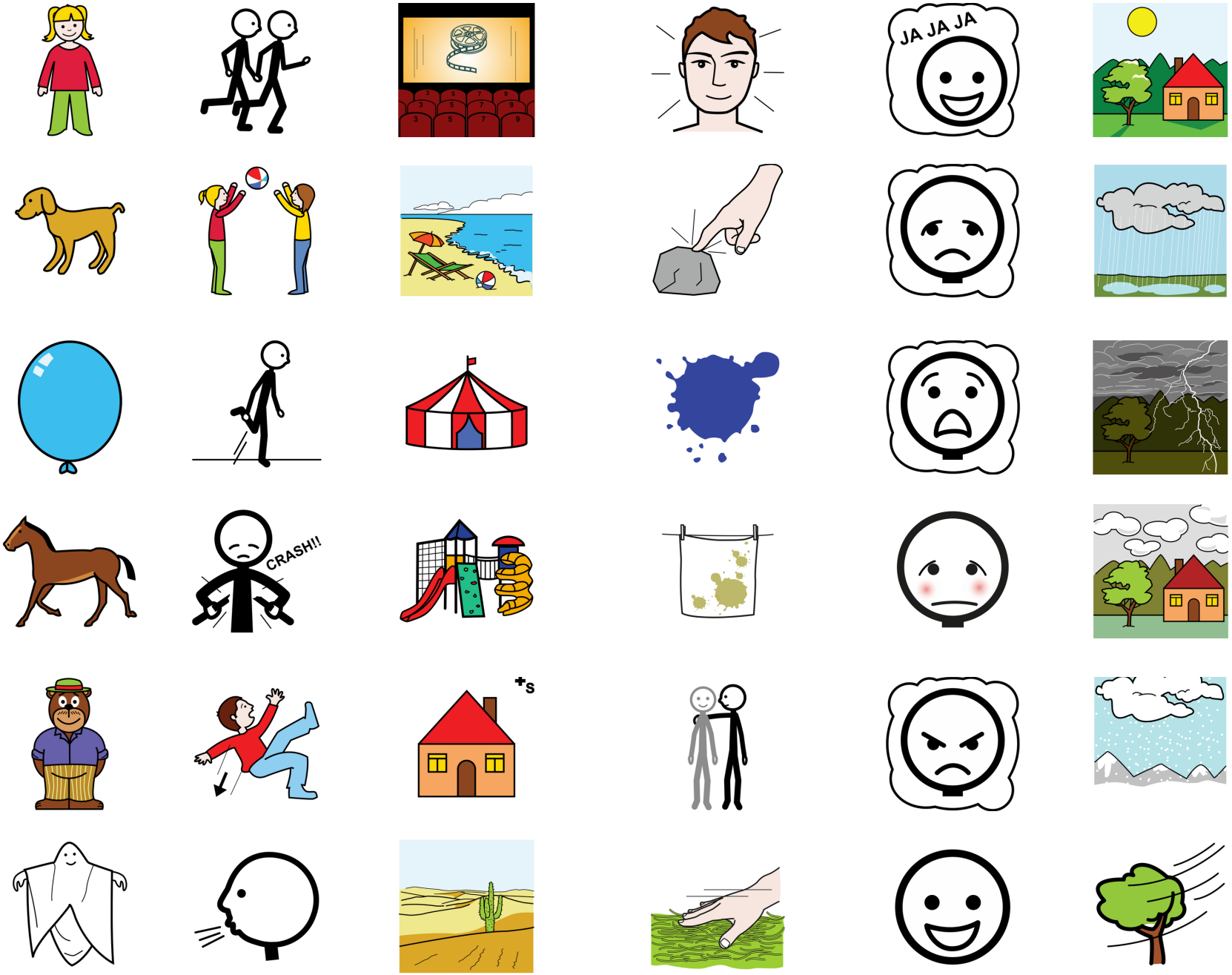

Usa los pictogramas

Escríbela

Escribe cómo sería real

Autor pictogramas: Sergio Palao Procedencia: ARASAAC (http://arasaac.org) Licencia: CC (BY-NC-SA) Propiedad: Gobierno de Aragón
Material elaborado por: @derechoavolar y @rocioptsevilla

Autor pictogramas: Sergio Palao Procedencia: ARASAAC (http://arasaac.org) Licencia: CC (BY-NC-SA) Propiedad: Gobierno de Aragón
Material elaborado por: @derechoavolar y @rocioptsevilla