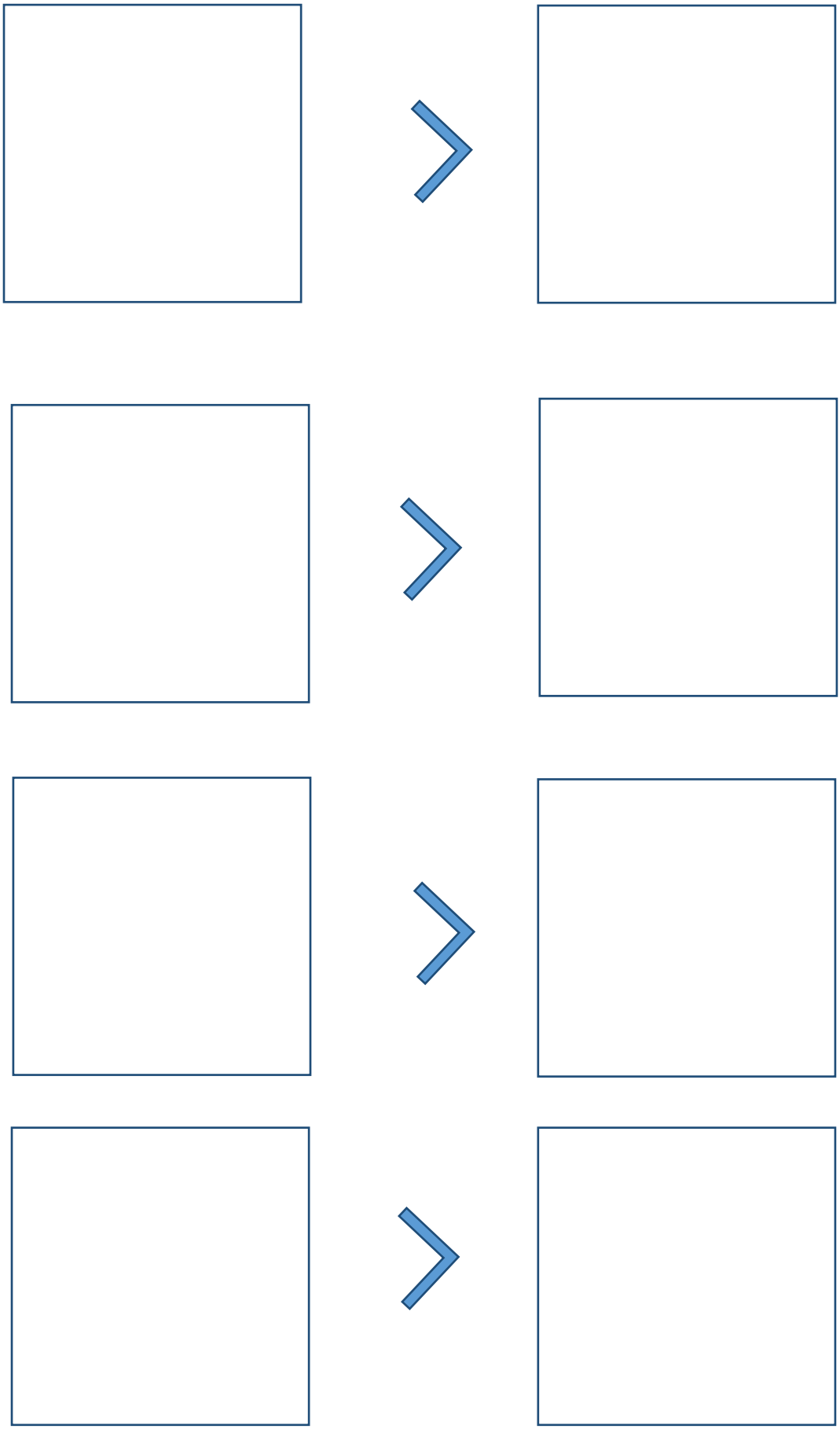

Quem tem mais dinheiro ?

Autor pictogramas: Sergio *Palao* **Procedencia:** *ARASAAC (http://arasaac.org)* **Licencia:** *CC (BY-NC-SA)*
Autor: *Idoya Pérez Barbat* ***Tradução:*** *Marisa Martins*

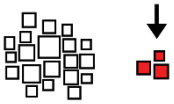

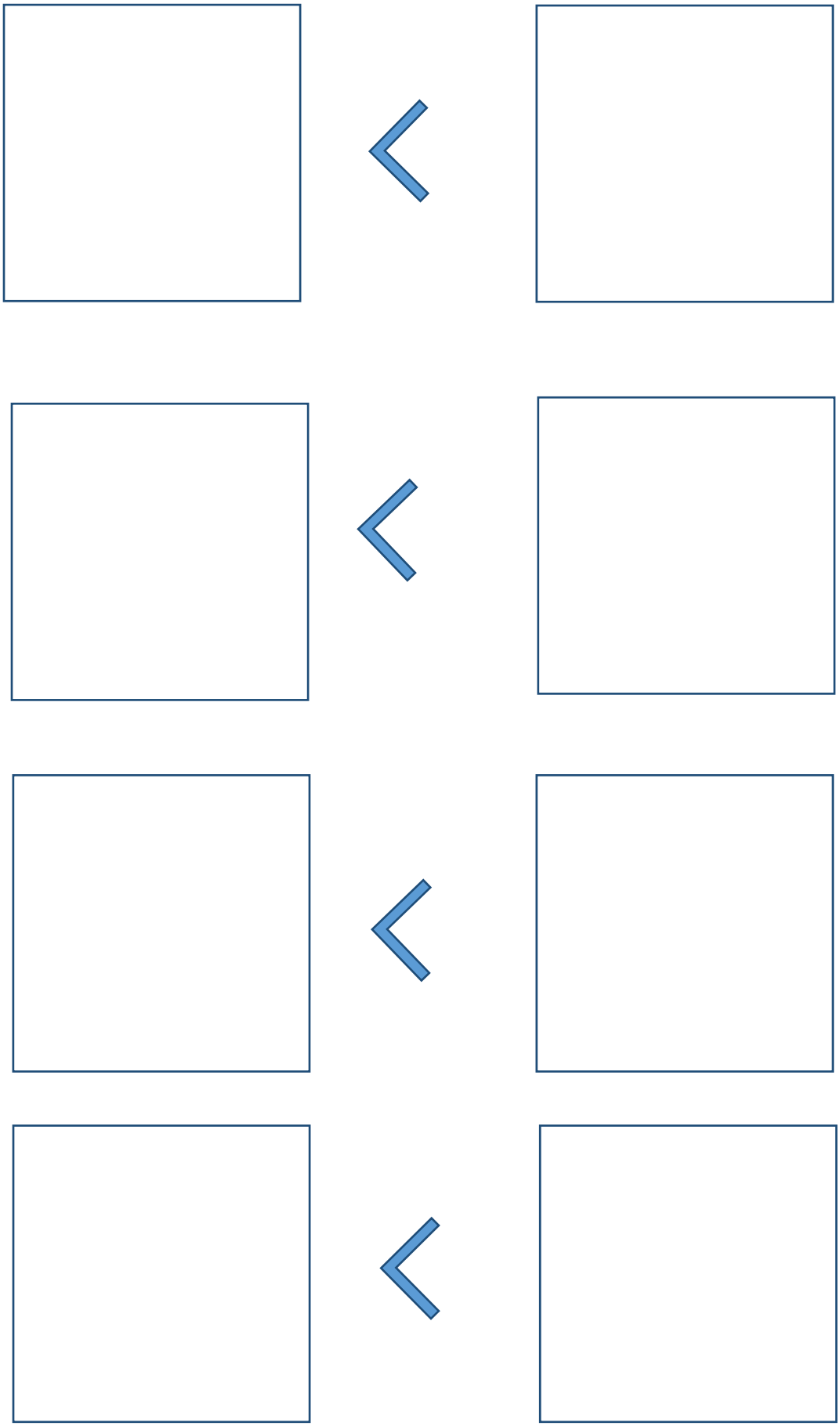

Quem tem menos dinheiro?

Autor pictogramas: Sergio *Palao* **Procedencia:** *ARASAAC (http://arasaac.org)* **Licencia:** *CC (BY-NC-SA)*
Autor: *Idoya Pérez Barbat* ***Tradução:*** *Marisa Martins*

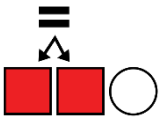

Têm a mesma quantia de dinheiro.

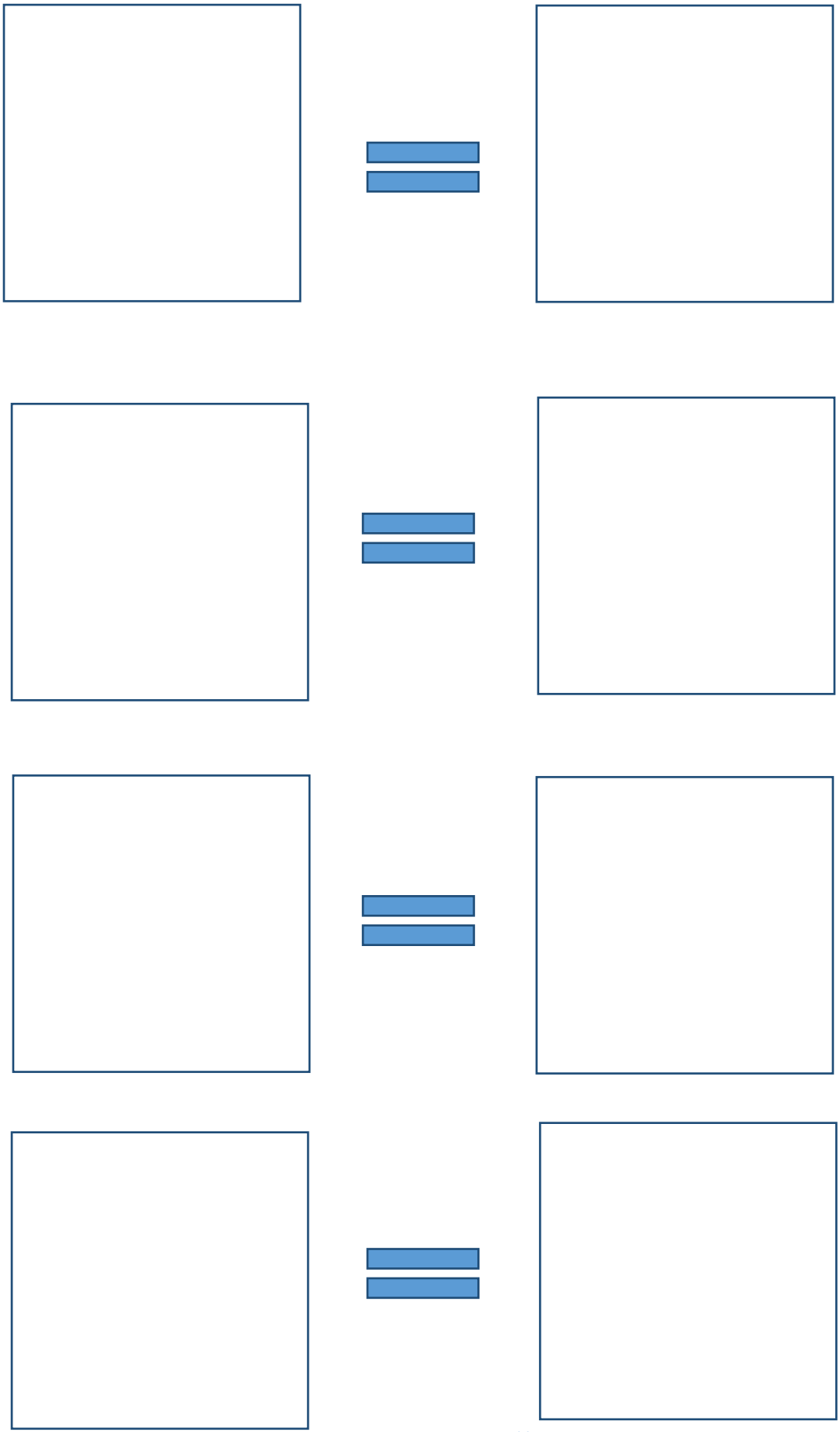

Autor pictogramas: Sergio *Palao* **Procedencia:** *ARASAAC (http://arasaac.org)* **Licencia:** *CC (BY-NC-SA)*
Autor: *Idoya Pérez Barbat* ***Tradução:*** *Marisa Martins*

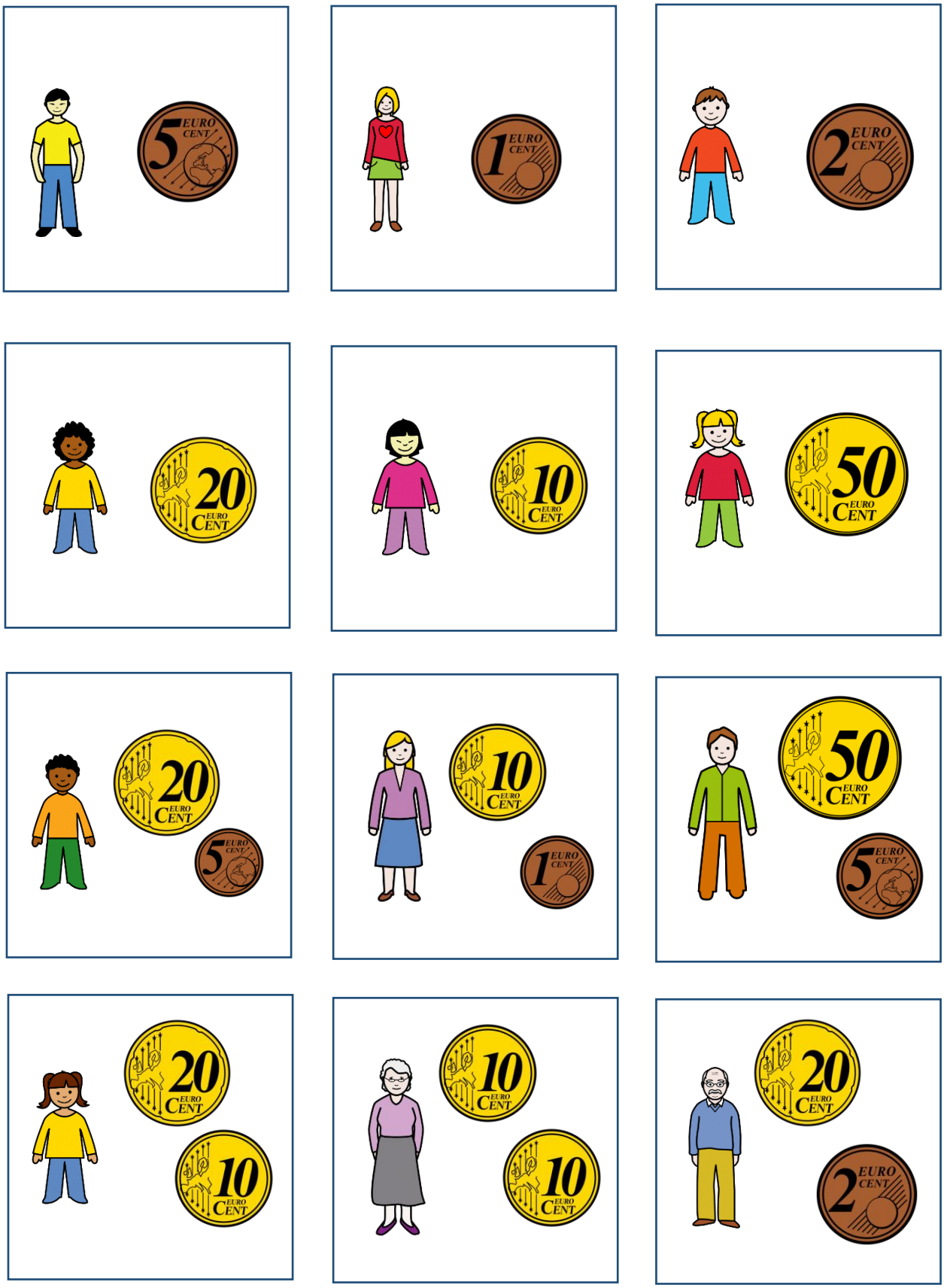

Autor pictogramas: Sergio *Palao* **Procedencia:** *ARASAAC (http://arasaac.org)* **Licencia:** *CC (BY-NC-SA)*
Autor: *Idoya Pérez Barbat* ***Tradução:*** *Marisa Martins*

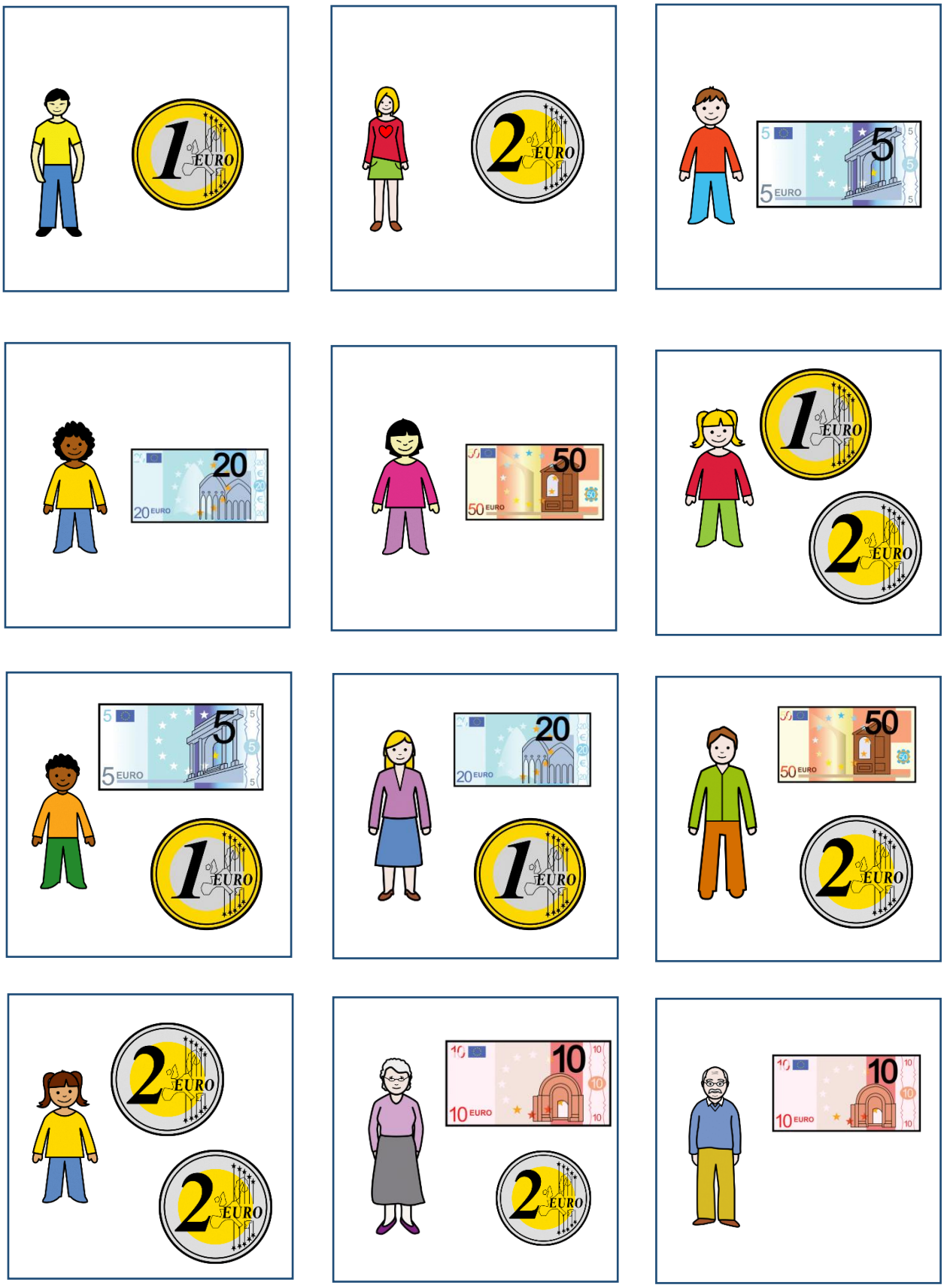

Autor pictogramas: Sergio *Palao* **Procedencia:** *ARASAAC (http://arasaac.org)* **Licencia:** *CC (BY-NC-SA)*
Autor: *Idoya Pérez Barbat* ***Tradução:*** *Marisa Martins*

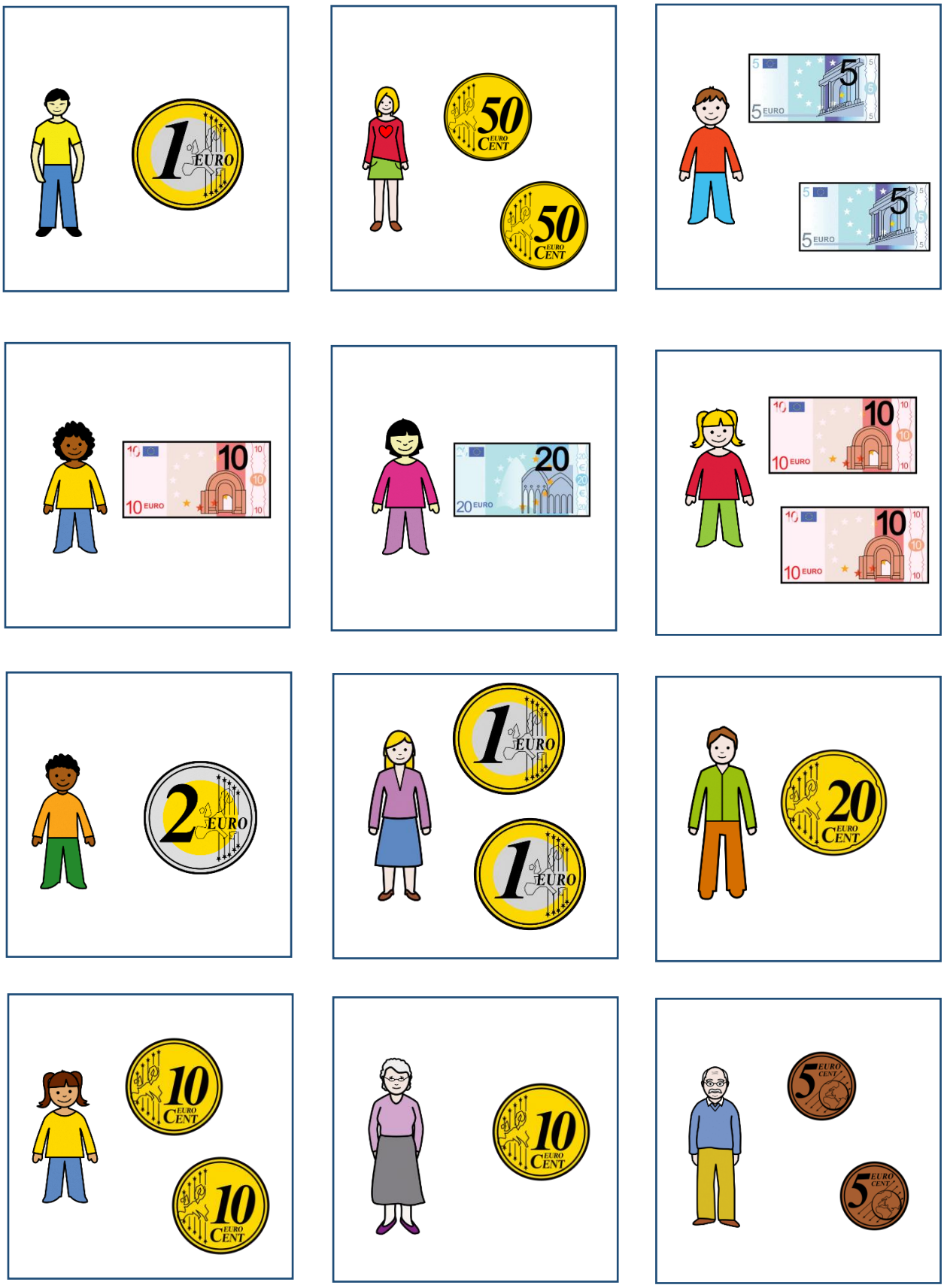

Autor pictogramas: Sergio *Palao* **Procedencia:** *ARASAAC (http://arasaac.org)* **Licencia:** *CC (BY-NC-SA)*
Autor: *Idoya Pérez Barbat* ***Tradução:*** *Marisa Martins*