¿CUÁNTOS HAY?

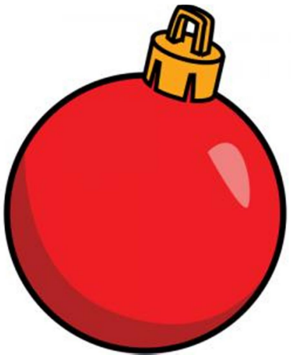

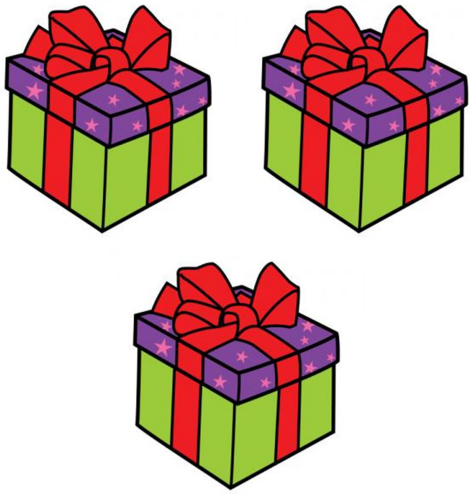

1	2	3	1	2	3

Piktogramen egilea: Sergio Palao Jatorria: ARASAAC (http://catedu.es/arasaac/) Lizentzia: CC (BY-NC-SA) Jabetza: Gobierno de Aragón
www.margarigela.blogspot.com

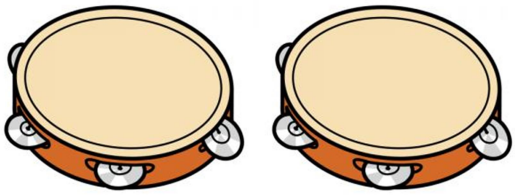

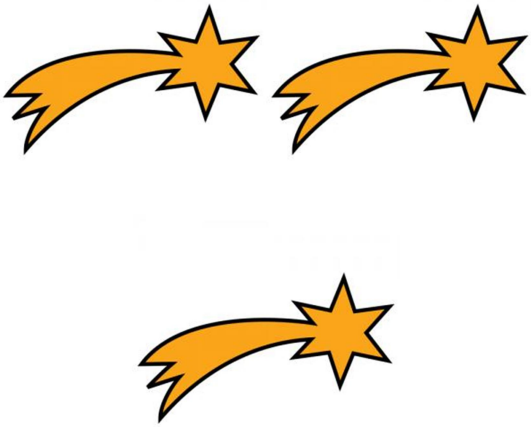

1	2	3	1	2	3

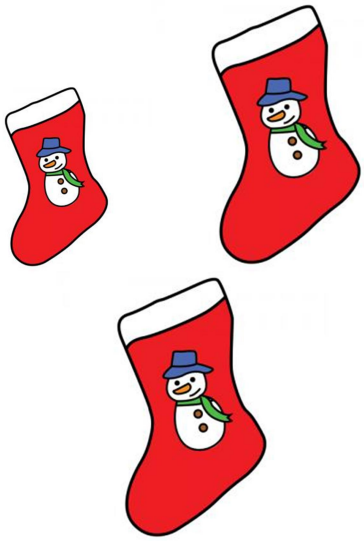

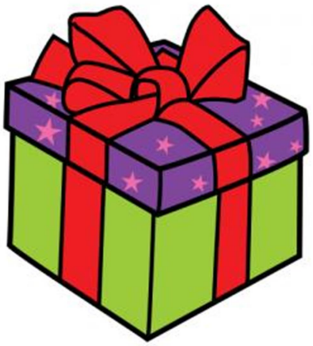

2	3	4	1	2	3

Piktogramen egilea: Sergio Palao Jatorria: ARASAAC (http://catedu.es/arasaac/) Lizentzia: CC (BY-NC-SA) Jabetza: Gobierno de Aragón
www.margarigela.blogspot.com

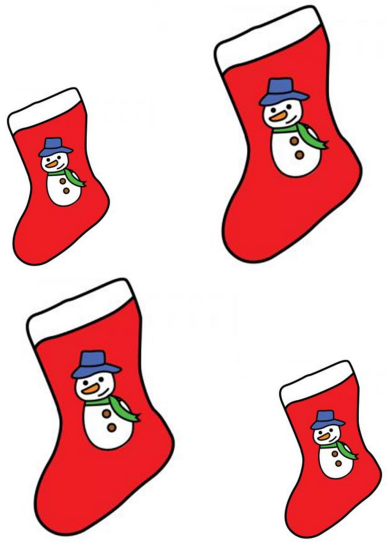

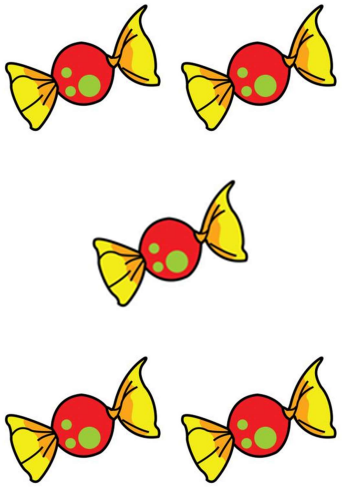

2	3	4	3	4	5

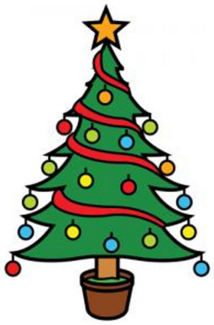

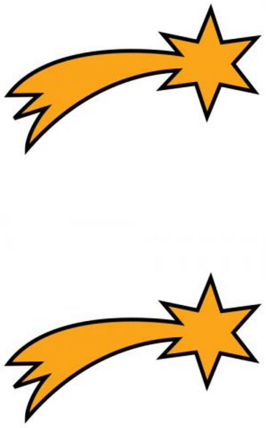

1	2	3	1	2	3

Piktogramen egilea: Sergio Palao Jatorria: ARASAAC (http://catedu.es/arasaac/) Lizentzia: CC (BY-NC-SA) Jabetza: Gobierno de Aragón
www.margarigela.blogspot.com

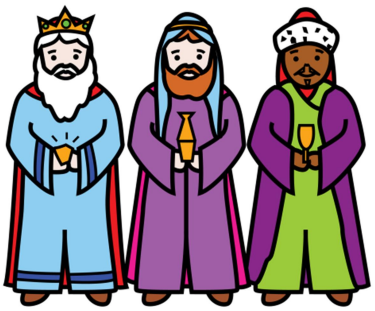

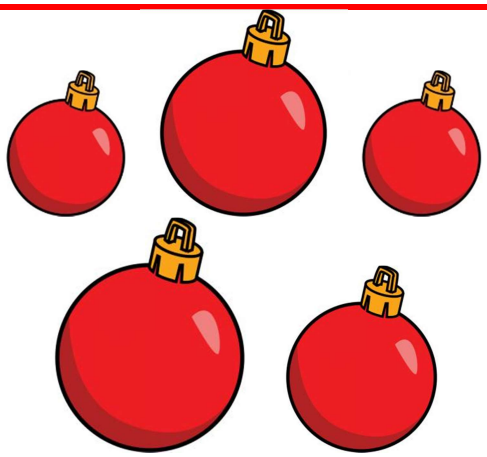

1	2	3	3	4	5

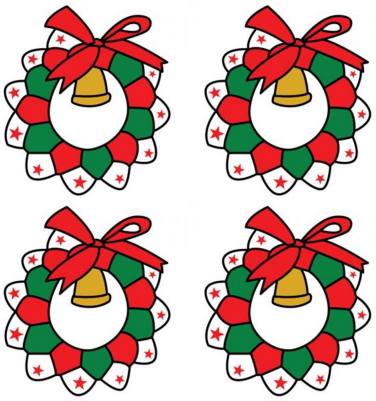

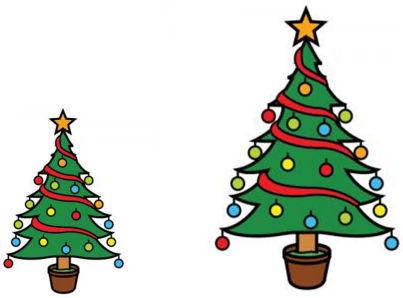

3	4	5	1	2	3

Piktogramen egilea: Sergio Palao Jatorria: ARASAAC (http://catedu.es/arasaac/) Lizentzia: CC (BY-NC-SA) Jabetza: Gobierno de Aragón
www.margarigela.blogspot.com