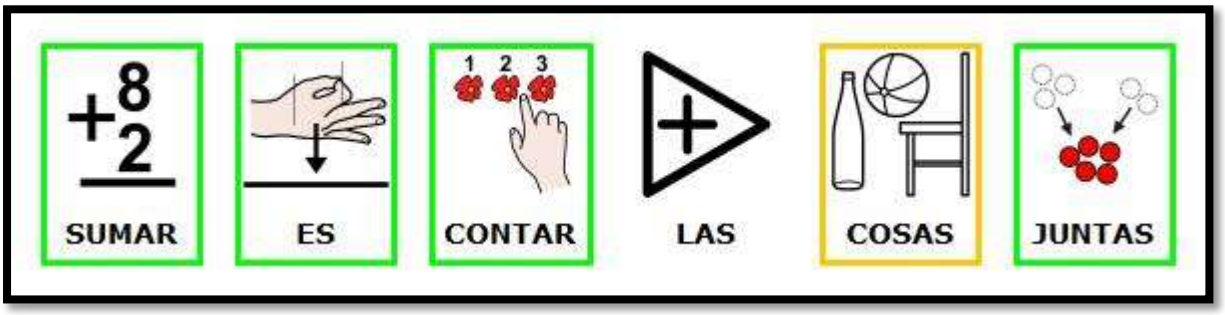

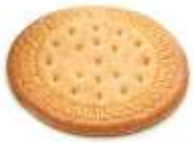	+	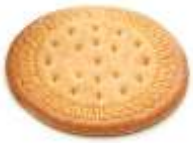	=	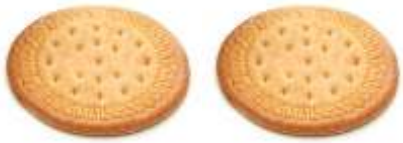
1	+	1	=	2
UNA GALLETA	MÁS	UNA GALLETA	IGUAL	DOS GALLETAS

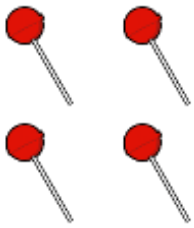	+	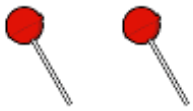	=	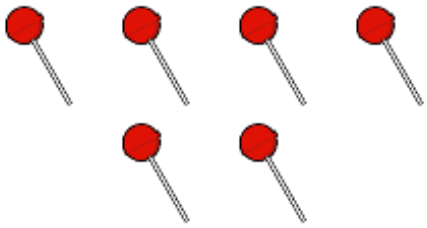
4	+	2	=	6
UNA GALLETA	MÁS	UNA GALLETA	IGUAL	DOS GALLETAS

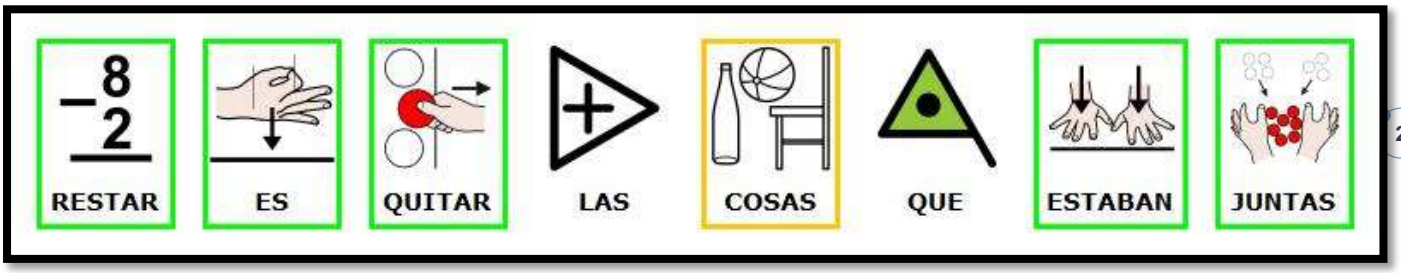

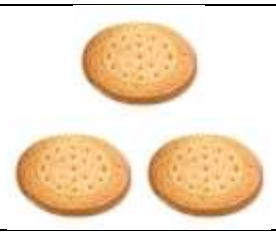	-	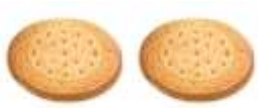	=	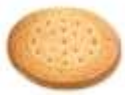
3	-	2	=	1
TRES GALLETAS	MENOS	DOS GALLETAS	IGUAL	UNA GALLETA

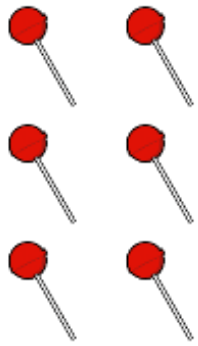	-	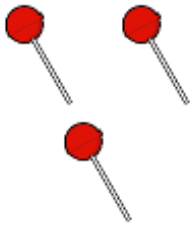	=	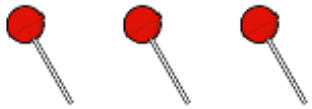
6	-	3	=	3
SEIS GALLETAS	MENOS	TRES GALLETAS	IGUAL	TRES GALLETAS

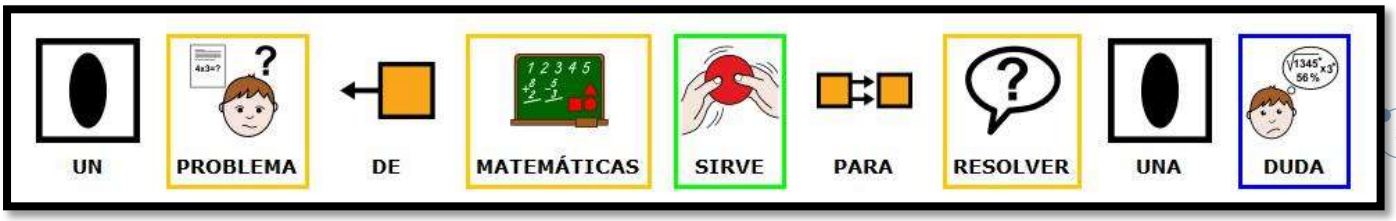
UN
PROBLEMA
DE
MATEMÁTICAS
SIRVE
PARA
RESOLVER
UNA
DUDA

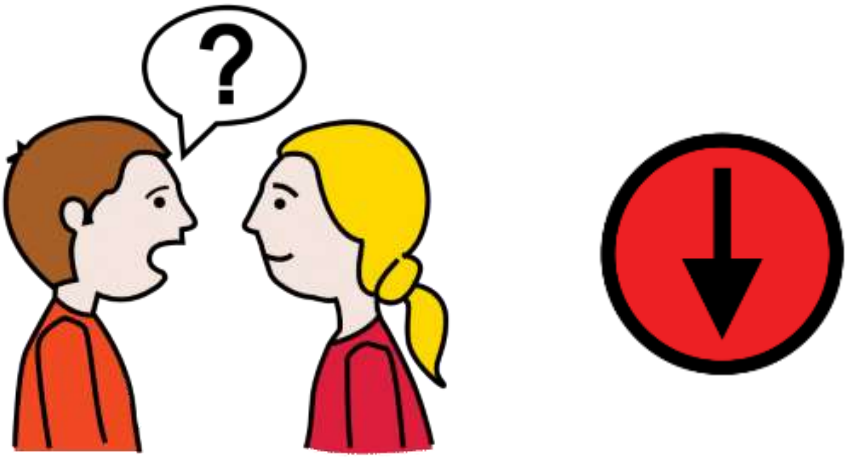

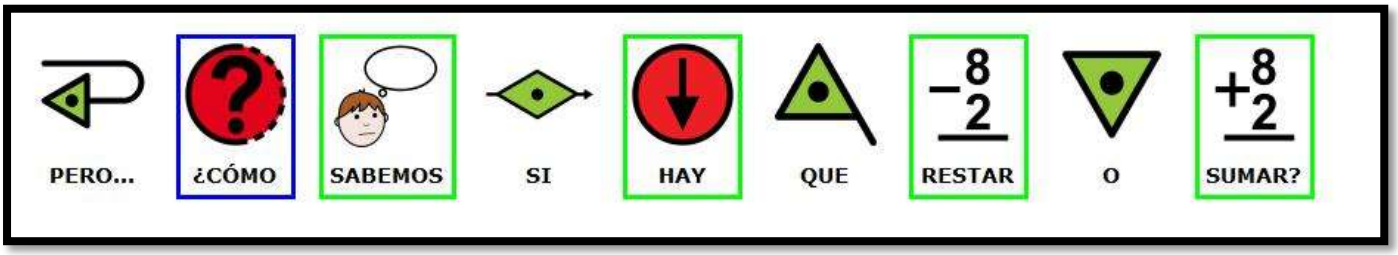
PERO...
¿CÓMO
SABEMOS
SI
HAY
QUE
RESTAR
O
SUMAR?

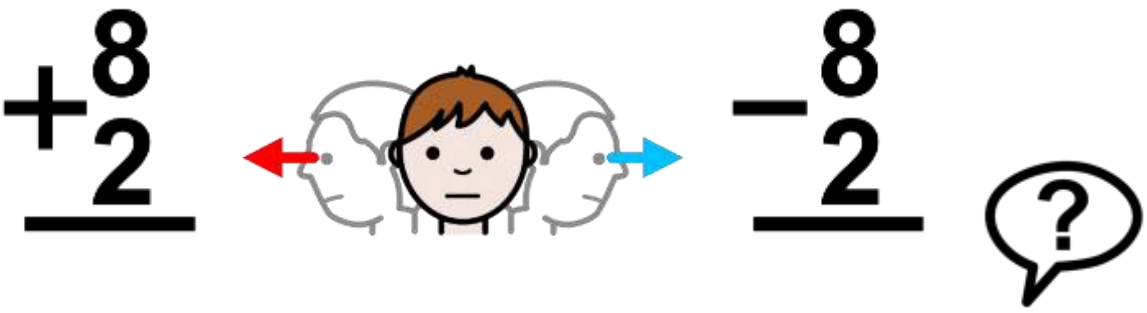
+ 8
2
− 8
2

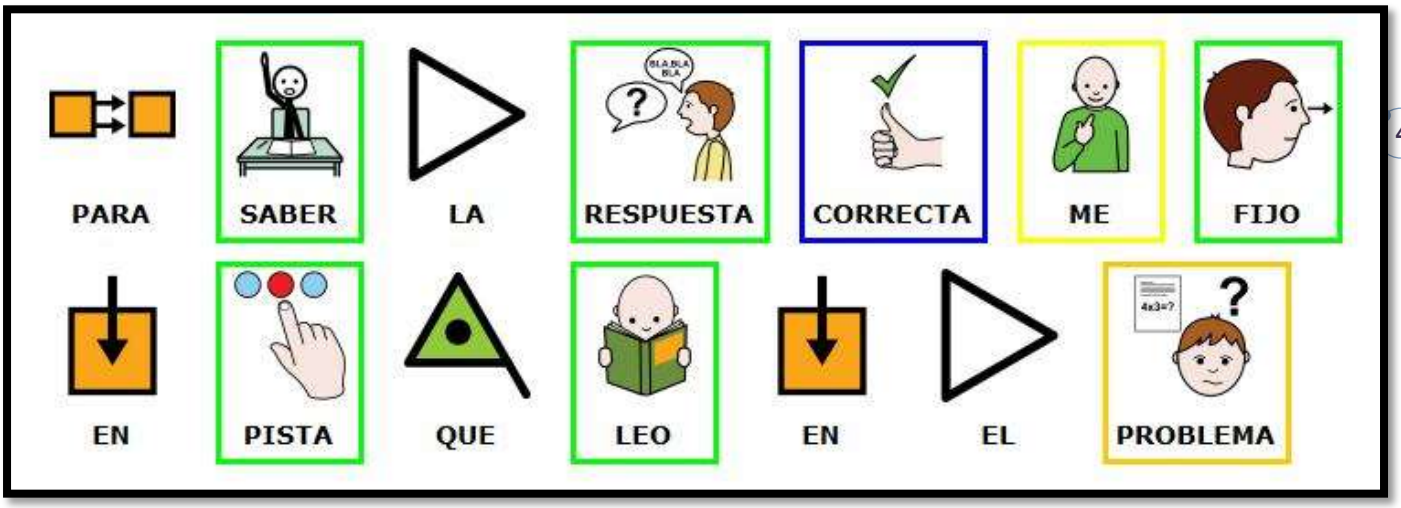

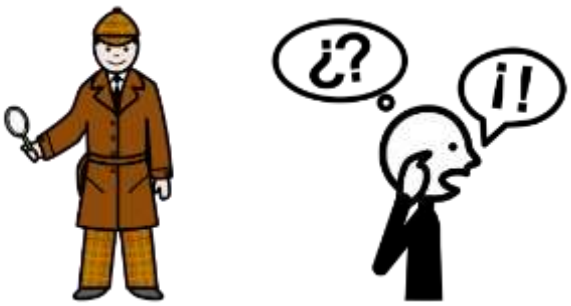

PARA
SABER
LA
RESPUESTA
CORRECTA
ME
FIJO
EN
PISTA
QUE
LEO
EN
EL
PROBLEMA

¿?
¡!

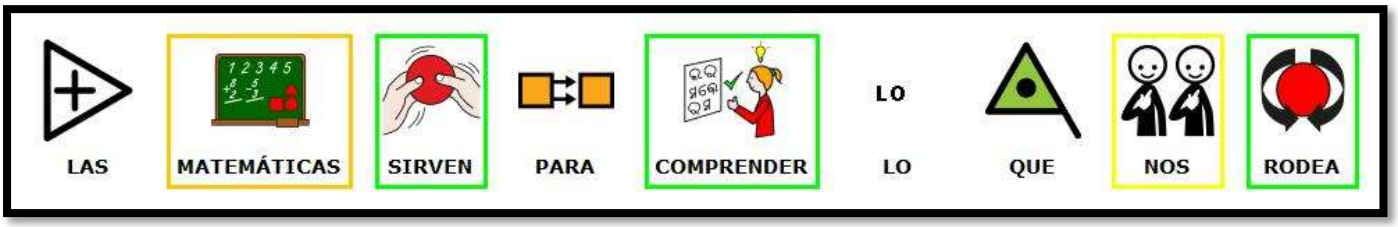
LAS
MATEMÁTICAS
SIRVEN
PARA
COMPRENDER
LO
LO
QUE
NOS
RODEA

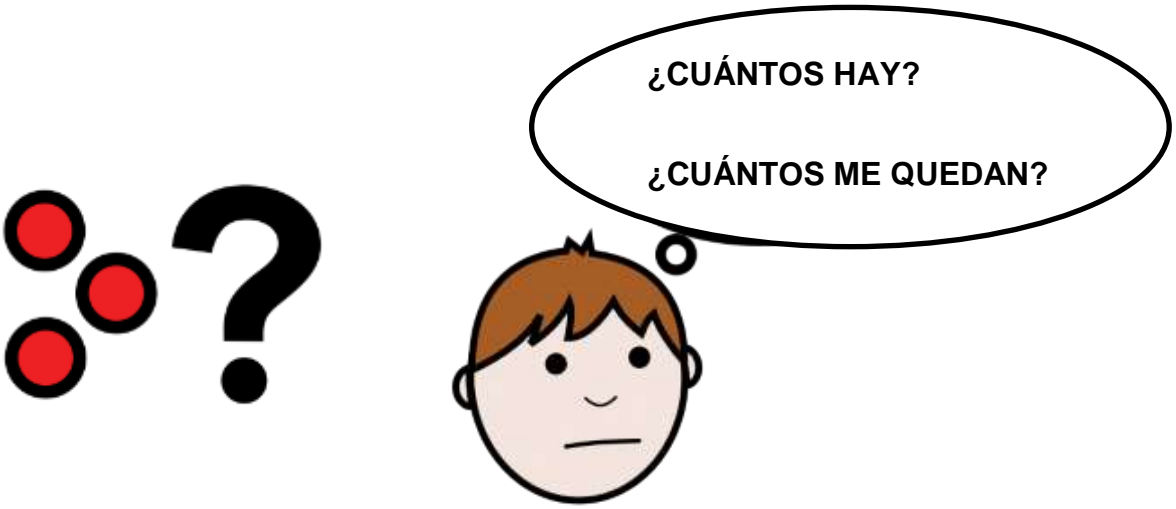
¿CUÁNTOS HAY?

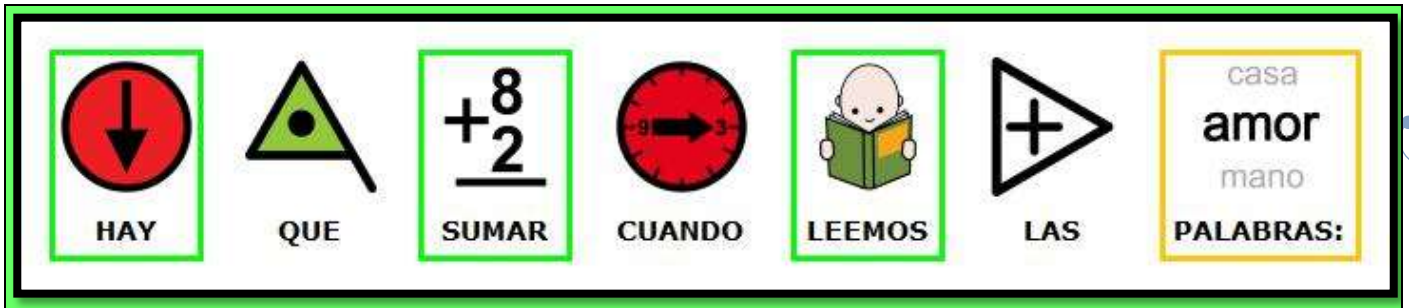

¿CUÁNTOS ME QUEDAN?

SUMAR

JUNTAR	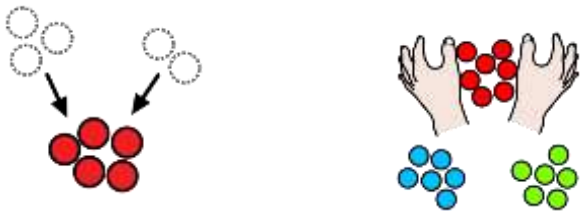
AÑADIR	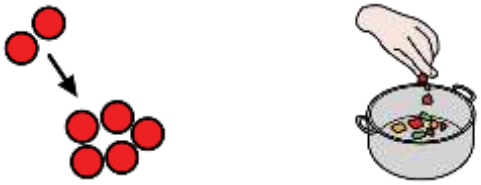
DAR	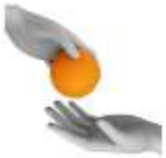
SUBIR	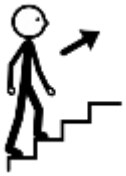
PONER	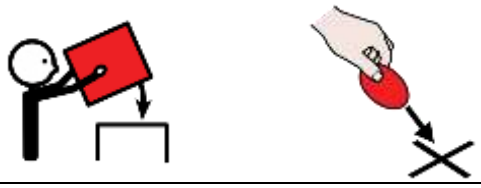
HAY EN TOTAL	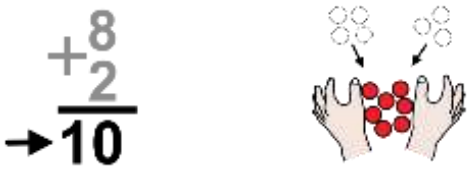

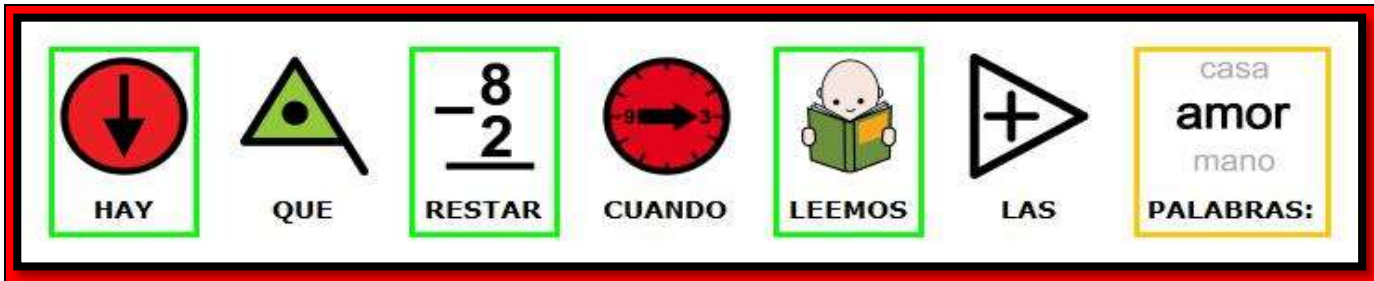

8 − 2 RESTAR

QUITAR	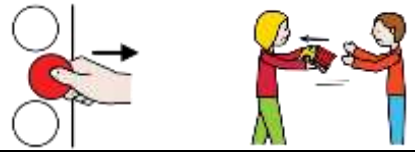
GASTAR	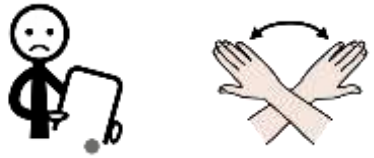
COMER, BEBER	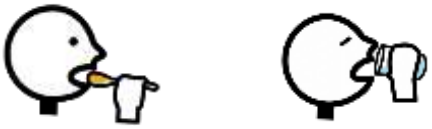
PERDER	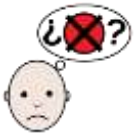
FALTAN...	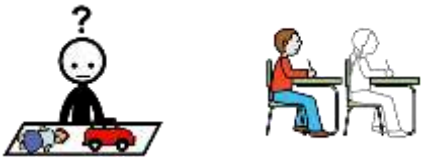
QUEDAN...	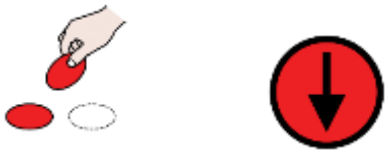
SOBRAN...	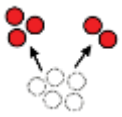
BAJAR	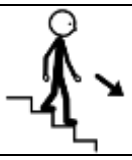

PROBLEMA

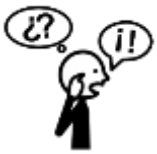

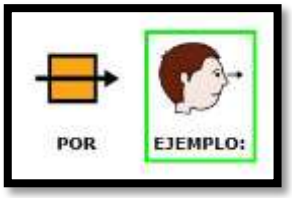

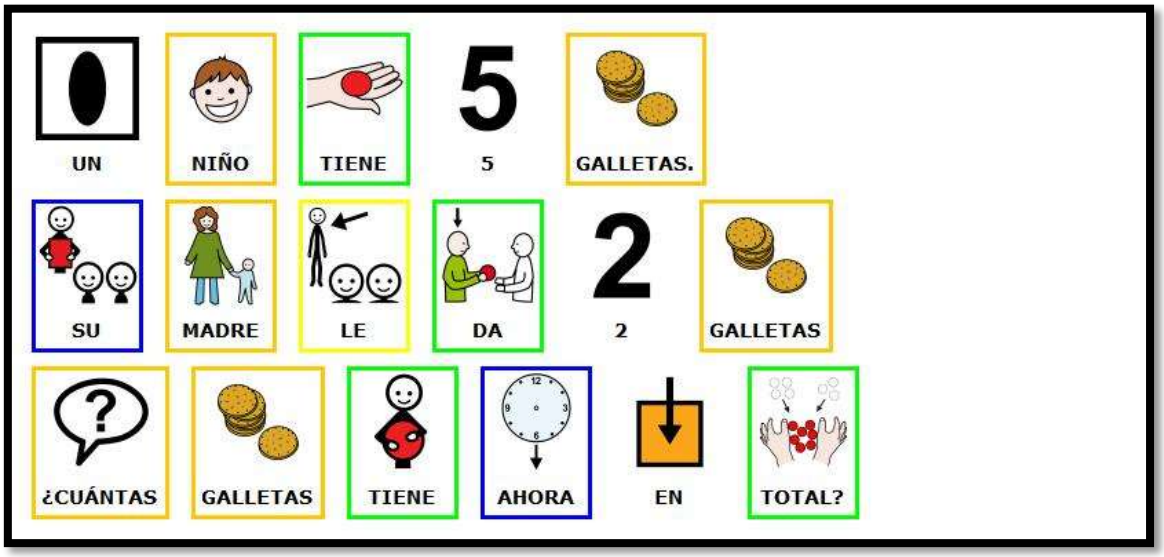

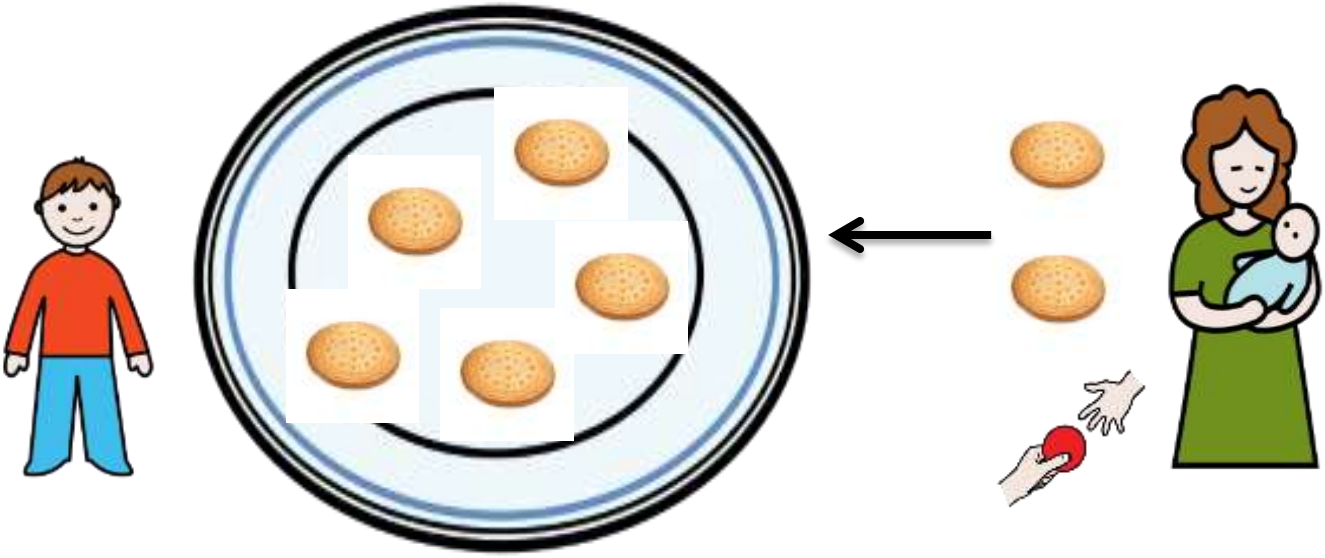

		5	TIENE GALLETAS
+		2	LE DAN GALLETAS
		7	TIENE EN TOTAL GALLETAS

PROBLEMA

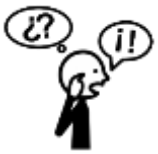

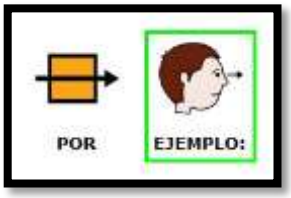

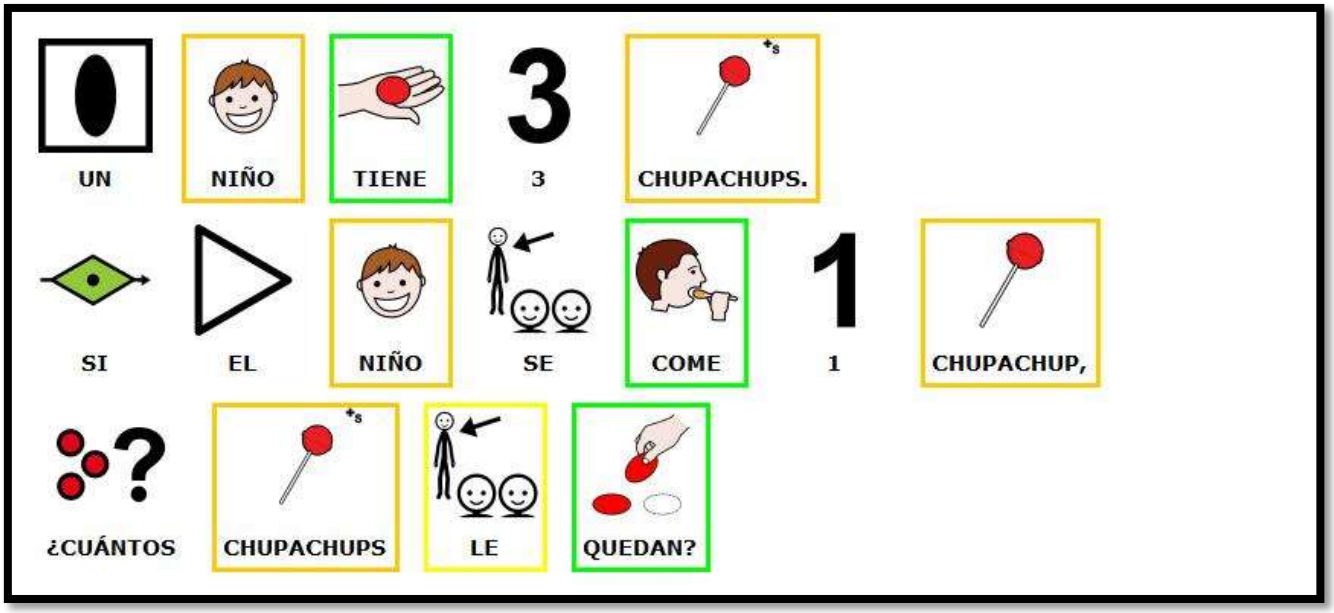

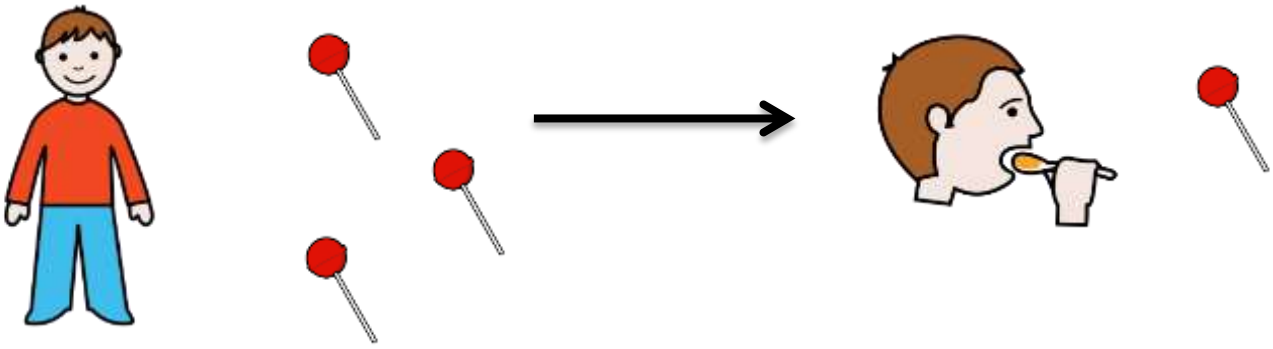

		3	TIENE CHUPACHUP
-		1	SE COME CHUPA CHUP
		2	LE QUEDAN CHUPACHUP

1

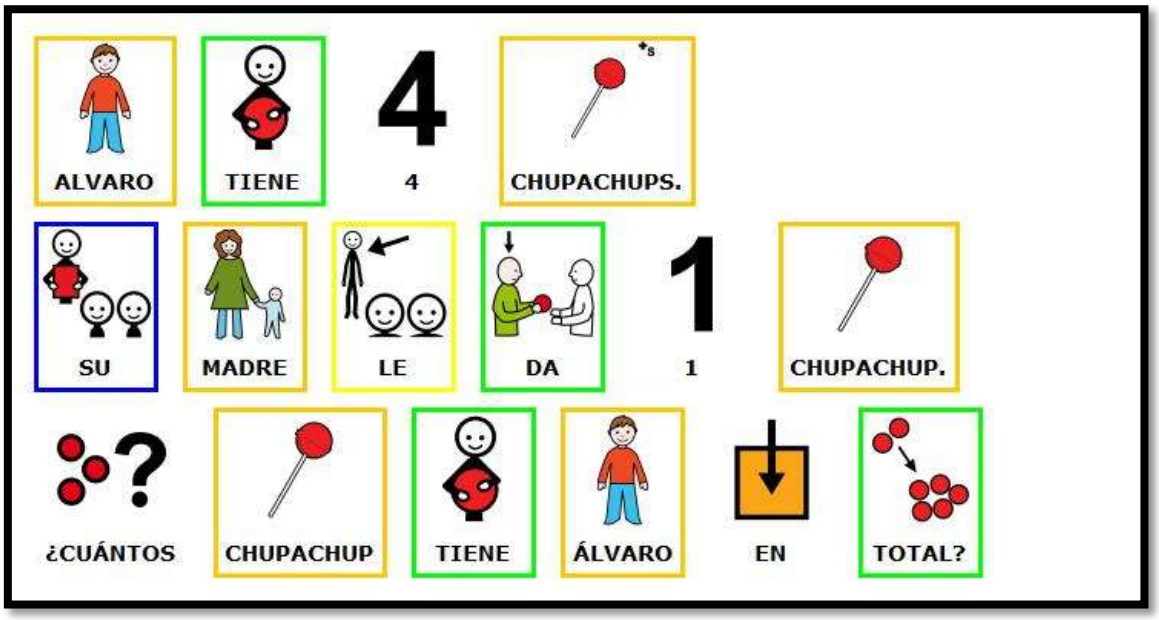

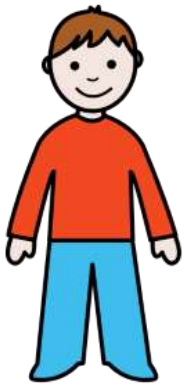

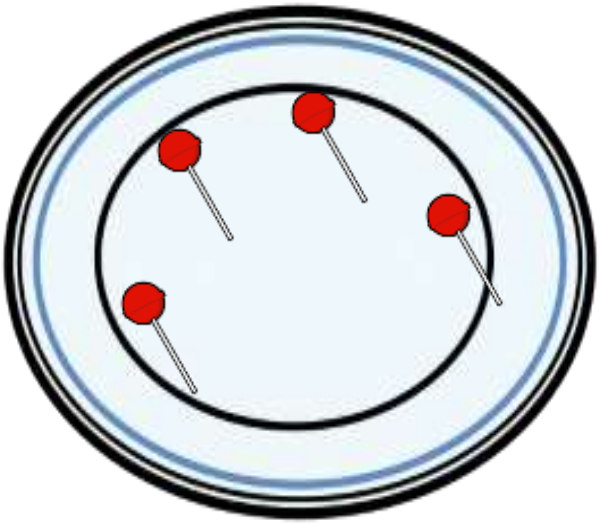

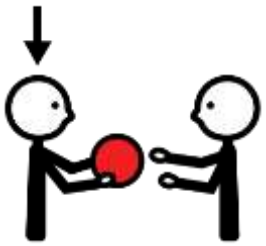

DATOS	OPERACIÓN + / -	RESULTADO
HAY:		
LE DAN:		

2

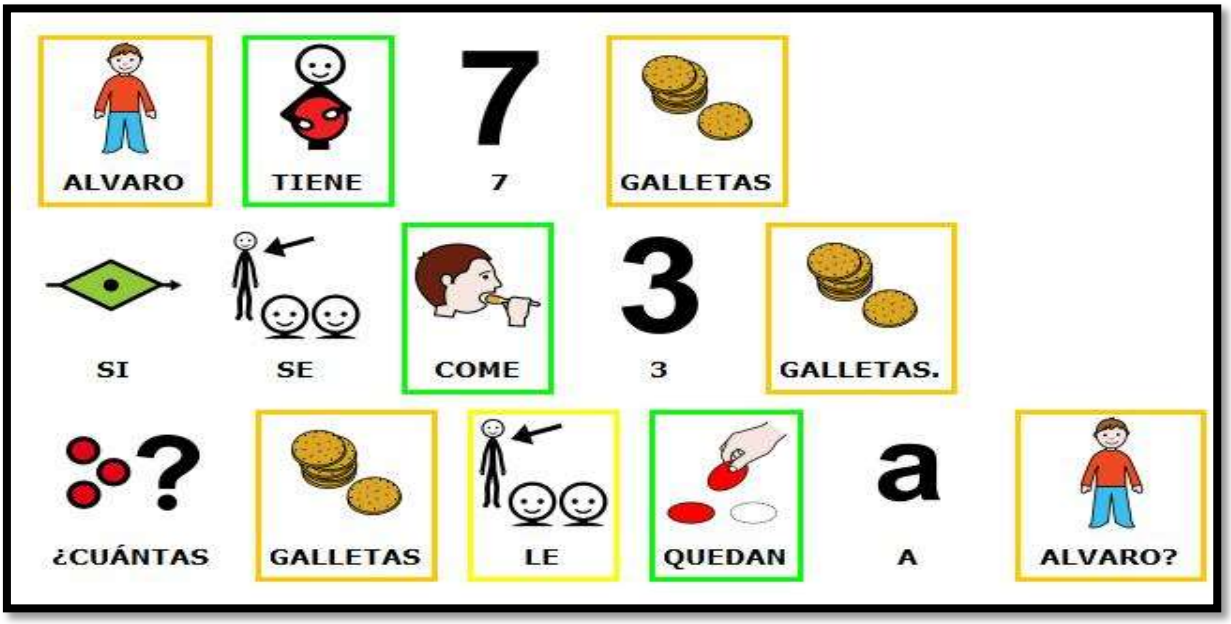

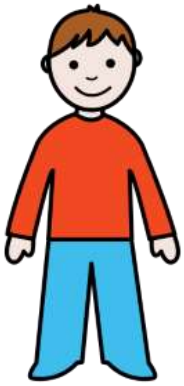

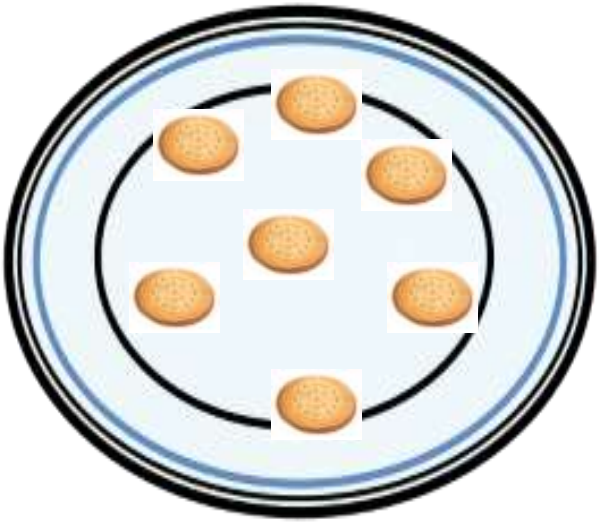

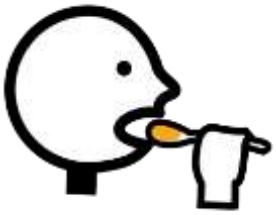

DATOS	OPERACIÓN + / -	RESULTADO
HAY:		
COME:		

3

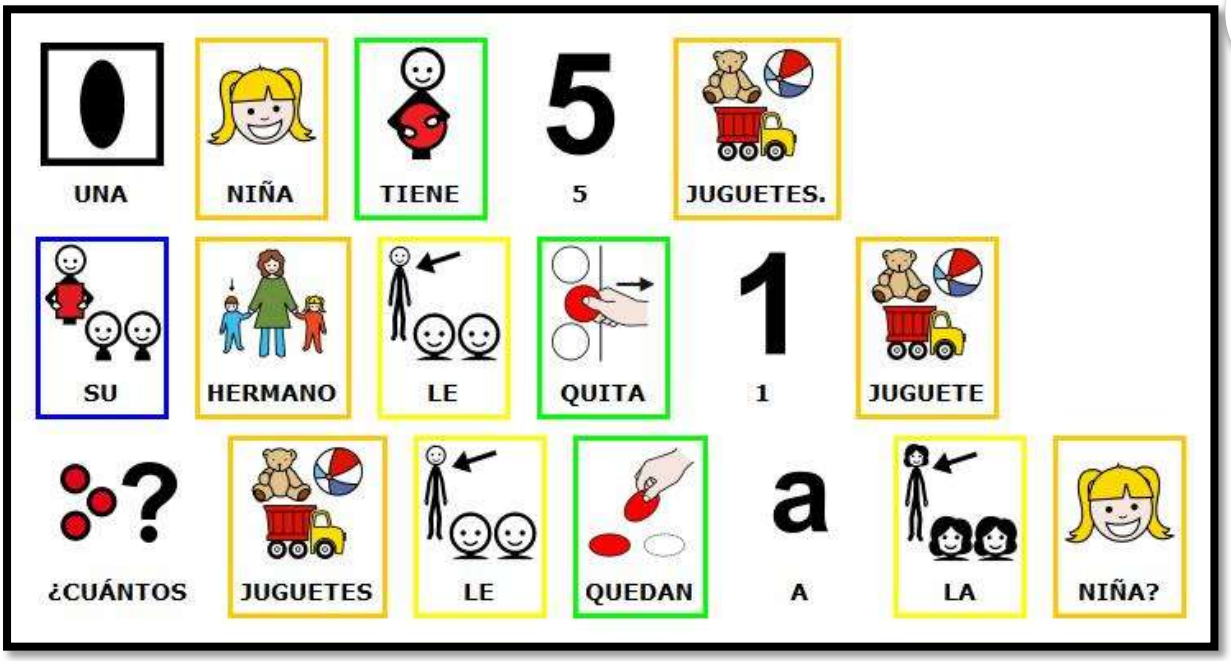

DATOS	OPERACIÓN + / -	RESULTADO
HAY:		
LE QUITAN		

4

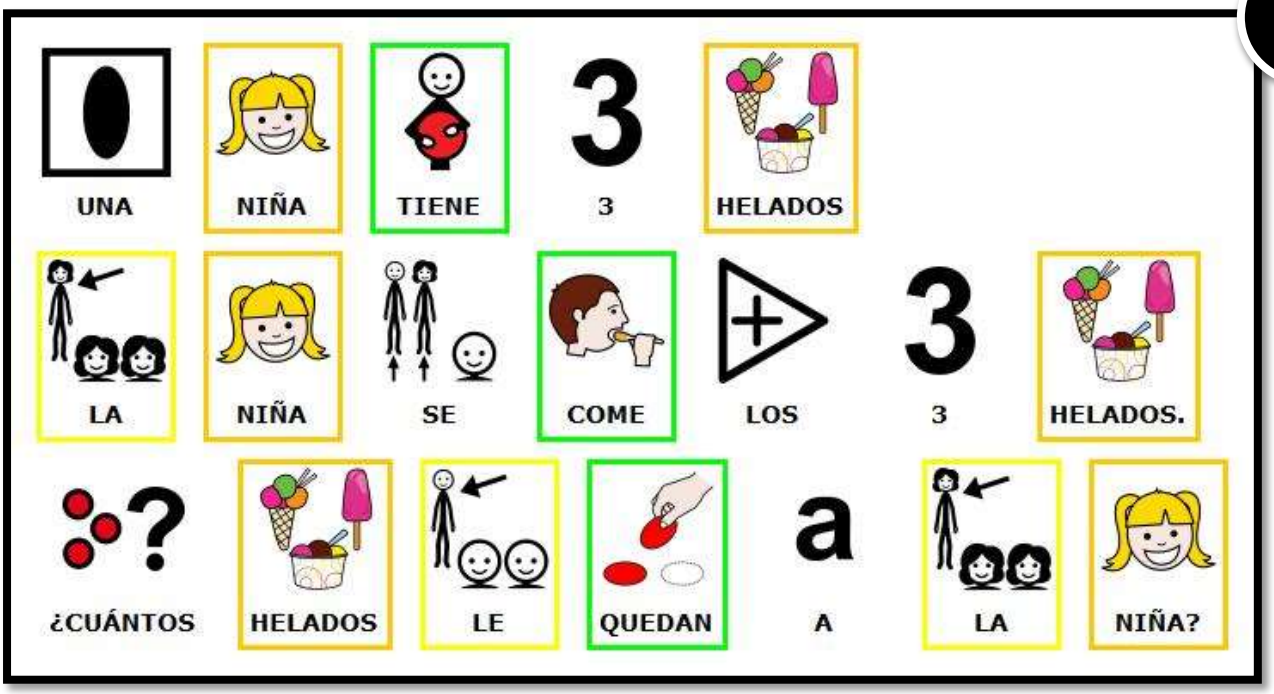

DATOS	OPERACIÓN + / -	RESULTADO
HAY:		
COME:		

5

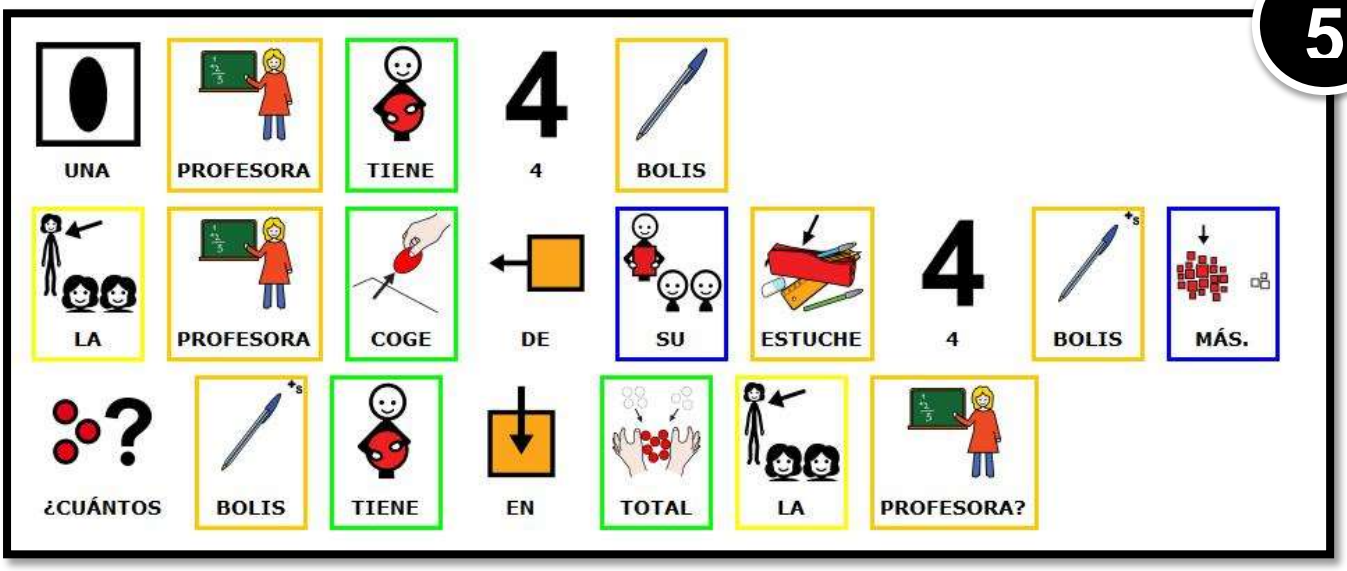

DATOS	OPERACIÓN + / -	RESULTADO
HAY:		
COGE:		

6

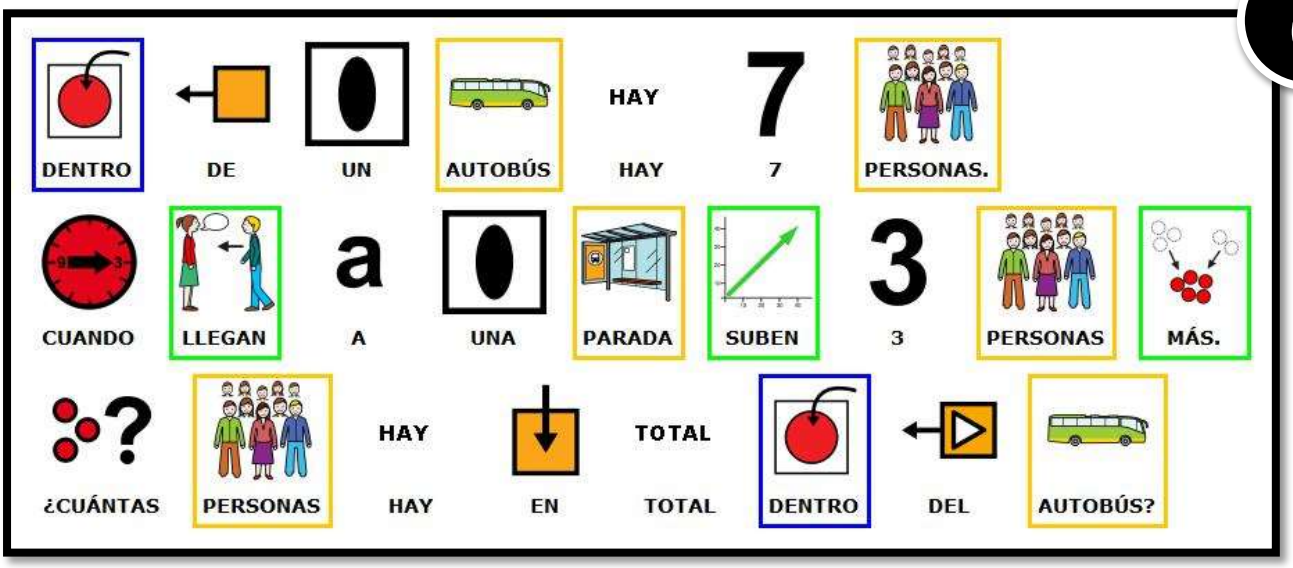

DATOS	OPERACIÓN + / -	RESULTADO
HAY:		
SUBEN:		

7

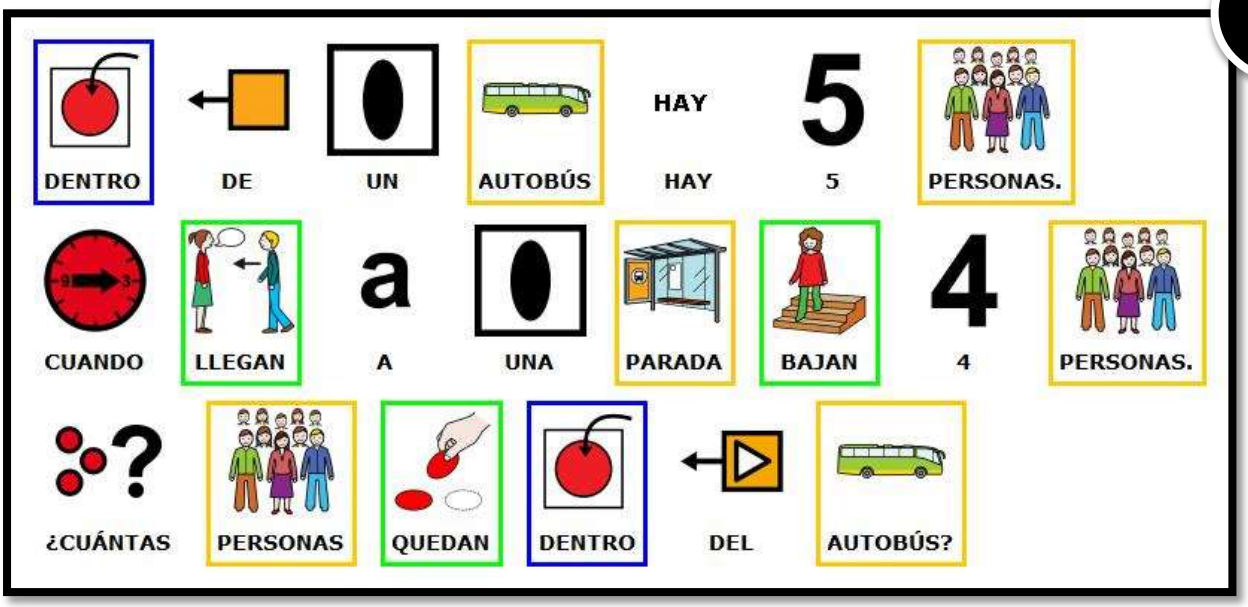

DATOS	OPERACIÓN + / -	RESULTADO
HAY:		
BAJAN:		

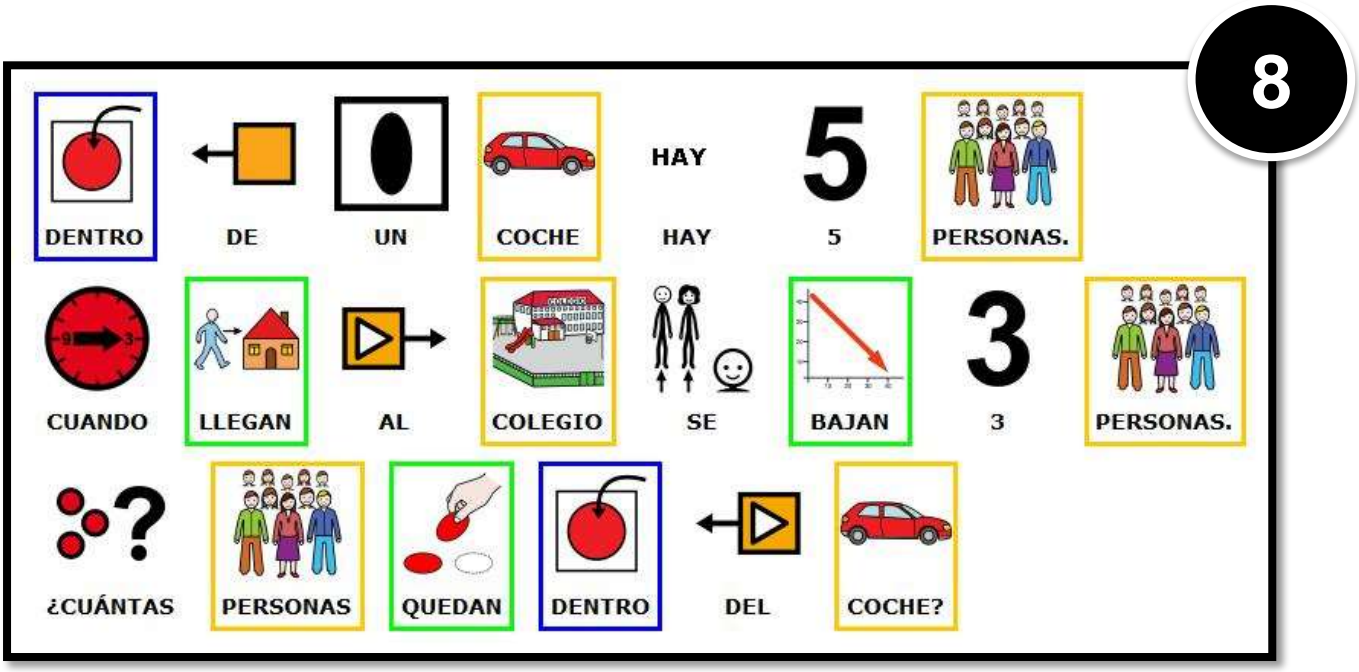

DATOS	OPERACIÓN + / -	RESULTADO
HAY:		
BAJAN:		

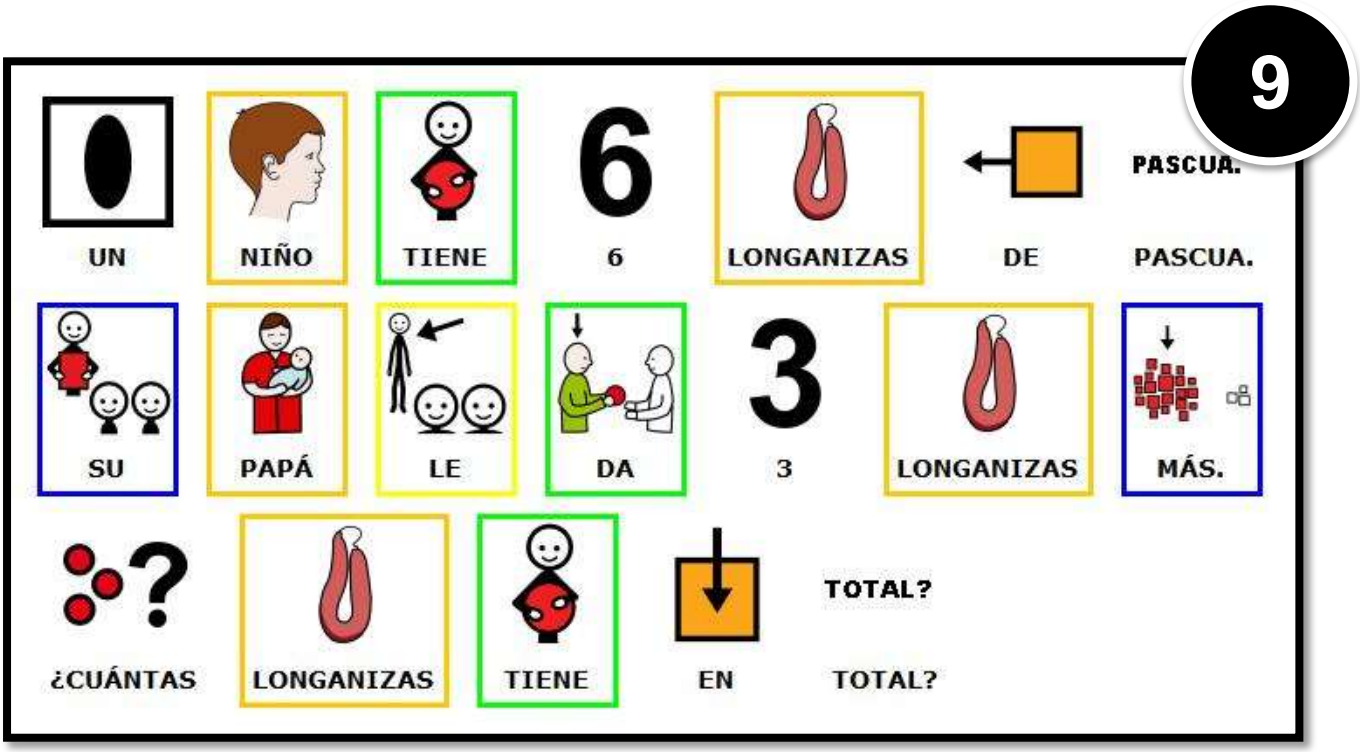

DATOS	OPERACIÓN + / -	RESULTADO
HAY:		
LE DAN:		

10

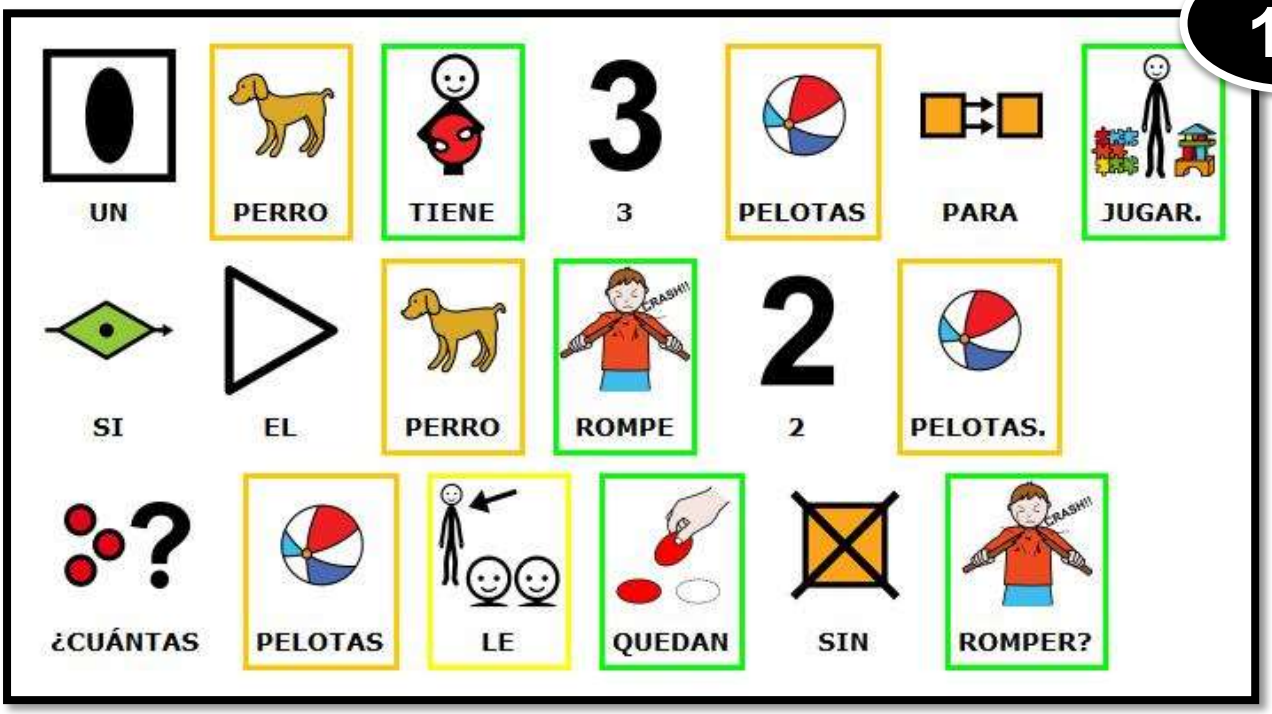

DATOS	OPERACIÓN + / -	RESULTADO
HAY:		
ROMPE:		

11

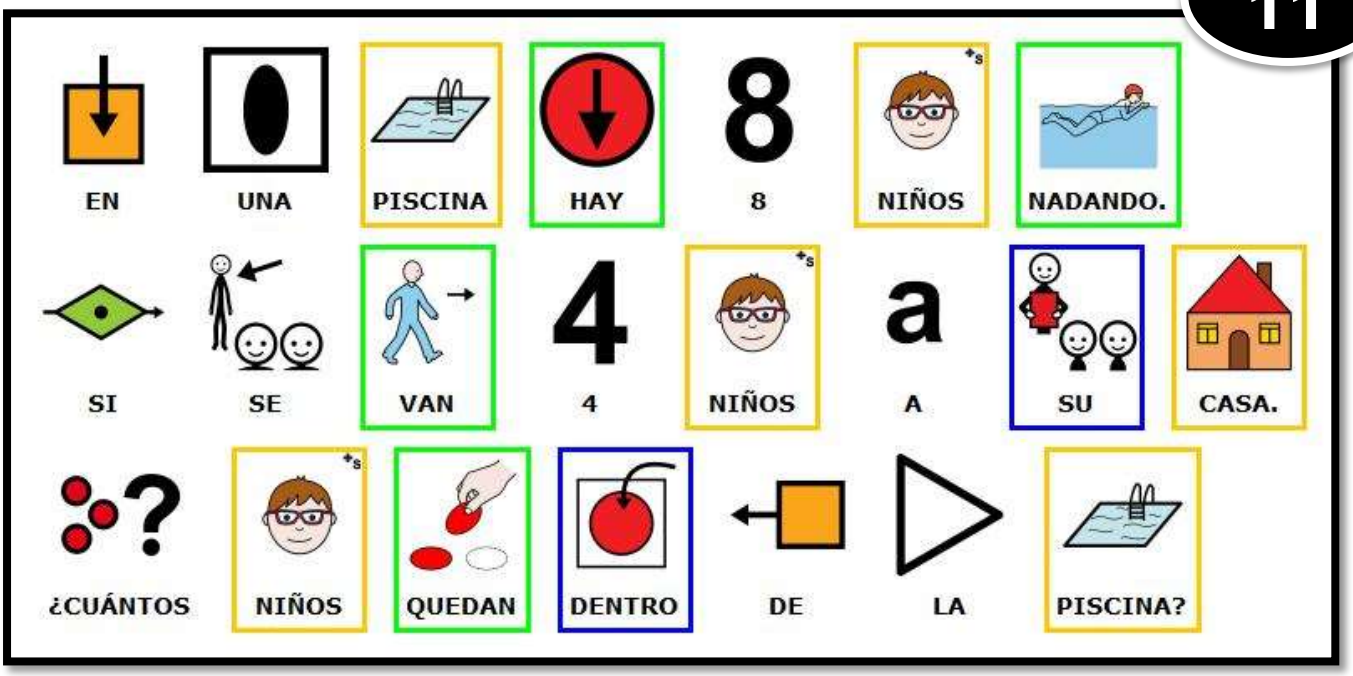

DATOS	OPERACIÓN + / -	RESULTADO
HAY:		
SE VAN		

12

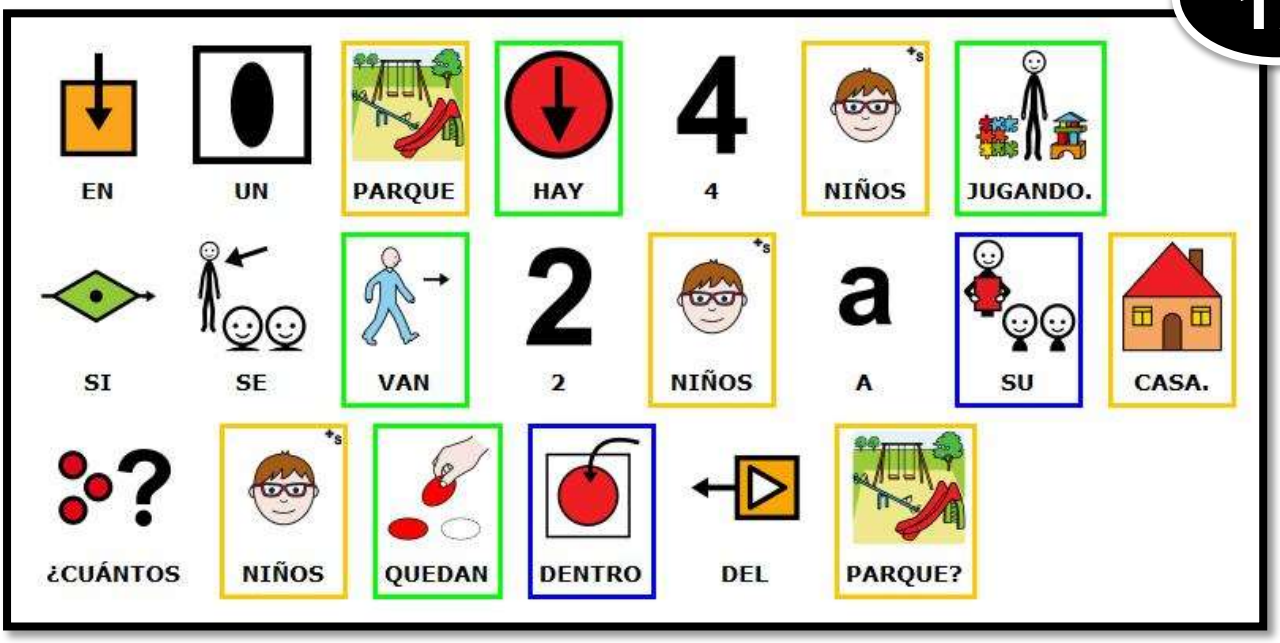

DATOS	OPERACIÓN + / -	RESULTADO
HAY:		
VAN:		

13

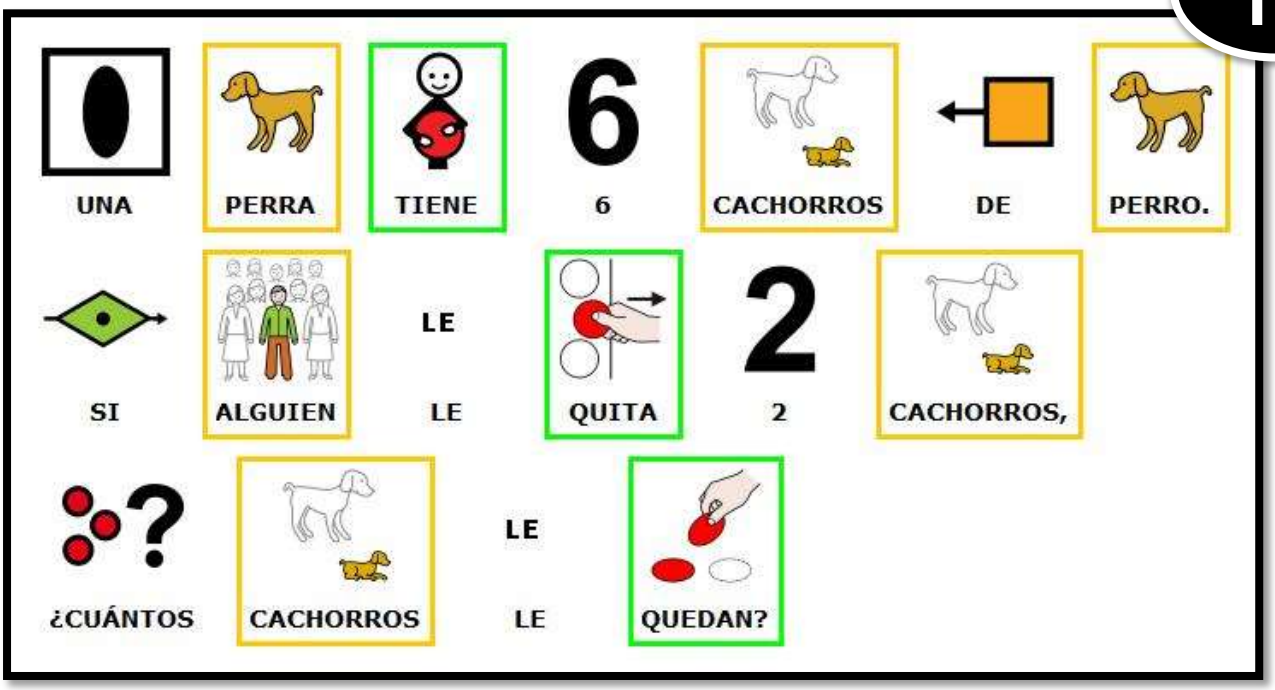

DATOS	OPERACIÓN + / -	RESULTADO
HAY:		
LE QUITAN		

14

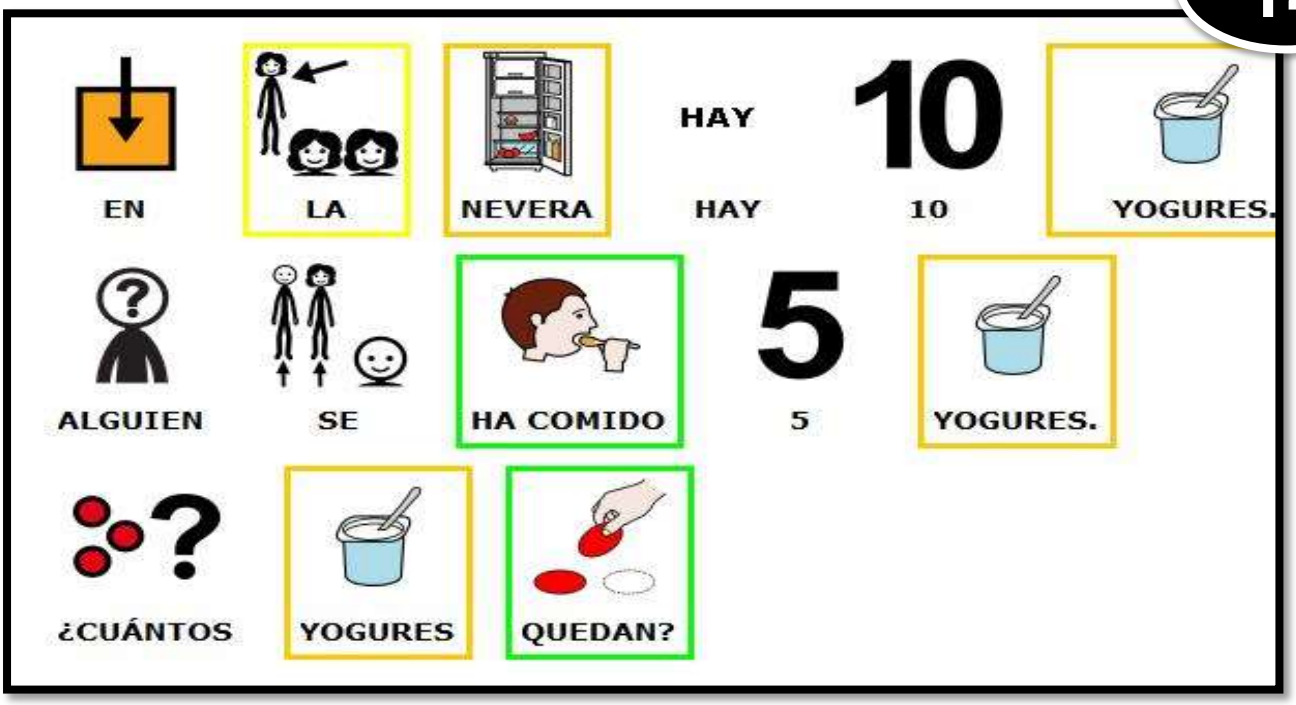

DATOS	OPERACIÓN + / -	RESULTADO
HAY:		
COME:		

15

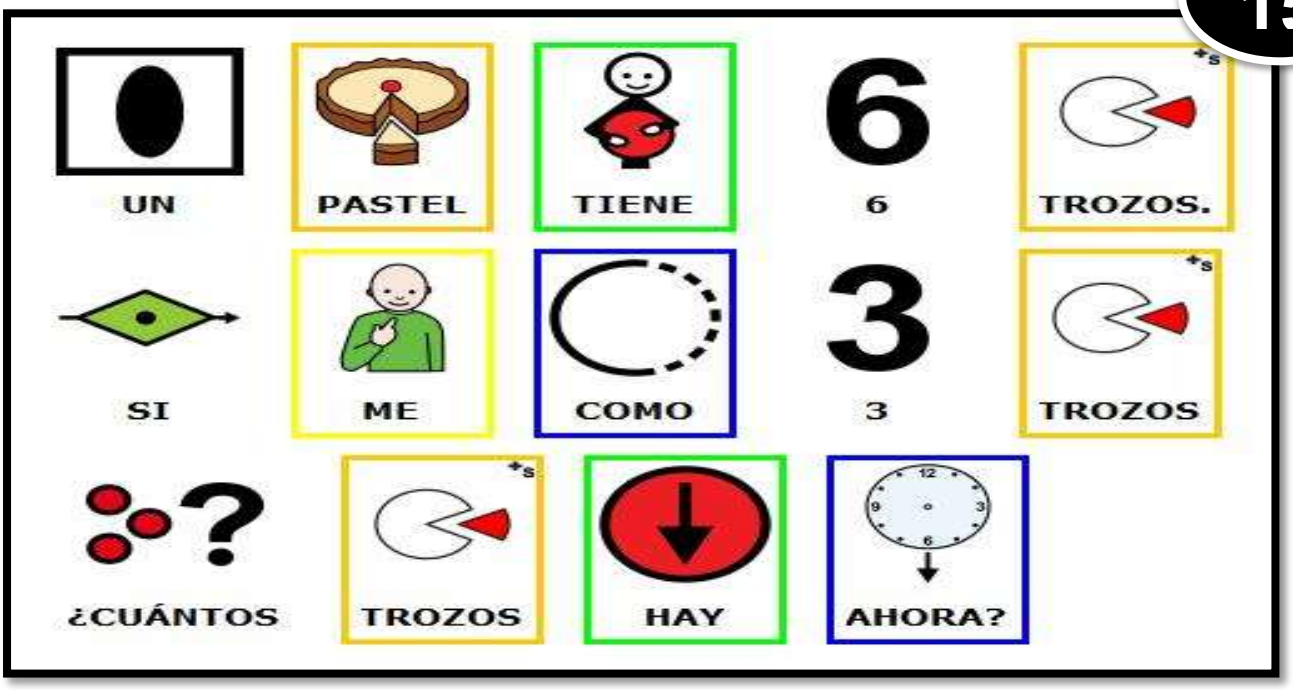

DATOS	OPERACIÓN + / -	RESULTADO
HAY:		
COME:		

16

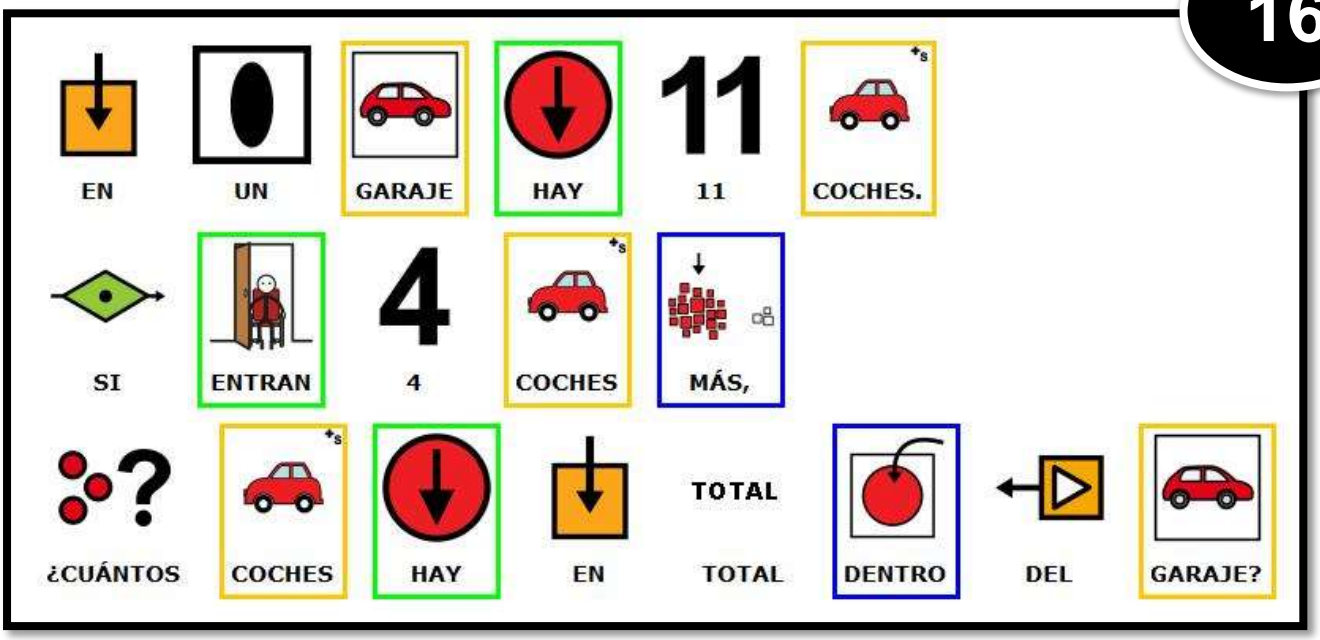

DATOS	OPERACIÓN + / -	RESULTADO
HAY:		
ENTRAN:		

PLANTILLAS PARA HACER

PROBLEMAS

(Plastificar y usar con velcro o similar)

PINTAR CON ROTULADOR VILEDA LOS OBJETOS DE LAS OPERACIONES O USAR ELEMENTOS MANIPULATIVOS

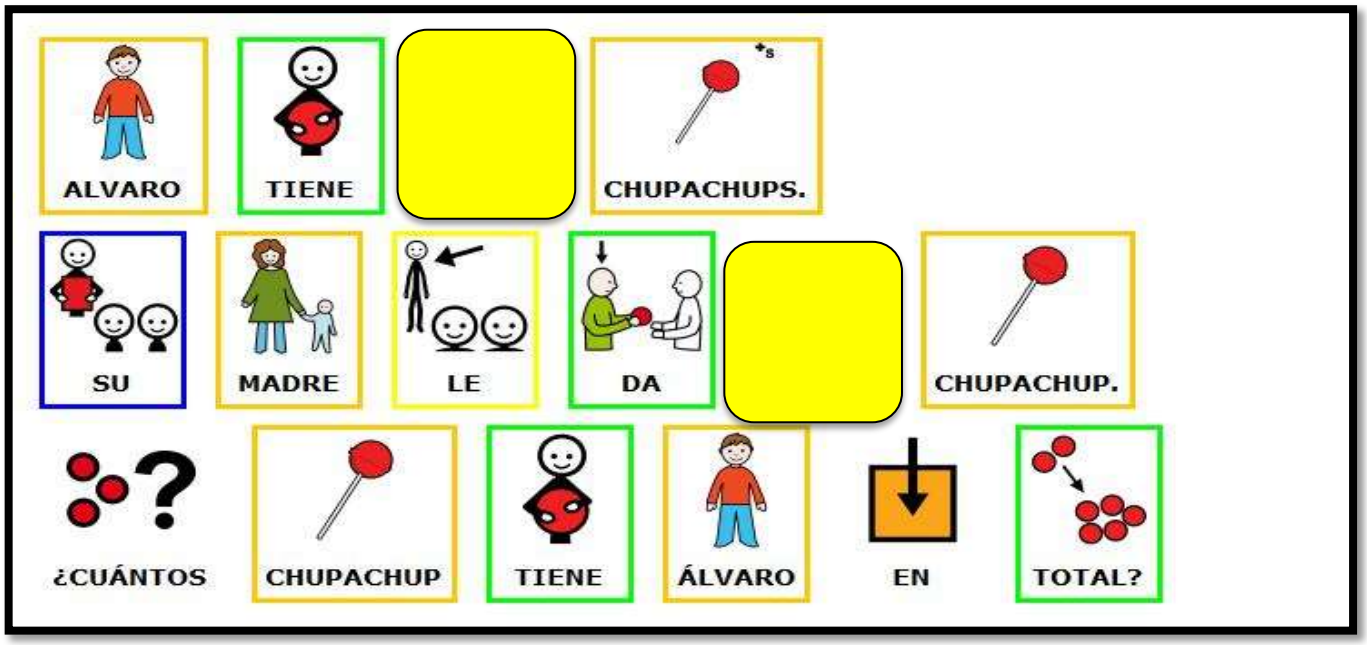

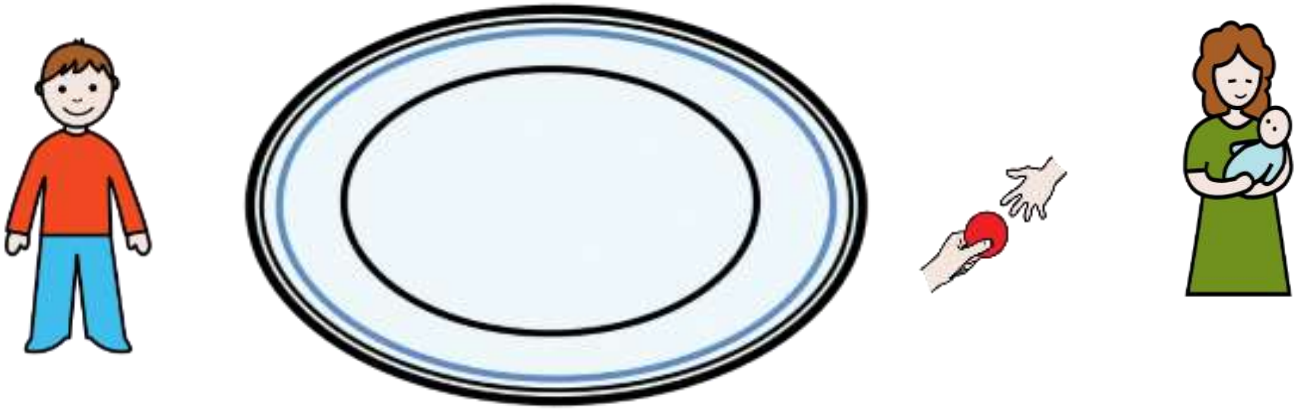

DATOS	OPERACIÓN + / -	RESULTADO
HAY:		
LE DAN:		

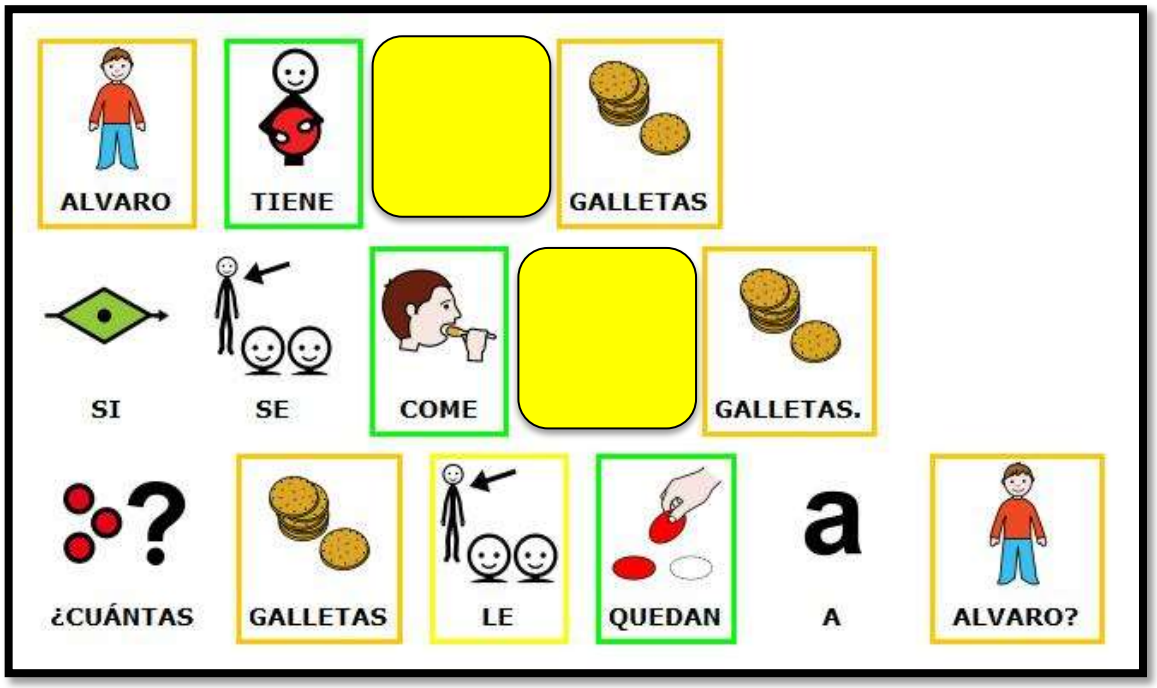

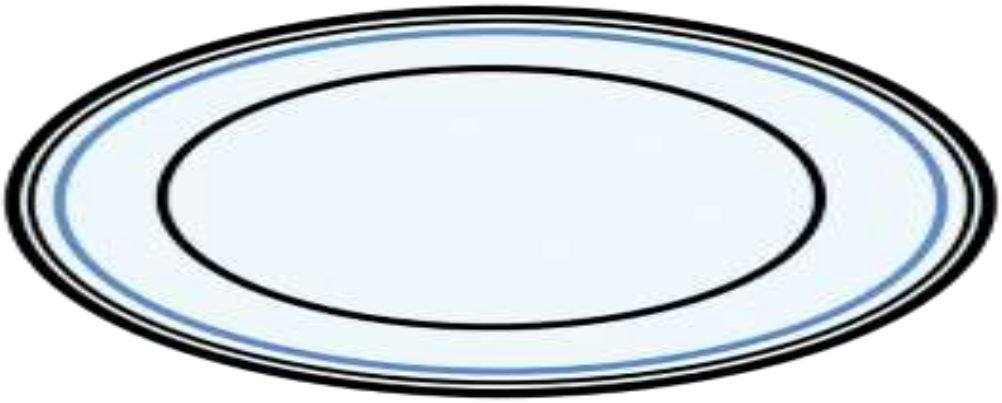

DATOS	OPERACIÓN + / -	RESULTADO
HAY:		
COME:		

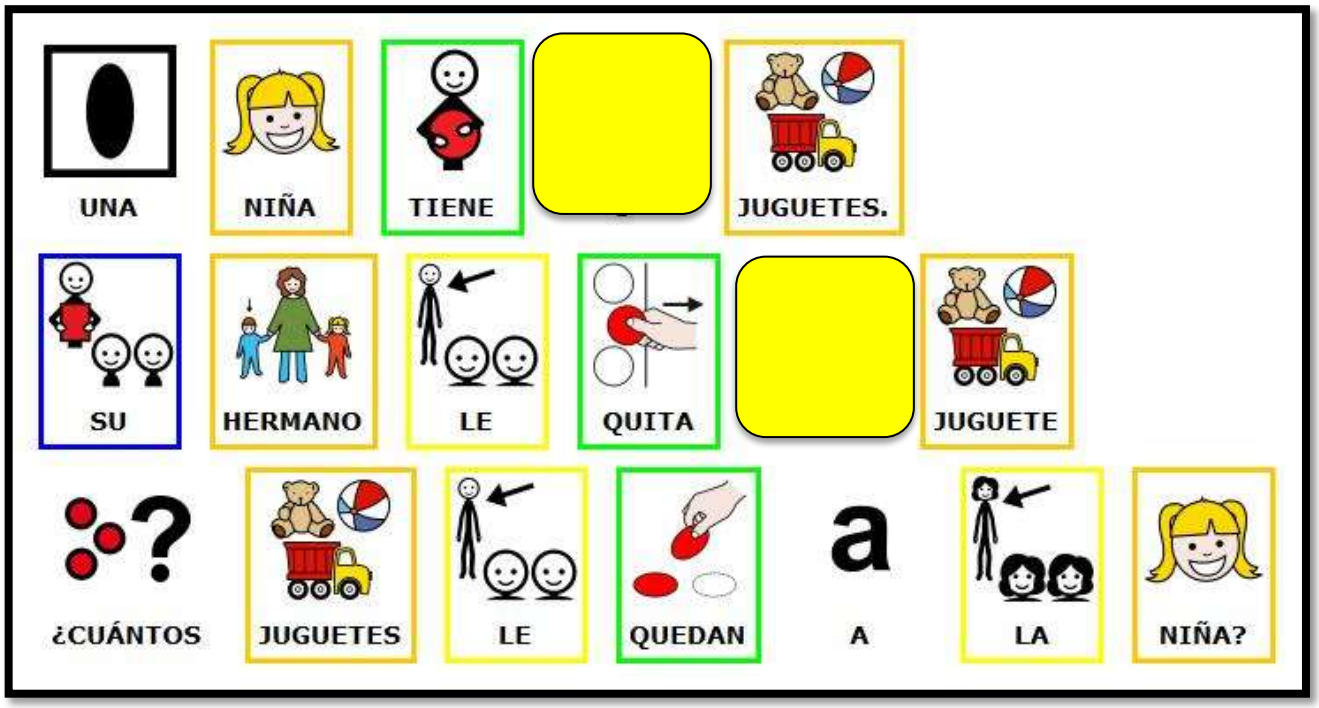

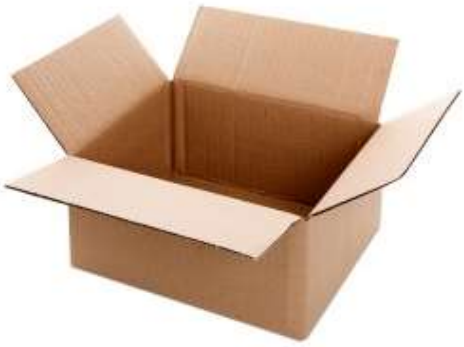

DATOS	OPERACIÓN + / -	RESULTADO
HAY:		
LE QUITAN		

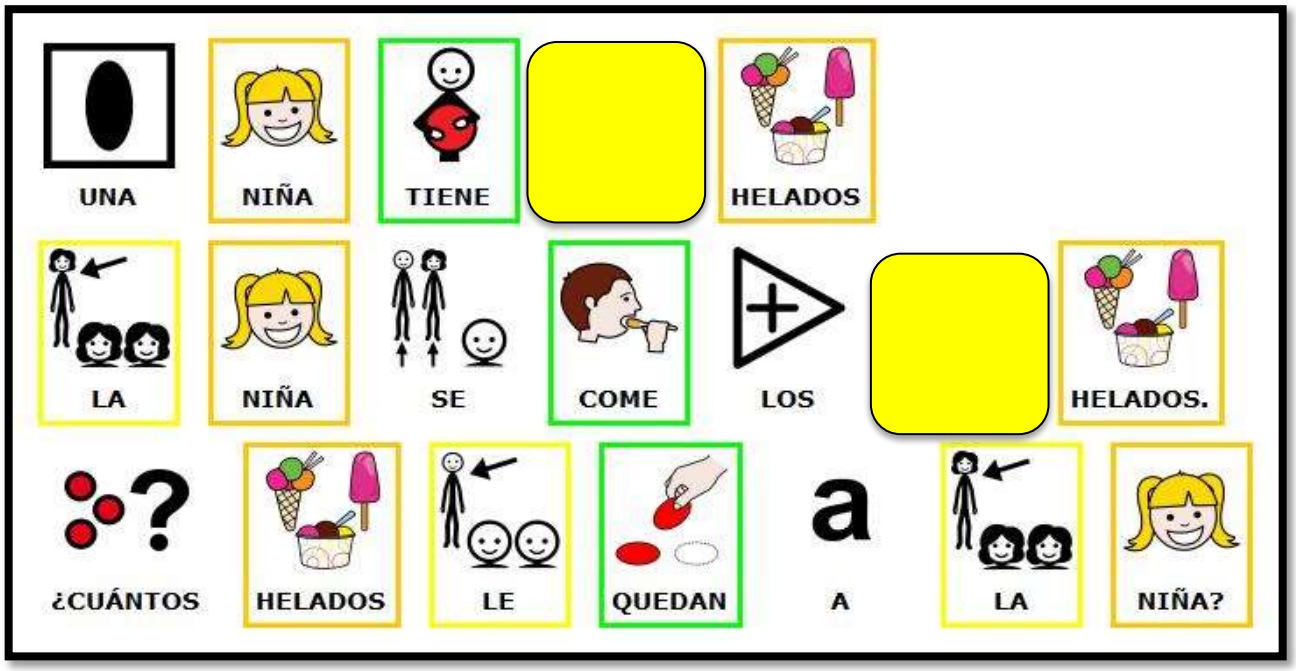

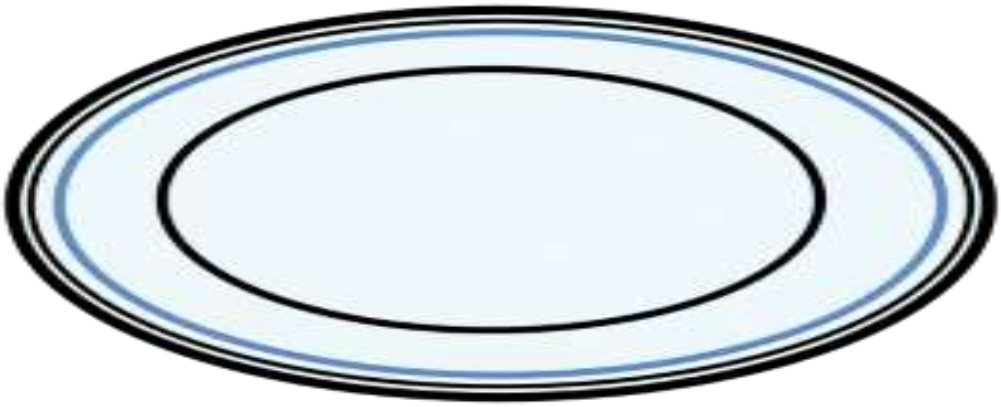

DATOS	OPERACIÓN + / -	RESULTADO
HAY:		
COME:		

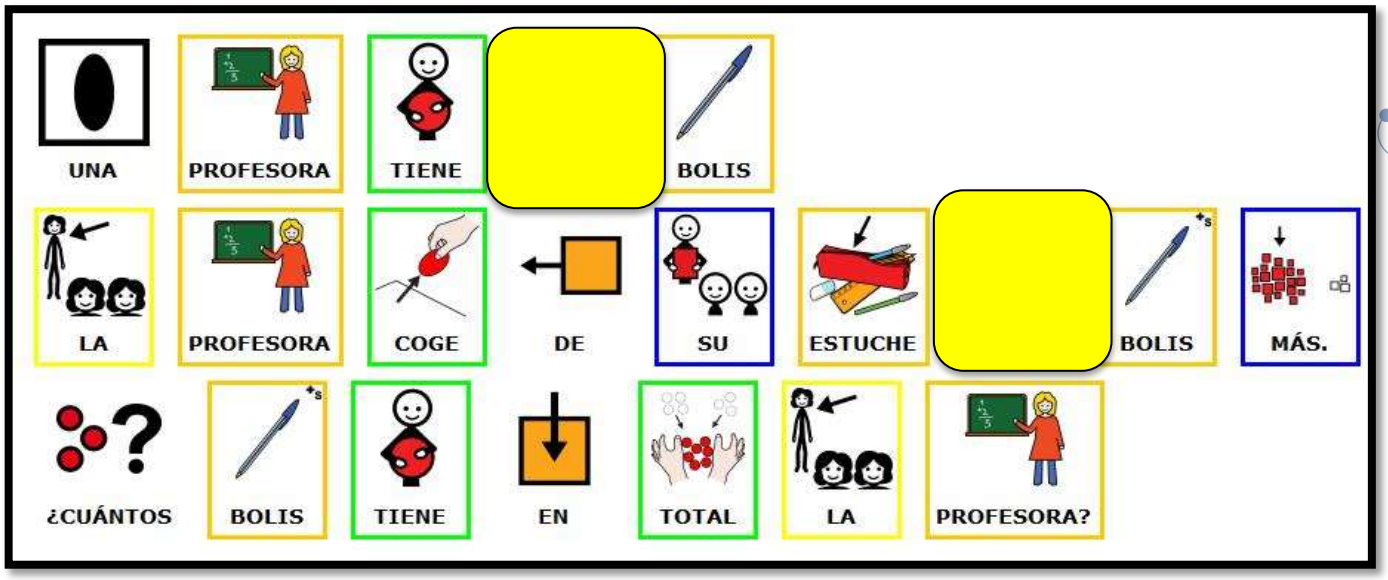

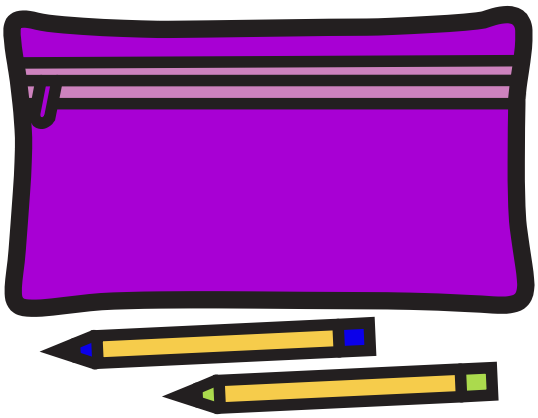

DATOS	OPERACIÓN + / -	RESULTADO
HAY:		
COGE:		

EJERCITEA https://ejercitea.wixsite.com/ejercitea PICTOGRAMAS: Autor Sergio Palao, ARASAAC
LICENCIA: CC (BY-NC-SA). Otras imágenes: https://pixabay.com/es/, https://www.pngocean.com/
MATERIAL REALIZADO POR SONIA VILLANUEVA GARNICA
TÉCNICO SUPERIOR EN INTEGRACIÓN SOCIAL
ASISTENTE TERAPEUTICO INFANTIL EN EDUCACIÓN PRIMARIA

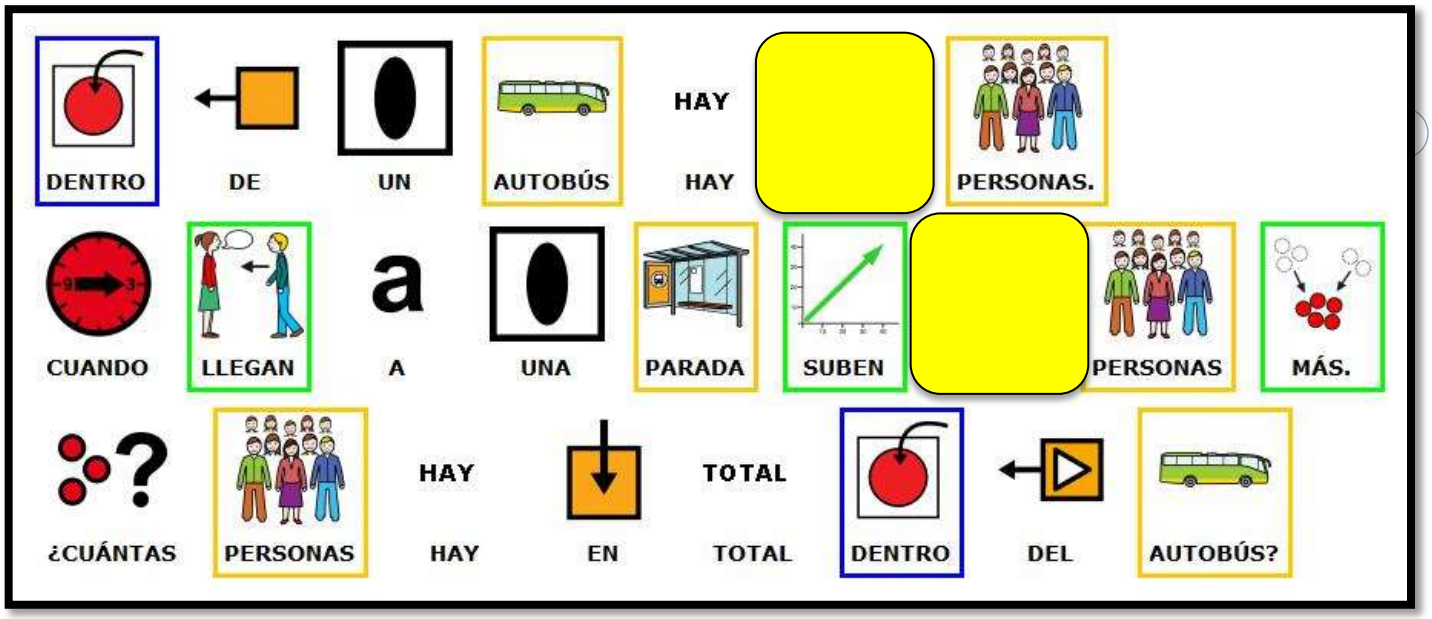

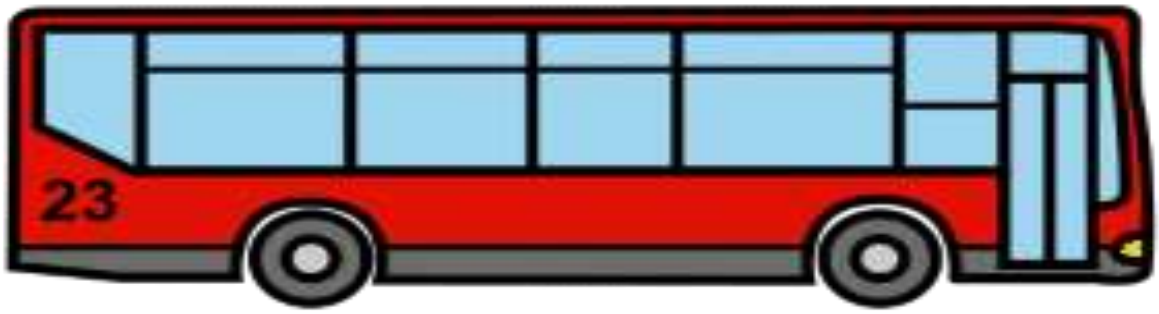

DATOS	OPERACIÓN + / -	RESULTADO
HAY:		
SUBEN: SUBEN		

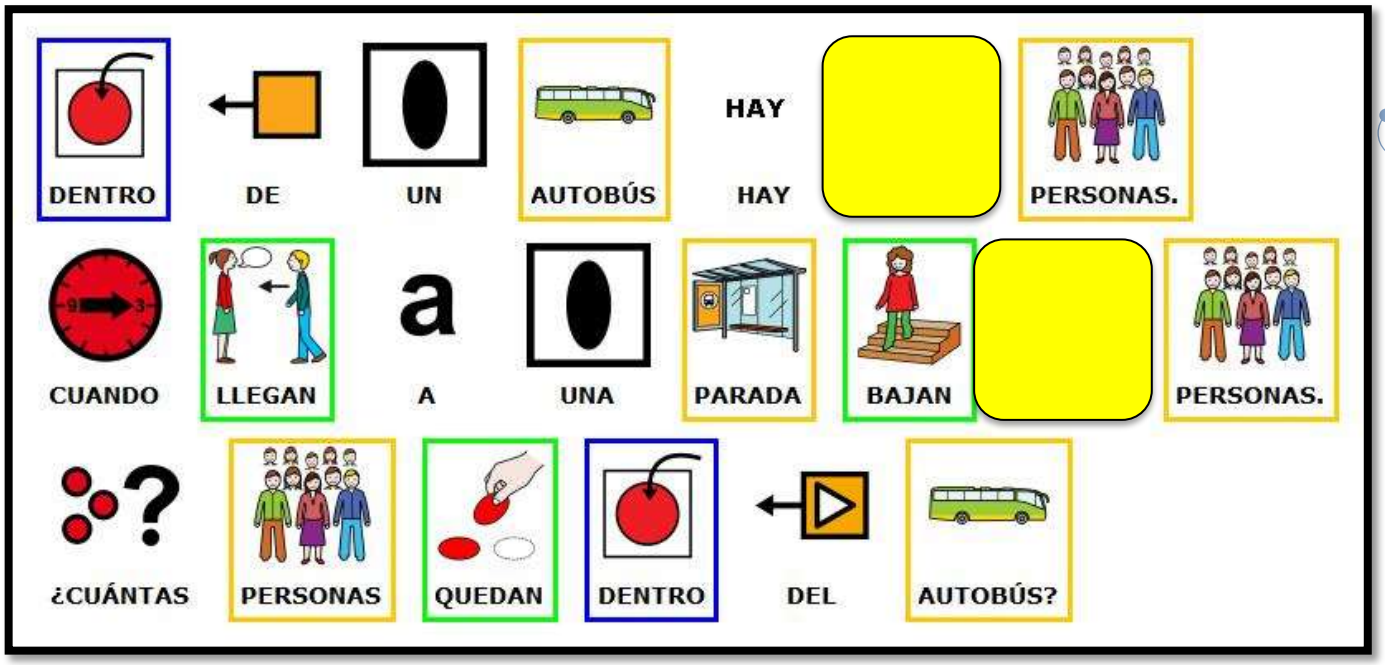

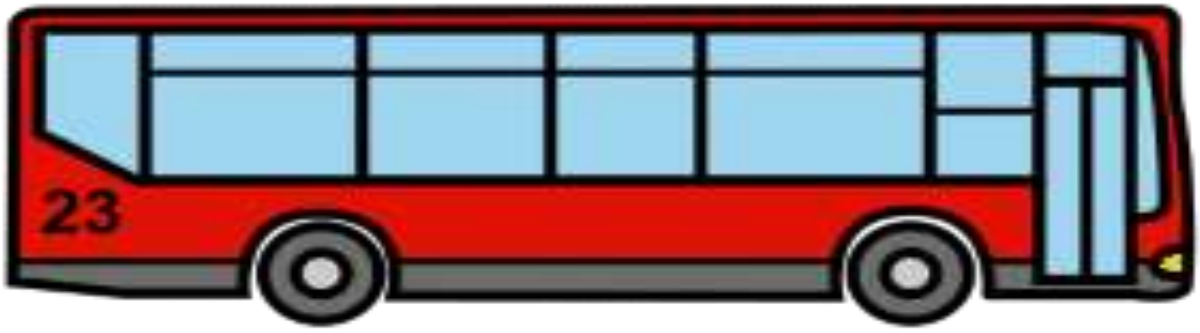

DATOS	OPERACIÓN + / -	RESULTADO
HAY:		
BAJAN:		

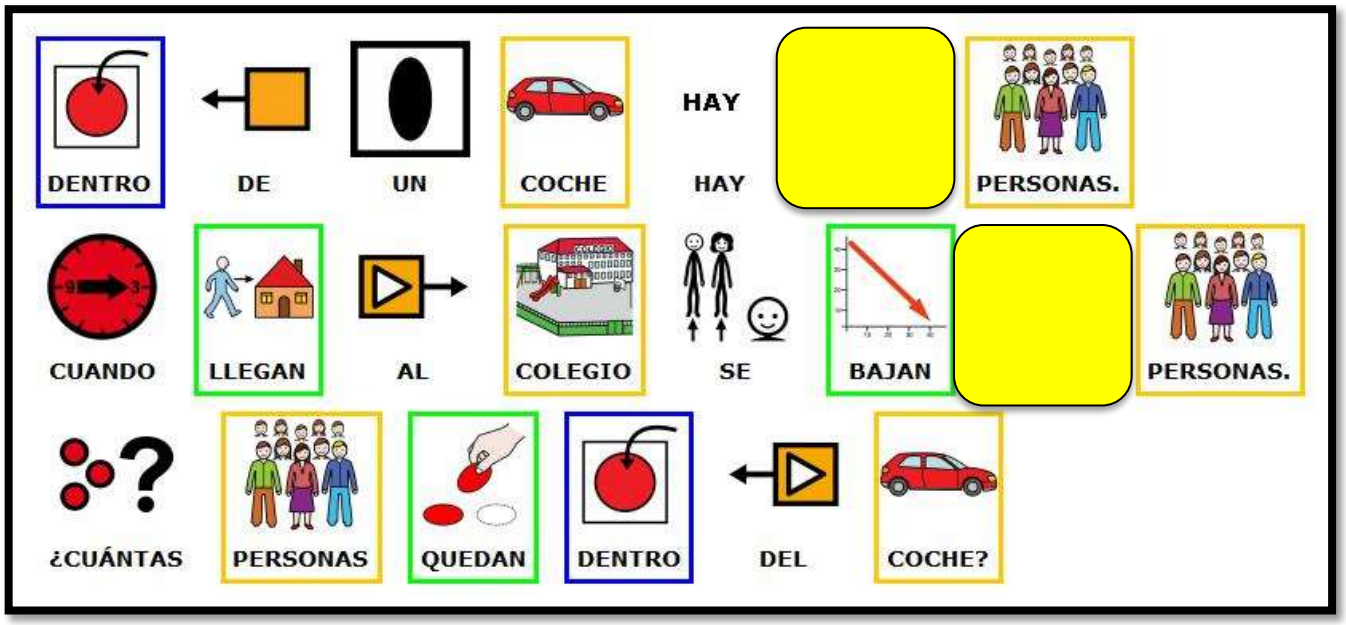

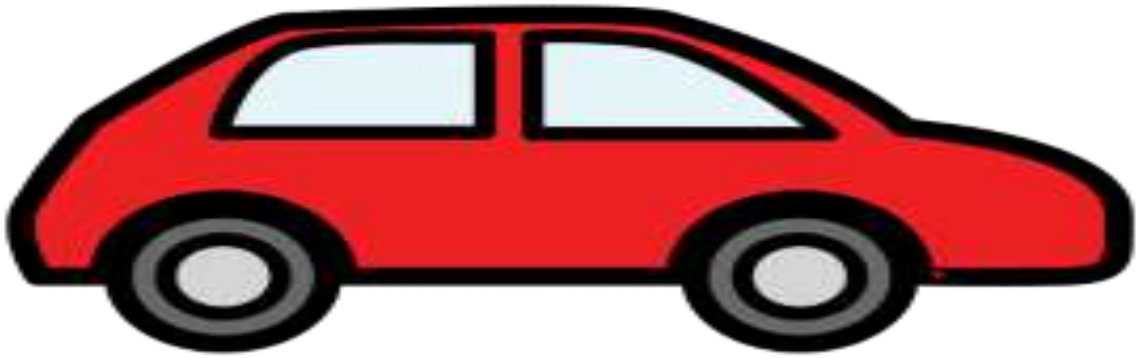

DATOS	OPERACIÓN + / -	RESULTADO
HAY:		
BAJAN:		

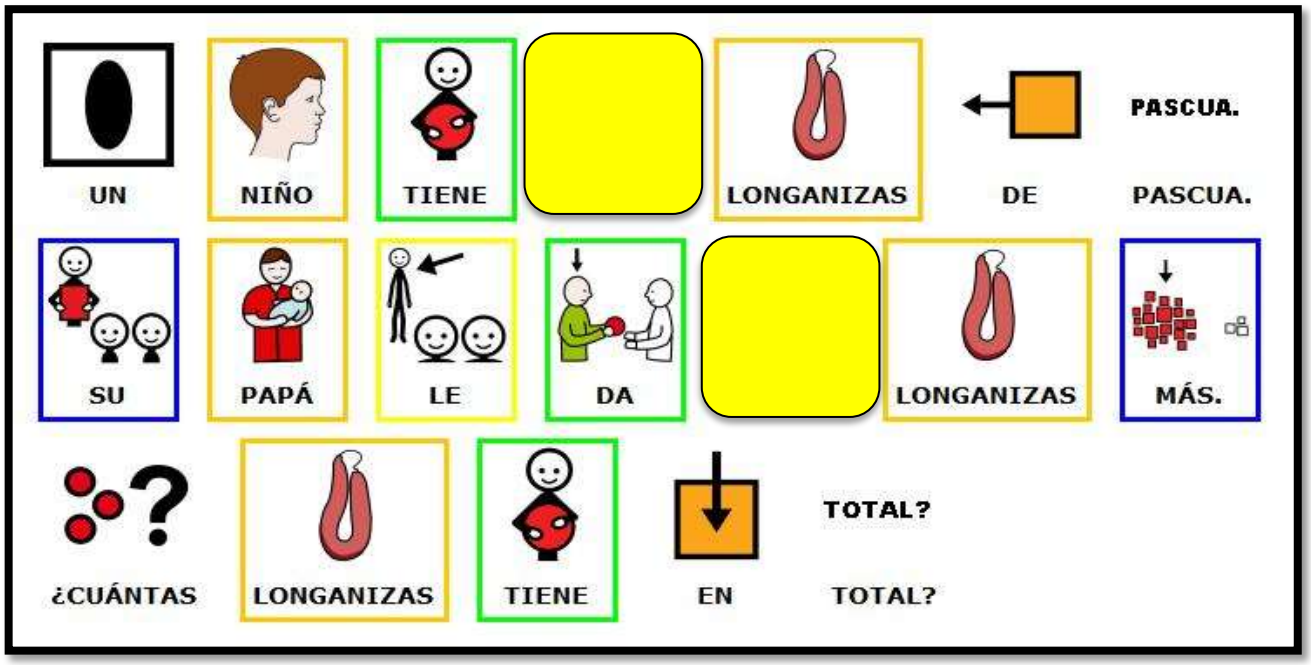

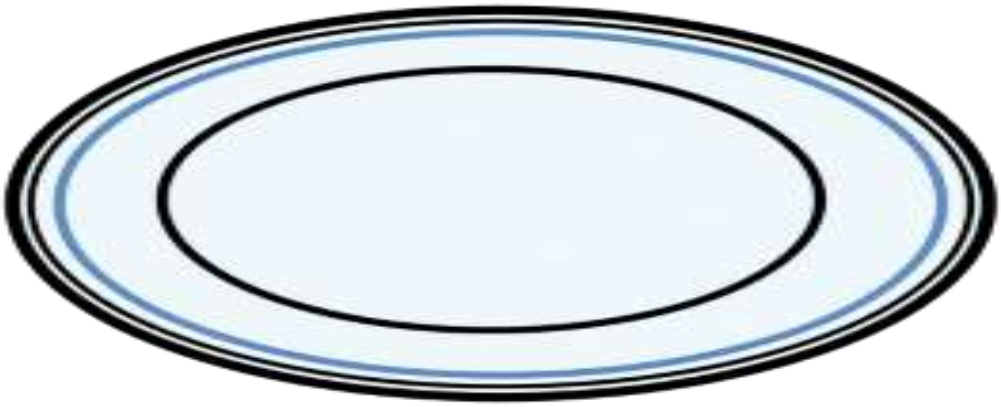

DATOS	OPERACIÓN + / -	RESULTADO
HAY:		
LE DAN:		

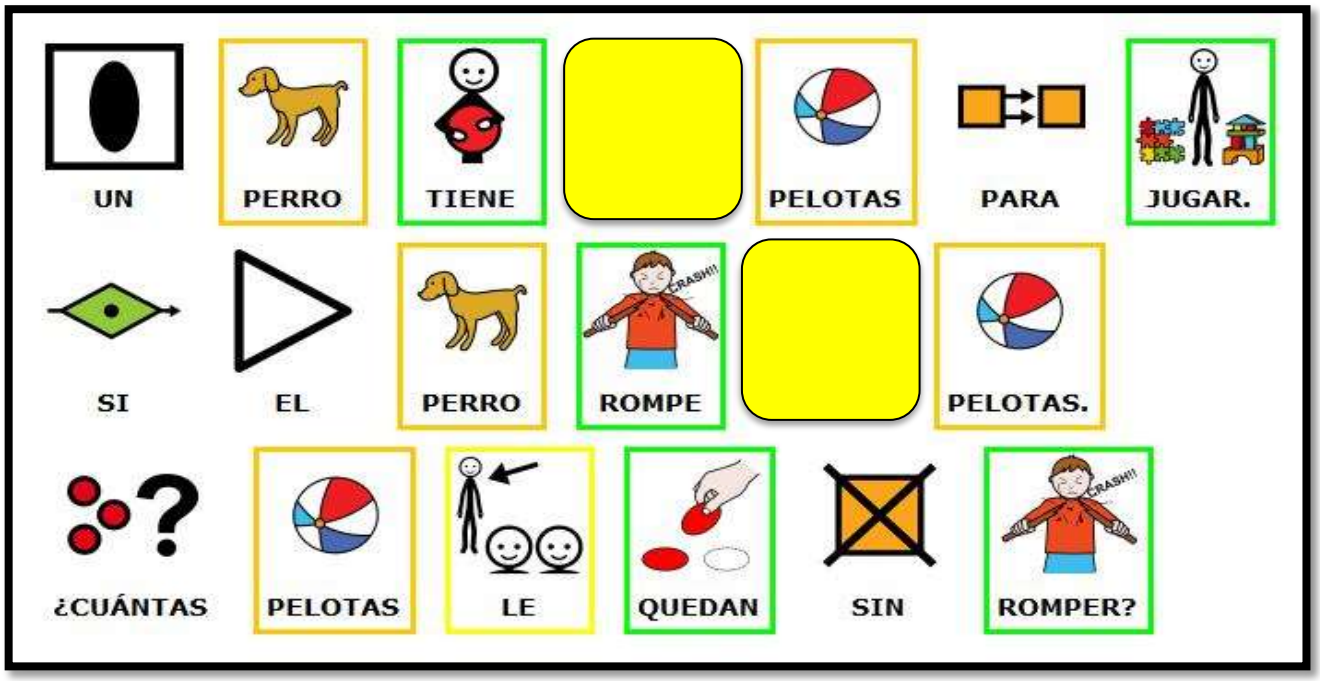

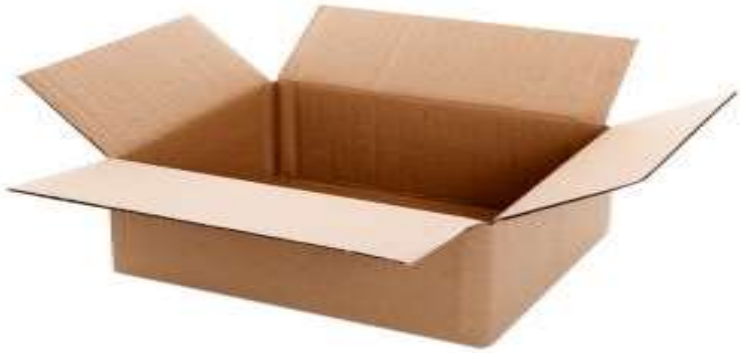

DATOS	OPERACIÓN + / -	RESULTADO
HAY:		
ROMPE:		

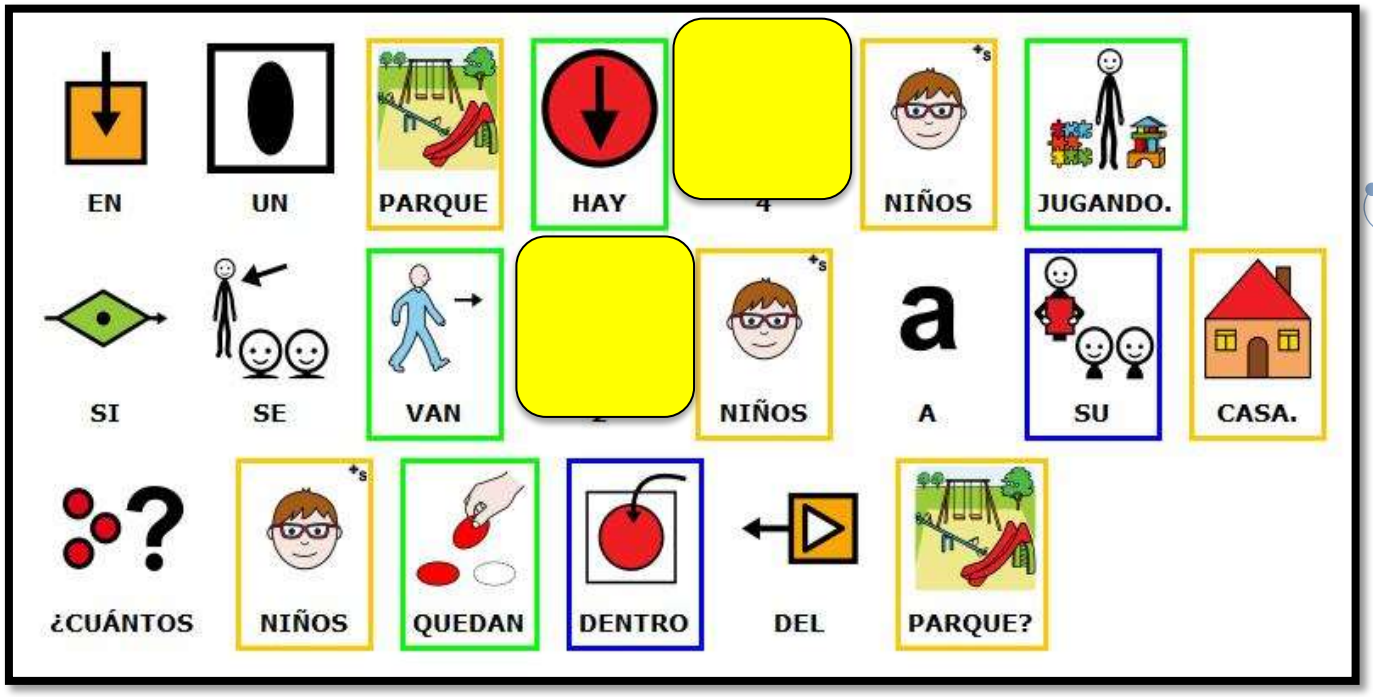

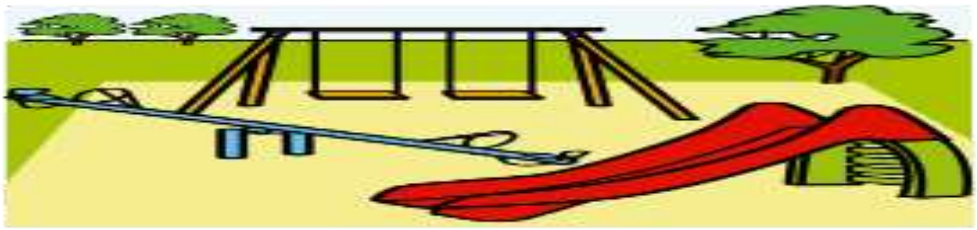

DATOS	OPERACIÓN + / -	RESULTADO
HAY:		
SE DAN: SE VAN:		

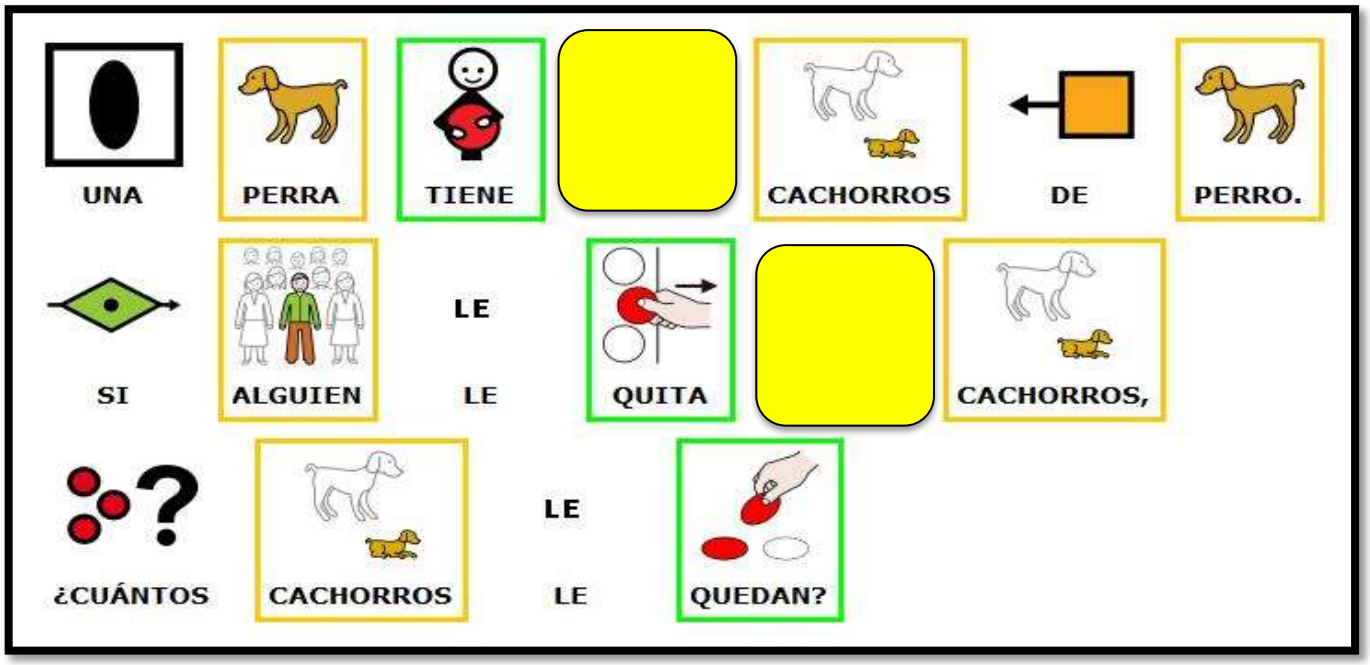

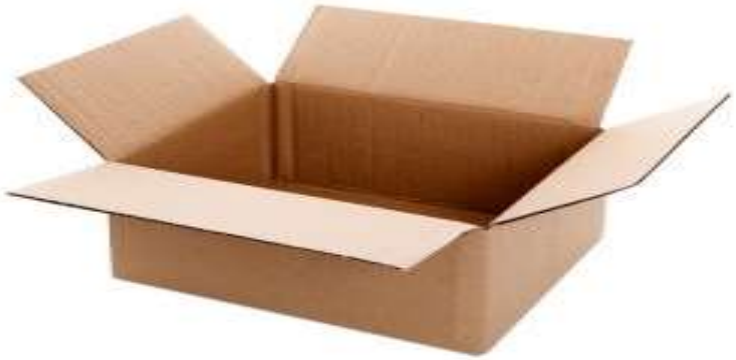

DATOS	OPERACIÓN + / -	RESULTADO
HAY:		
LE QUITAN		

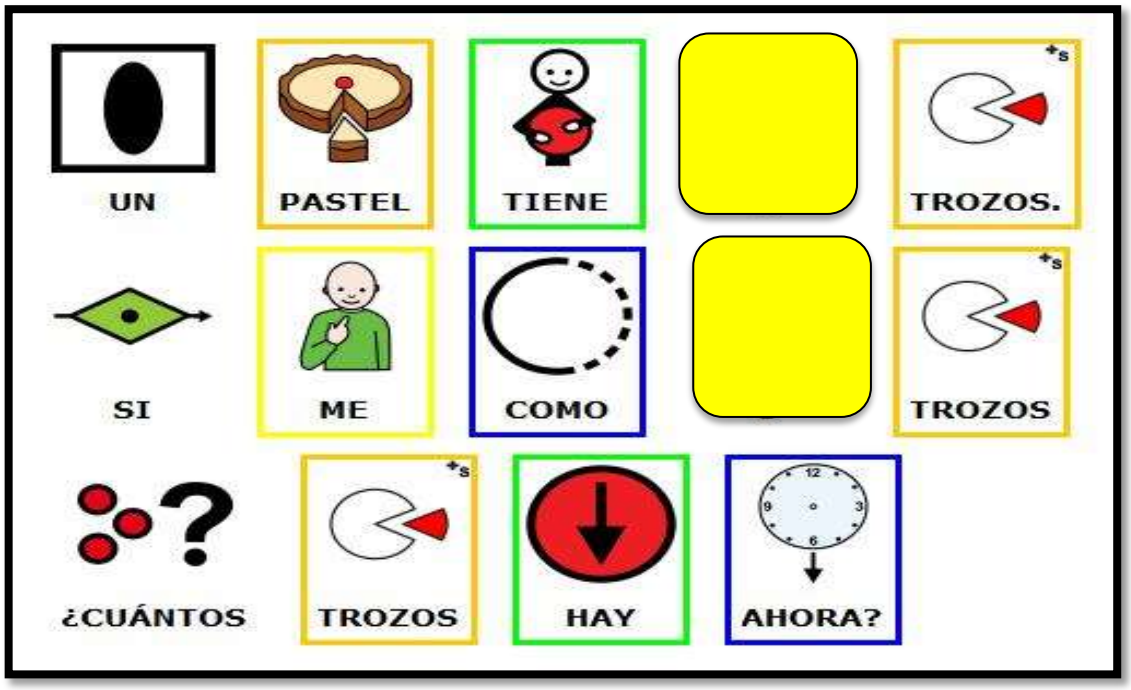

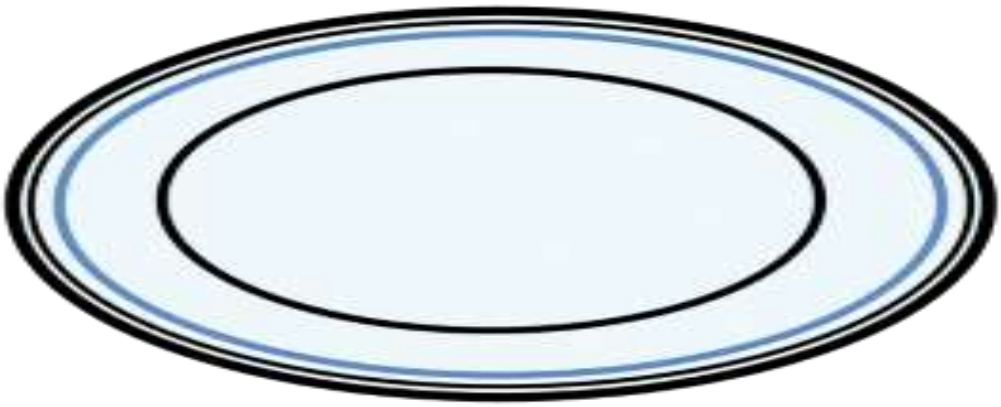

DATOS	OPERACIÓN + / -	RESULTADO
HAY:		
ME COMO		

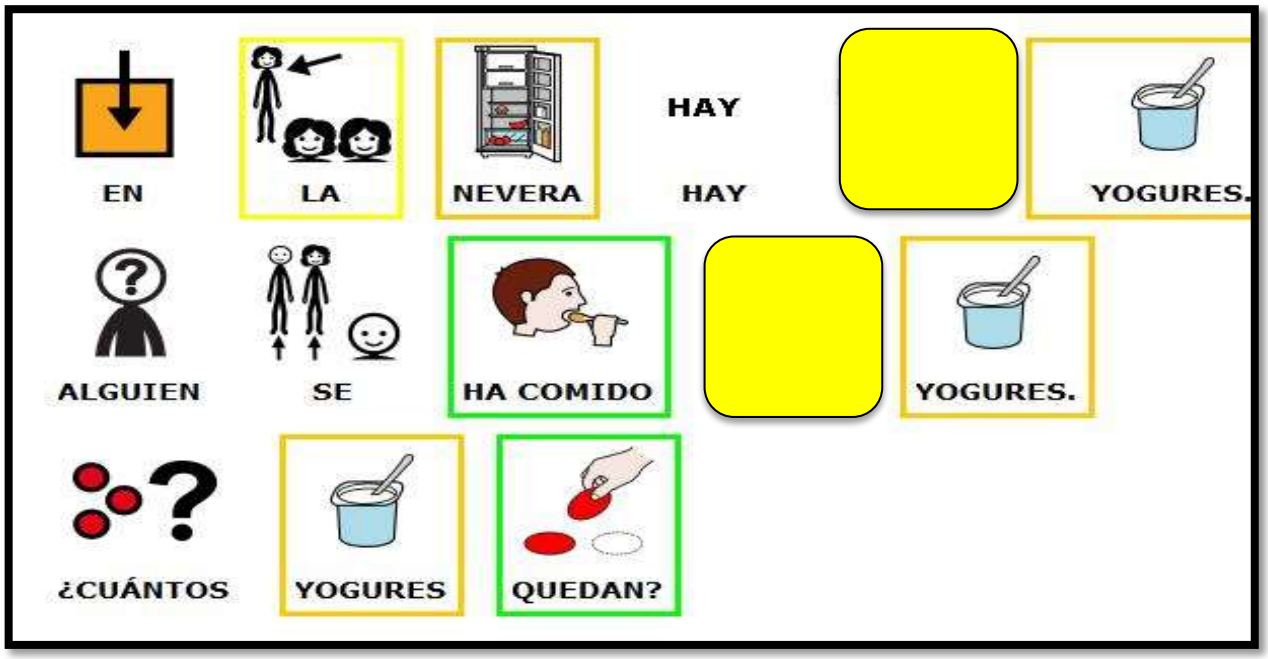

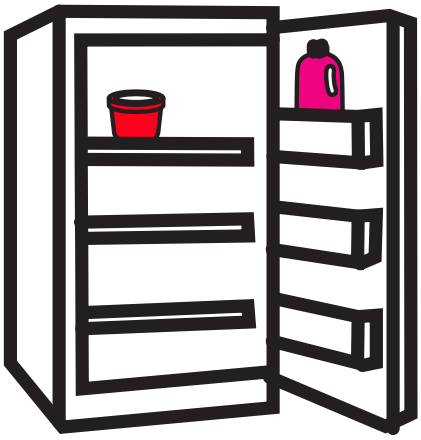

DATOS	OPERACIÓN + / -	RESULTADO
HAY:		
HA COMIDO		

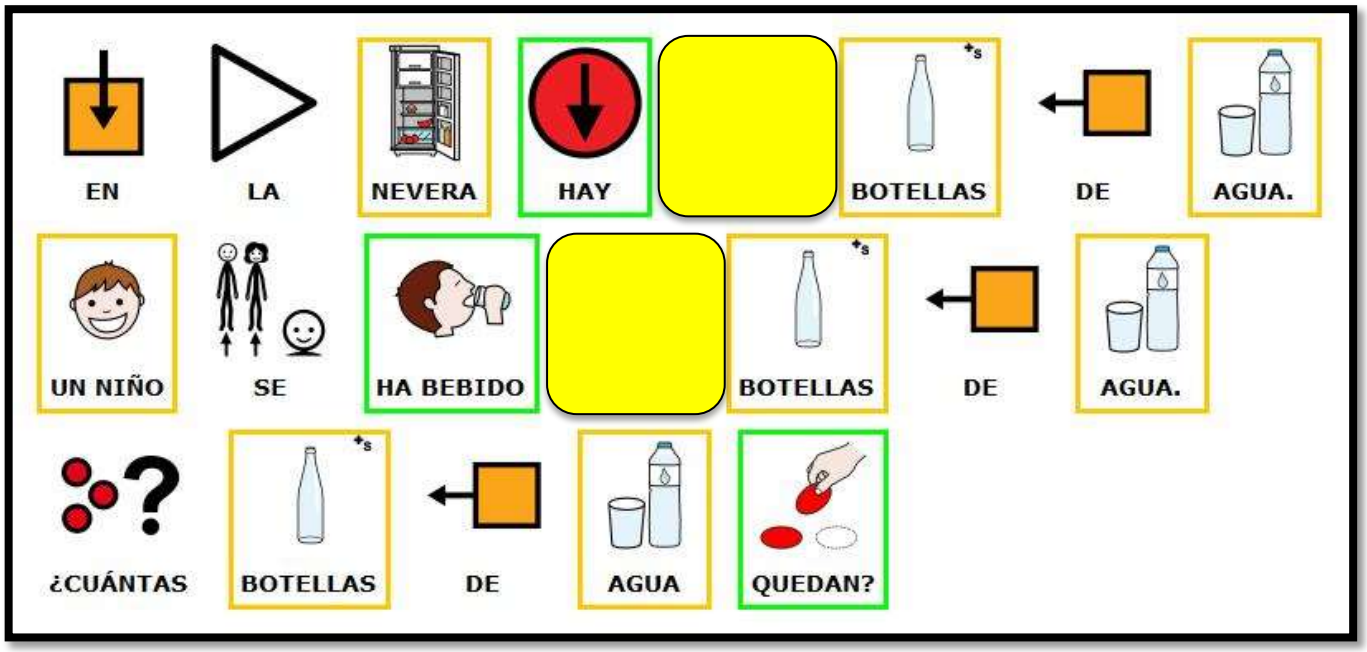

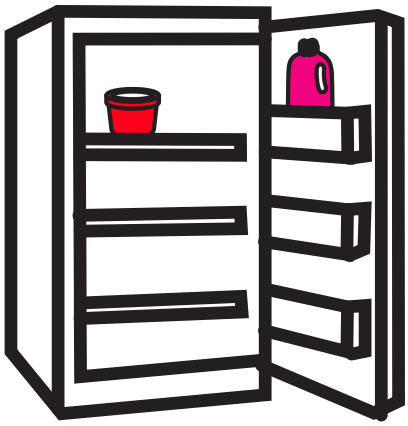

DATOS	OPERACIÓN + / -	RESULTADO
HAY:		
SE BEBE:		

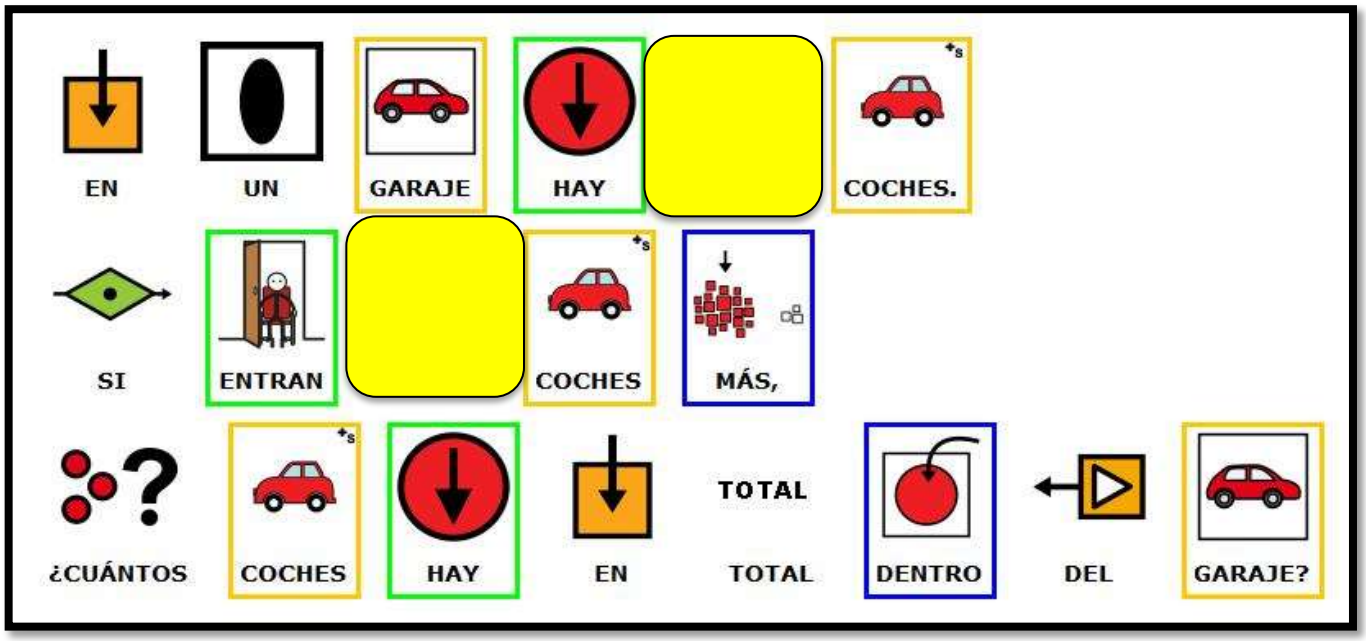

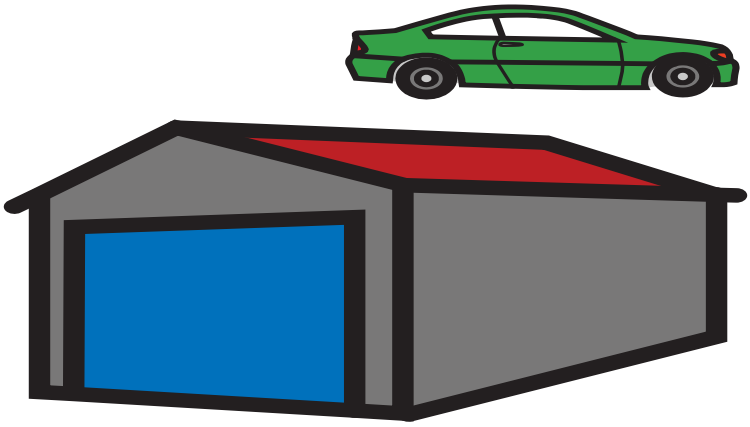

DATOS	OPERACIÓN + / -	RESULTADO
HAY:		
ENTRAN:		

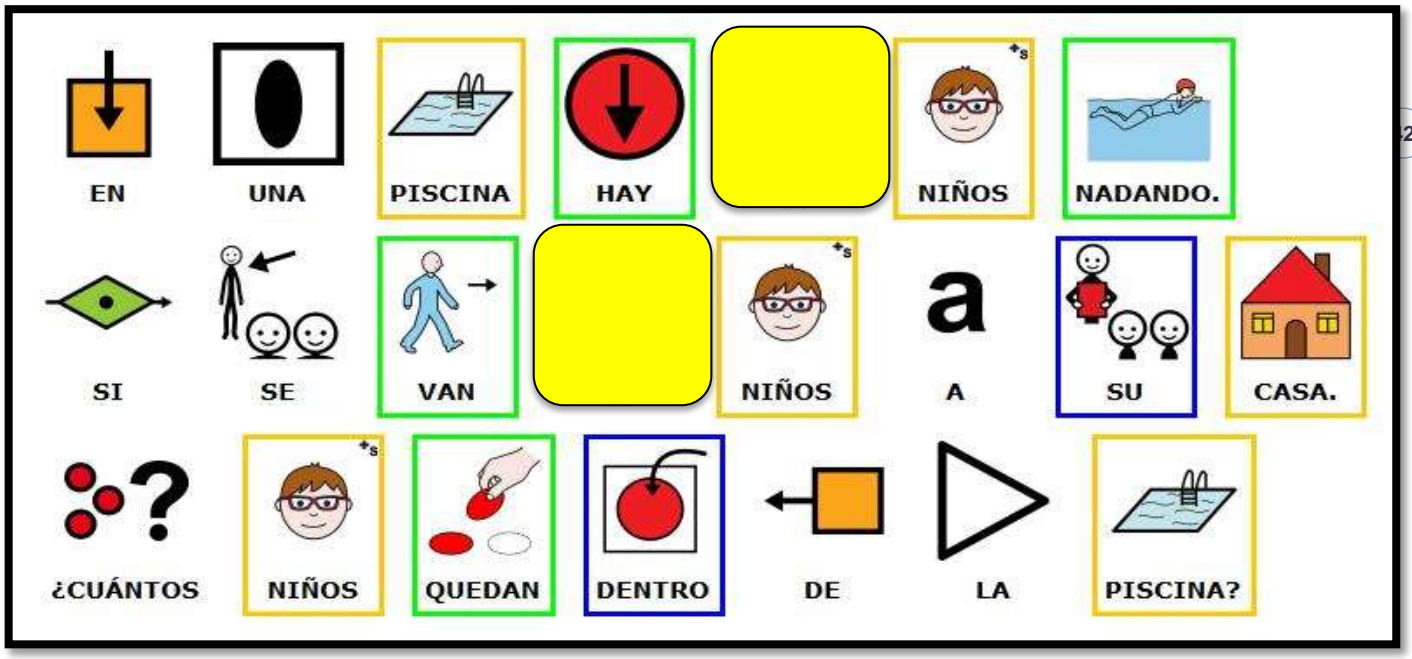

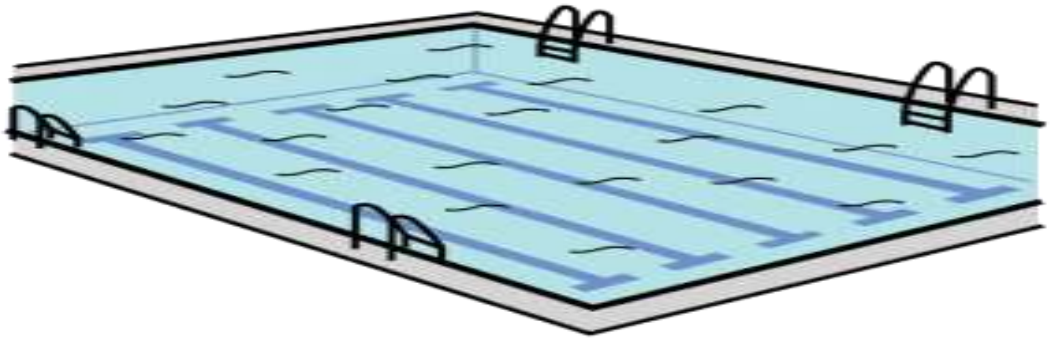

DATOS	OPERACIÓN + / -	RESULTADO
HAY:		
SE VAN:		