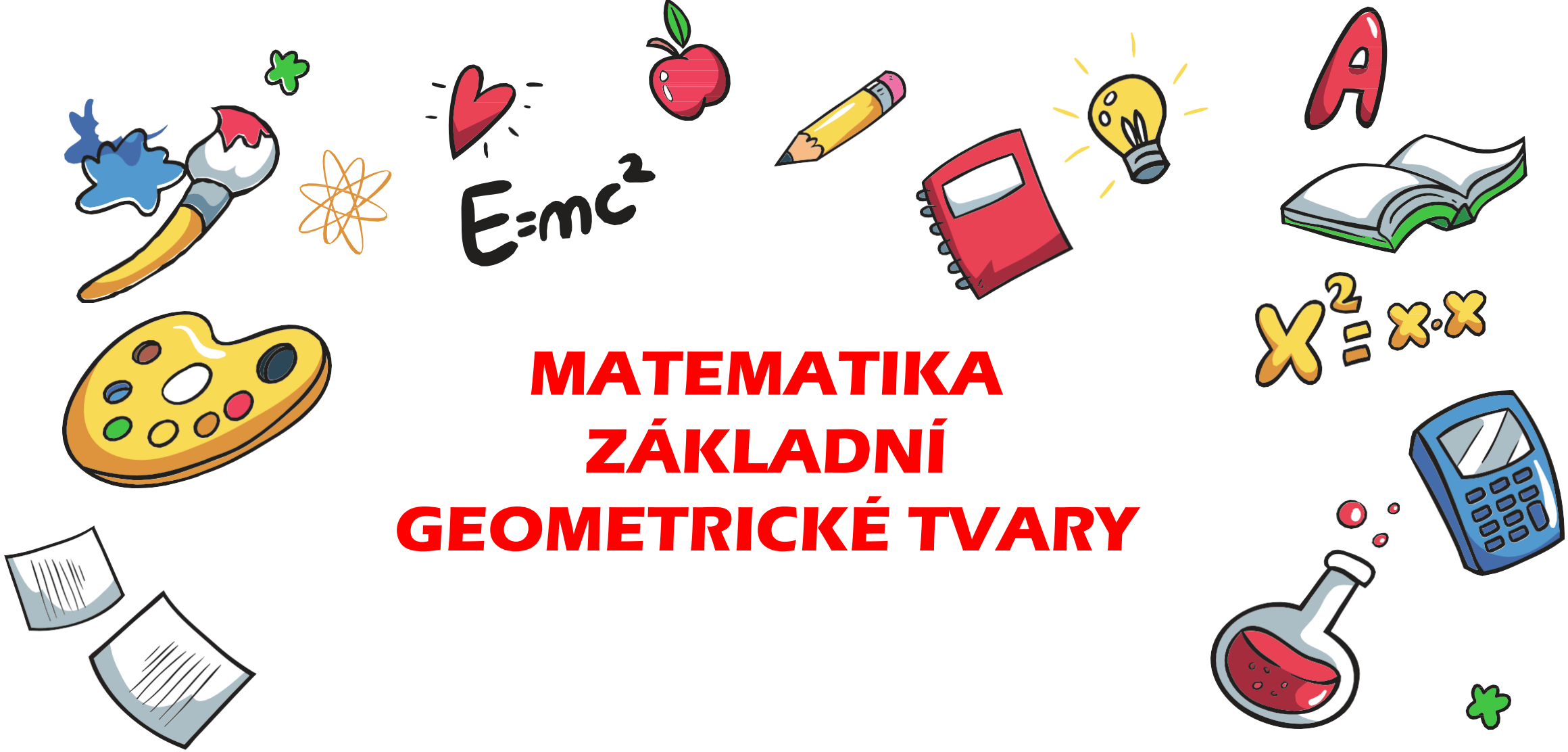

MATEMATIKA ZÁKLADNÍ GEOMETRICKÉ TVARY

Autor pictogramas: *Sergio Palao* ***Procedencia:*** *ARASAAC (http://arasaac.org)* ***Licencia:*** *CC (BY-NC-SA)*
Autor: *Ignacio Cornejo*

ČÁSTI HODINY

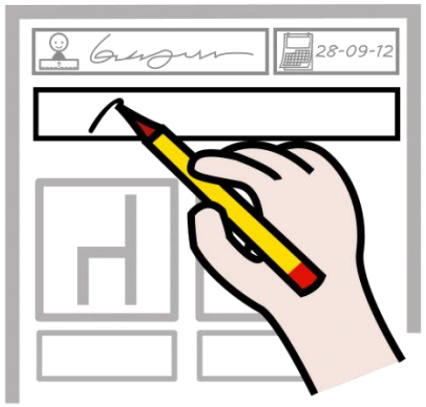

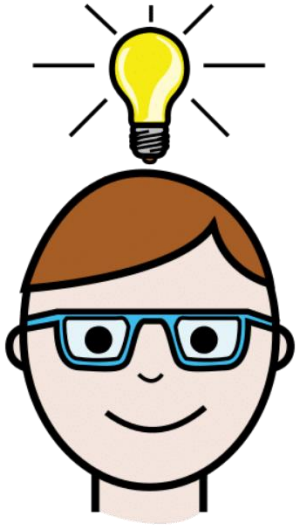

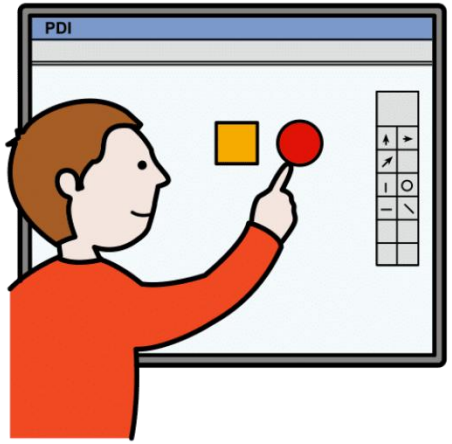

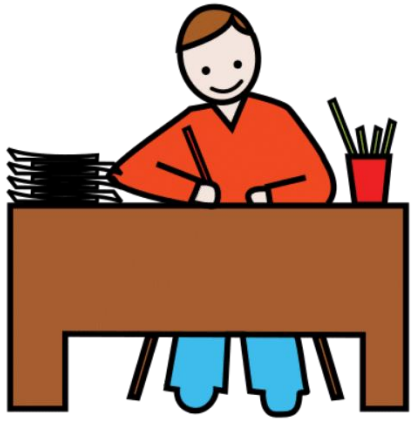

Autor pictogramas: *Sergio Palao* ***Procedencia:*** *ARASAAC (http://arasaac.org)* ***Licencia:*** *CC (BY-NC-SA)*
Autor: *Ignacio Cornejo*

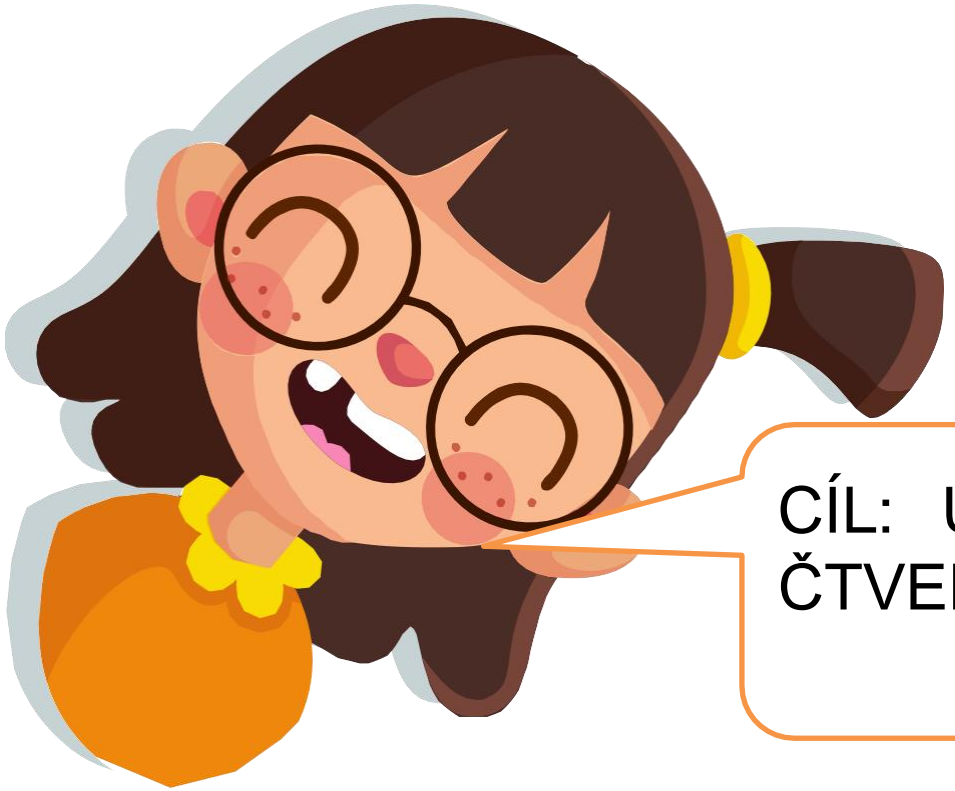

CÍL: URČIT ZÁKLADNÍ GEOMETRICKÝ TVAR – ČTVEREC, OBDÉLNÍK, TROJÚHELNÍK, KRUH.

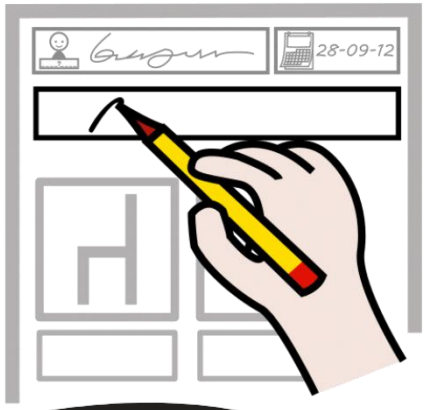

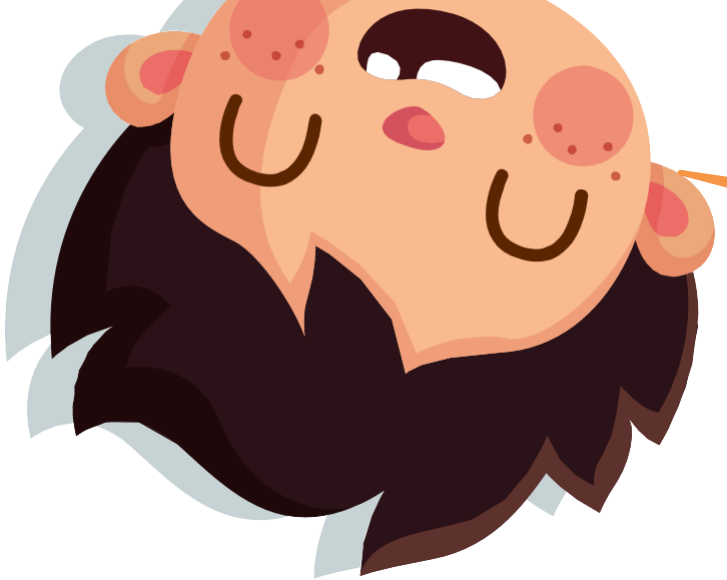

PŘIPOMENEME SI:

EXISTUJÍ DVA TYPY ČAR – ROVNÁ, KŘIVÁ

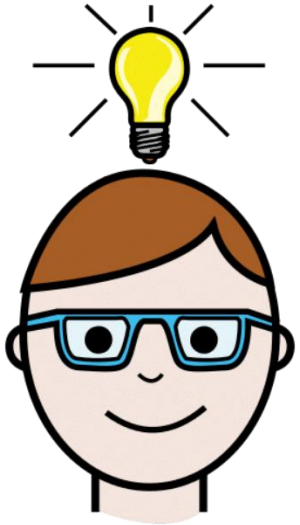

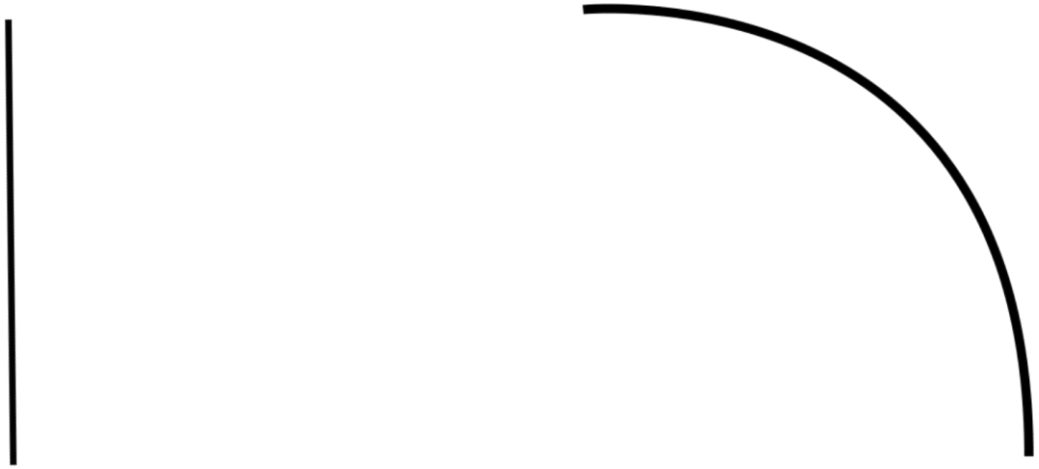

ROVNÁ **KŘIVÁ**

Autor pictogramas: *Sergio Palao* ***Procedencia:*** *ARASAAC (http://arasaac.org)* ***Licencia:*** *CC (BY-NC-SA)*
Autor: *Ignacio Cornejo*

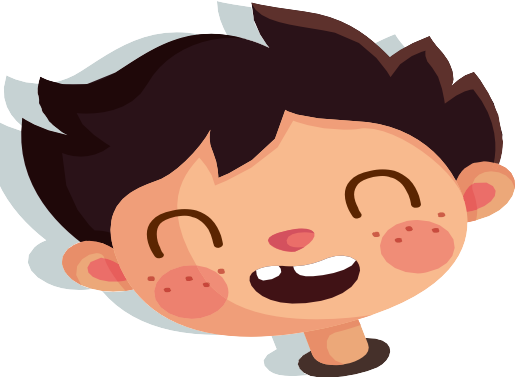

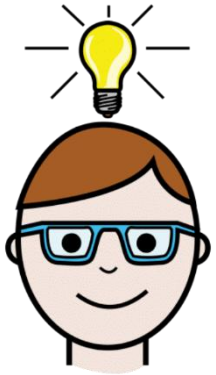

NA OBRÁZKU NAJDI TENTO TVAR

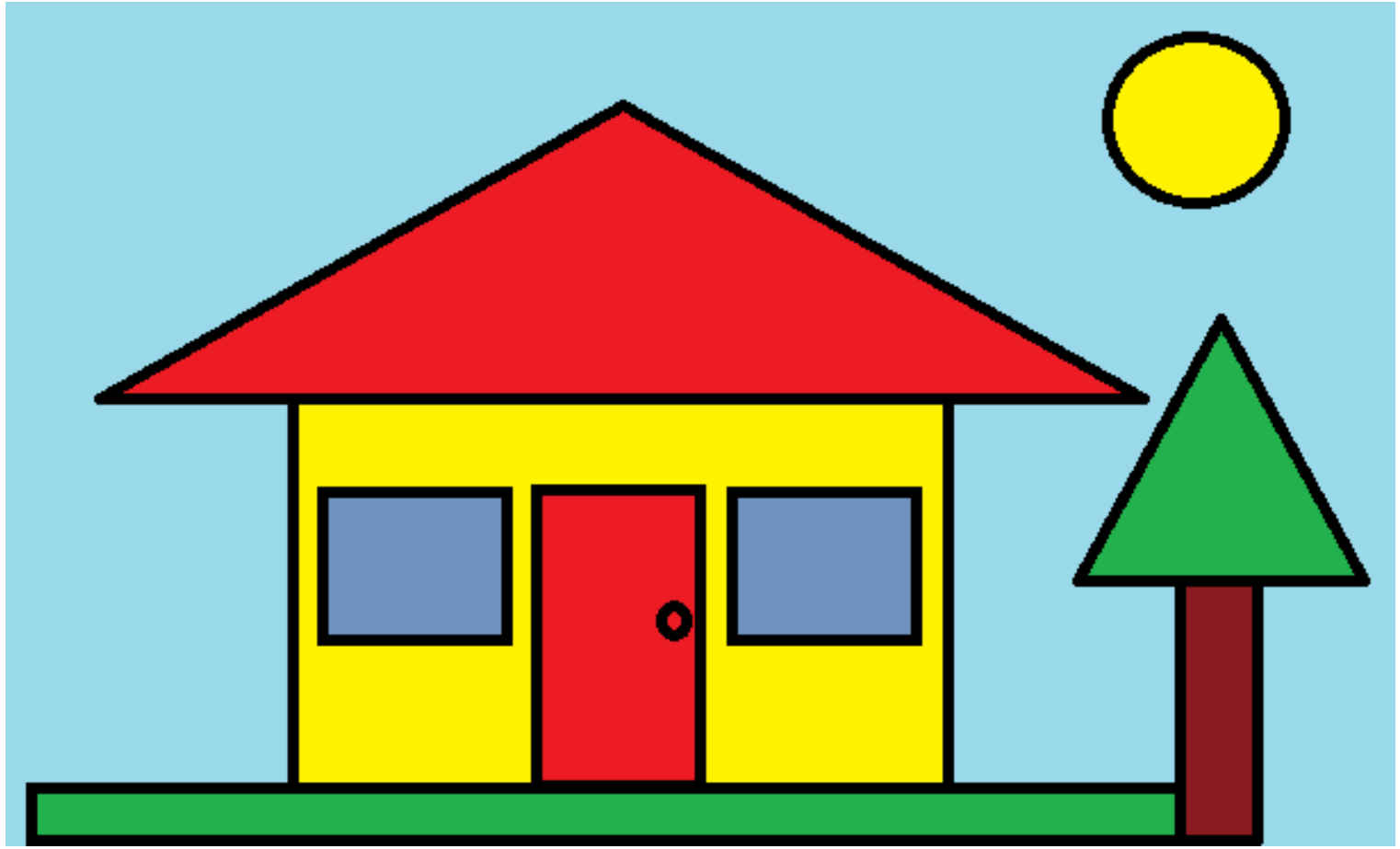

Autor pictogramas: *Sergio Palao* ***Procedencia:*** *ARASAAC (http://arasaac.org)* ***Licencia:*** *CC (BY-NC-SA)*
Autor: *Ignacio Cornejo*

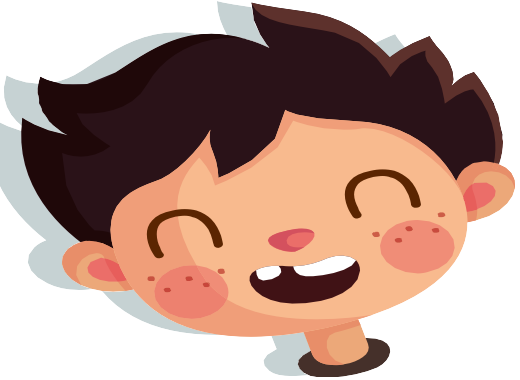

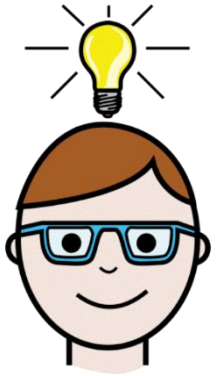

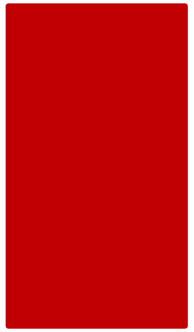

NA OBRÁZKU NAJDI TENTO TVAR

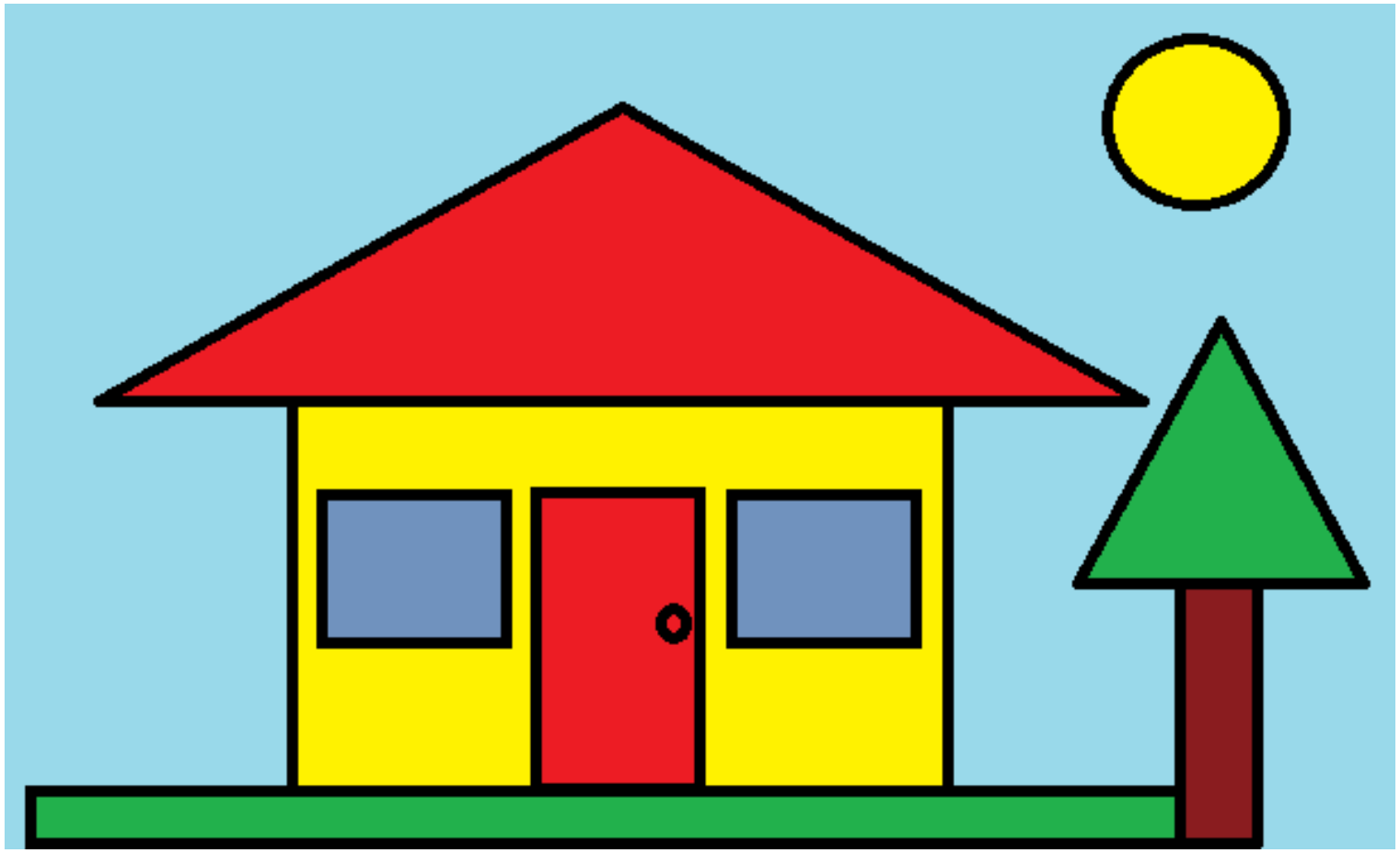

Autor pictogramas: *Sergio Palao* ***Procedencia:*** *ARASAAC (http://arasaac.org)* ***Licencia:*** *CC (BY-NC-SA)*
Autor: *Ignacio Cornejo*

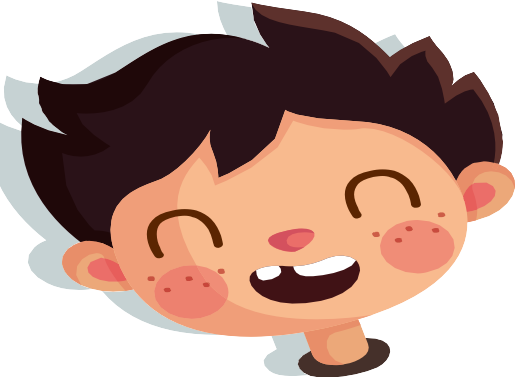

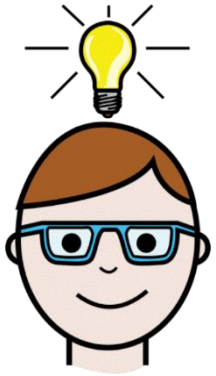

NA OBRÁZKU NAJDI TENTO TVAR

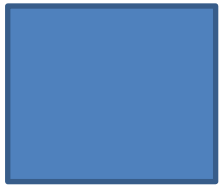

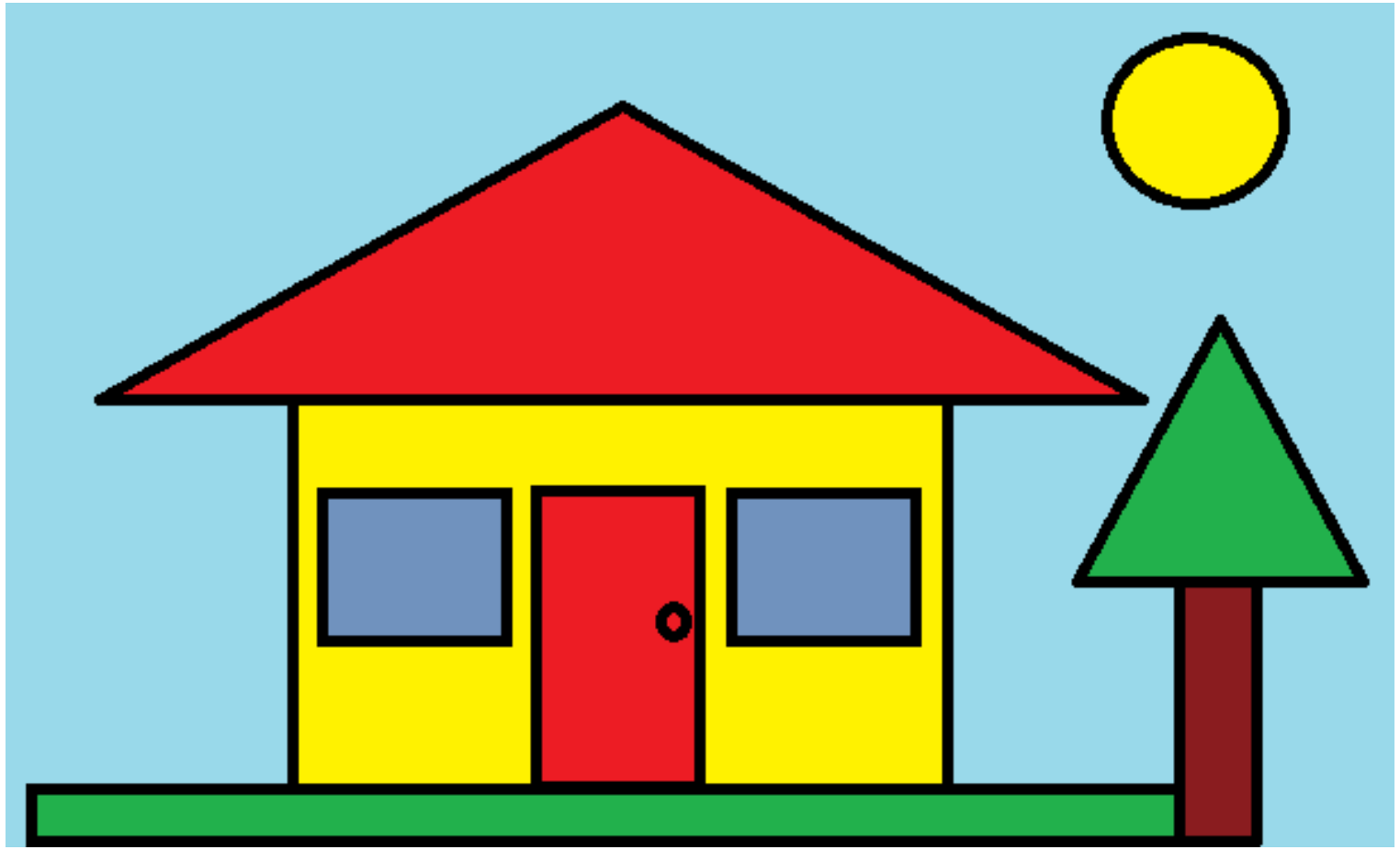

Autor pictogramas: *Sergio Palao* ***Procedencia:*** *ARASAAC (http://arasaac.org)* ***Licencia:*** *CC (BY-NC-SA)*
Autor: *Ignacio Cornejo*

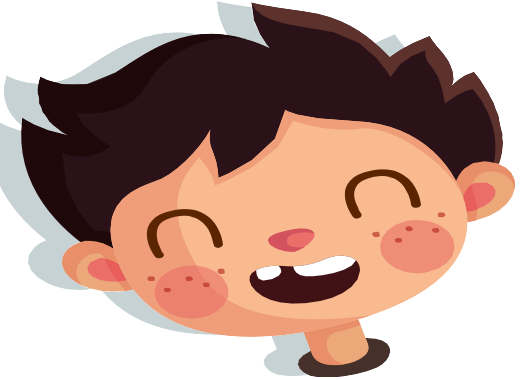

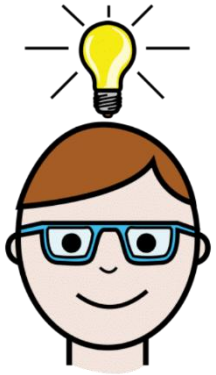

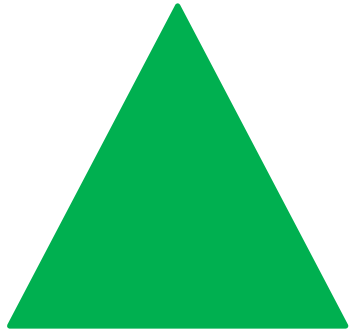

NA OBRÁZKU NAJDI TENTO TVAR

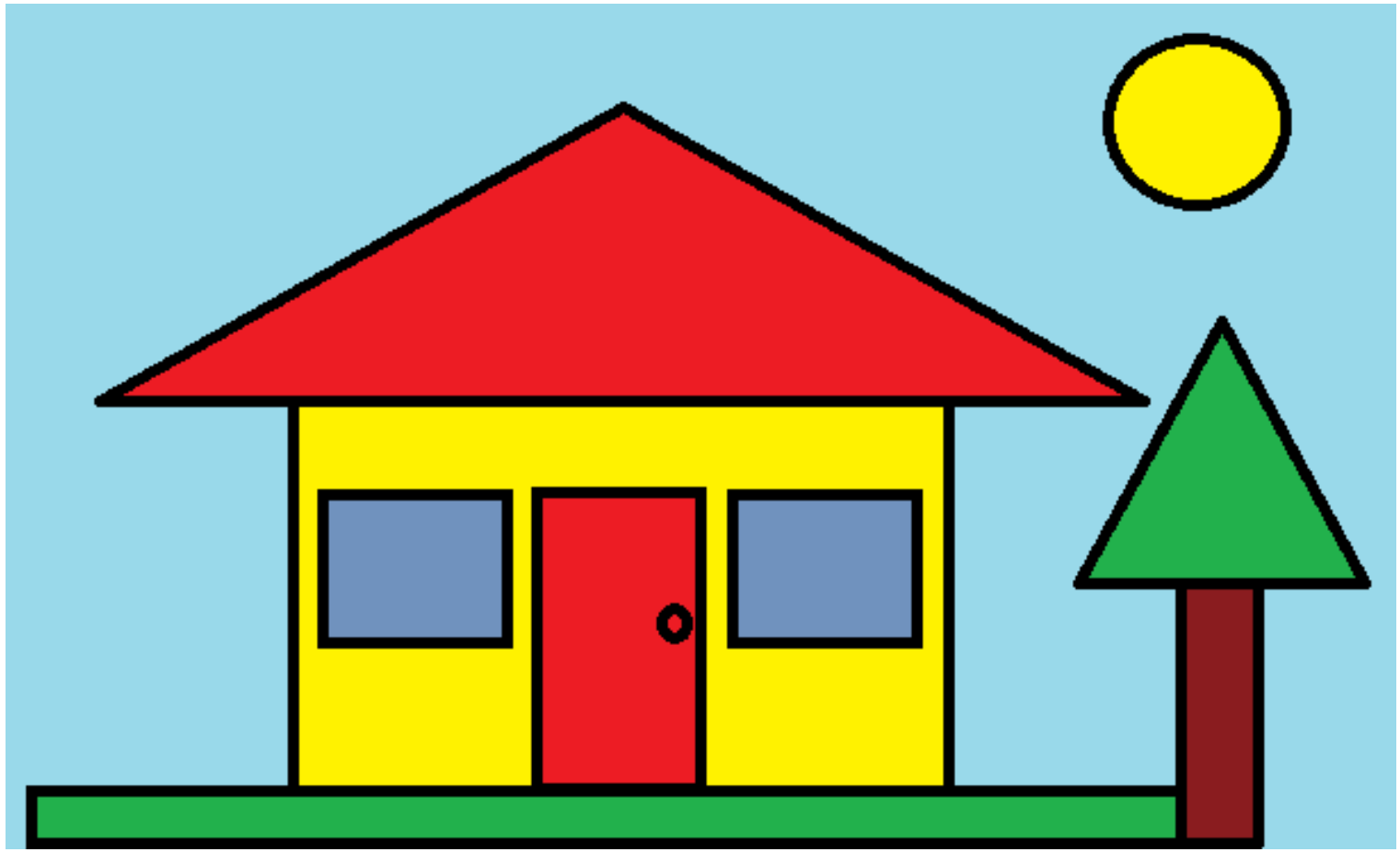

Autor pictogramas: *Sergio Palao* ***Procedencia:*** *ARASAAC (http://arasaac.org)* ***Licencia:*** *CC (BY-NC-SA)*
Autor: *Ignacio Cornejo*

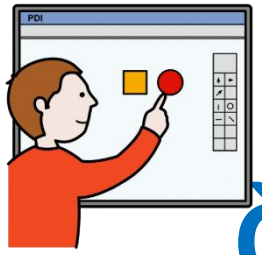

ČTVEREC

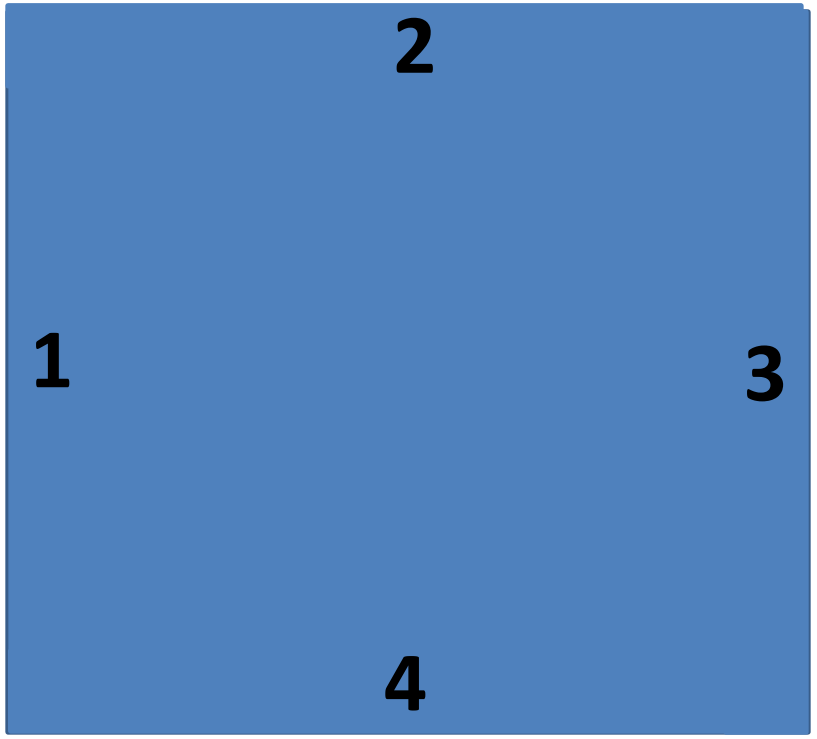

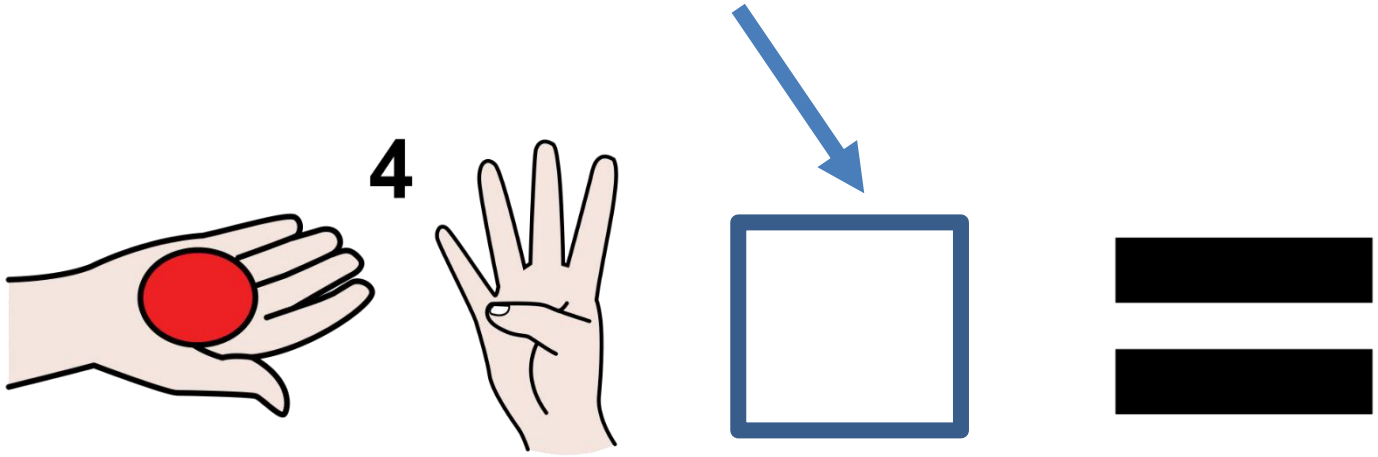

MÁ ČTYŘI STRANY STEJNĚ DLOUHÉ

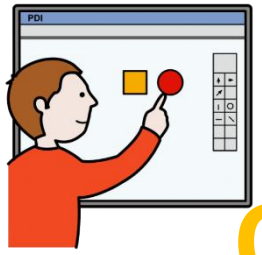

Autor pictogramas: *Sergio Palao* ***Procedencia:*** *ARASAAC (http://arasaac.org)* ***Licencia:*** *CC (BY-NC-SA)*
Autor: *Ignacio Cornejo*

OBDÉLNÍK

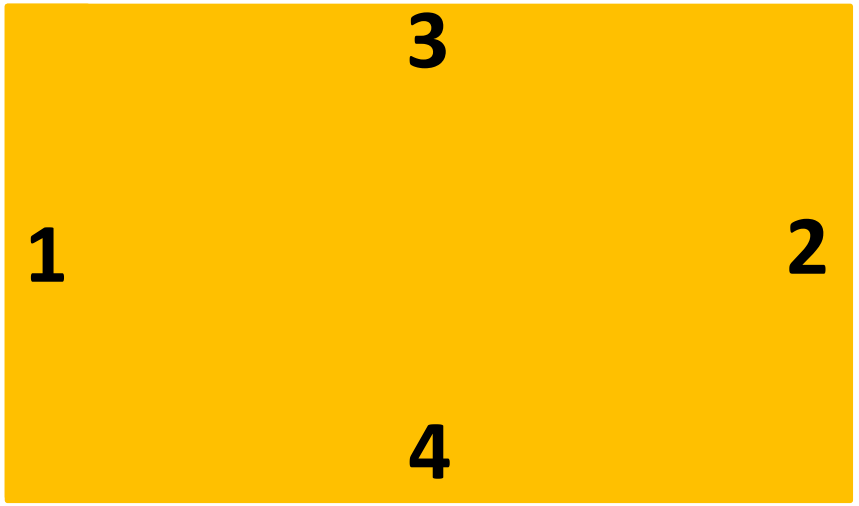

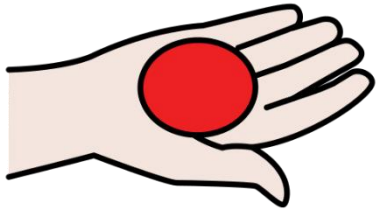

MÁ

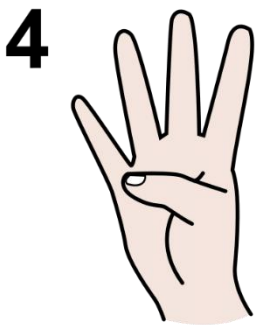

ČTYŘI

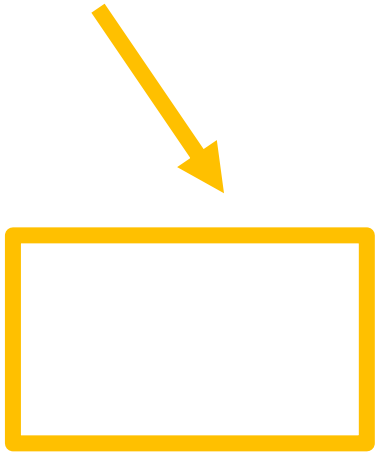

STRANY

Autor pictogramas: *Sergio Palao* ***Procedencia:*** *ARASAAC (http://arasaac.org)* ***Licencia:*** *CC (BY-NC-SA)*
Autor: *Ignacio Cornejo*

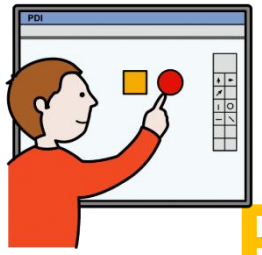

RECTÁNGULO

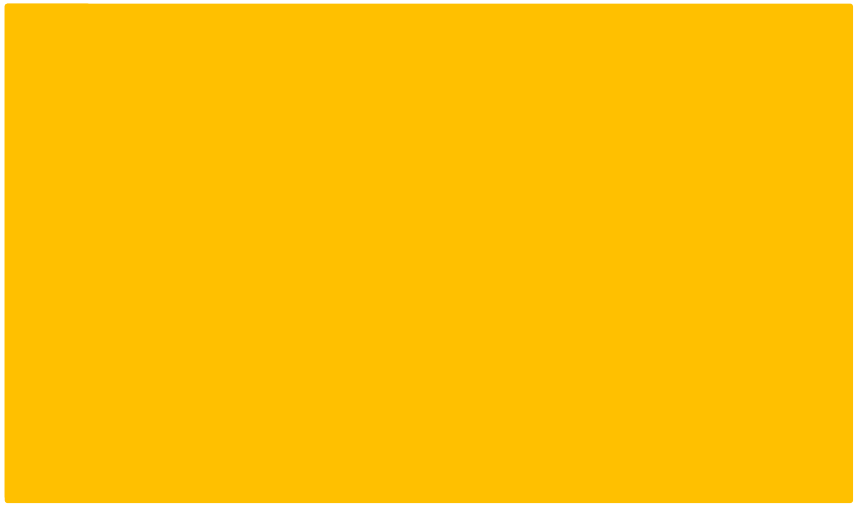

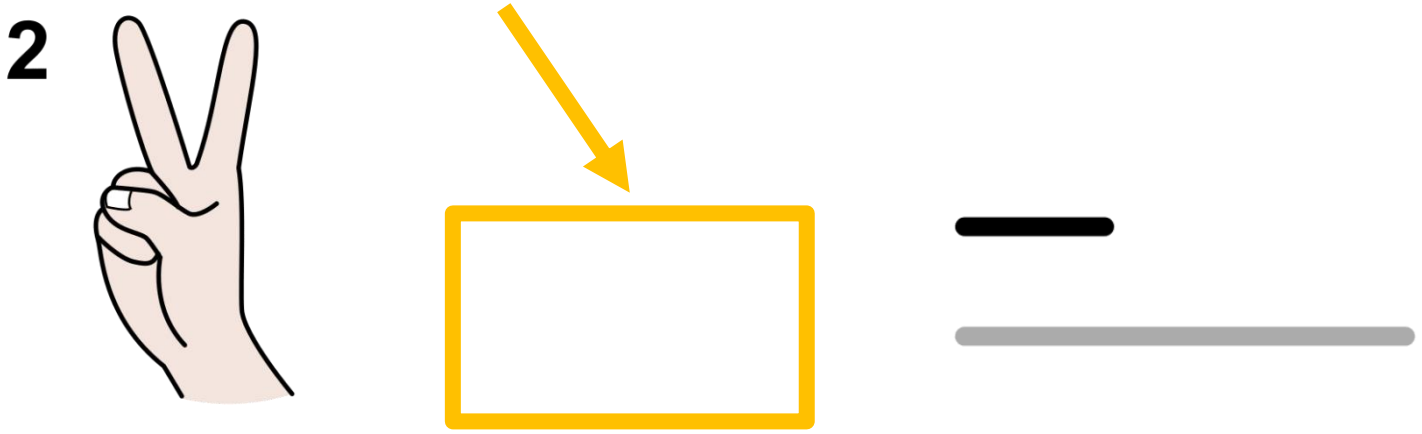

DVĚ STRANY KRÁTKÉ

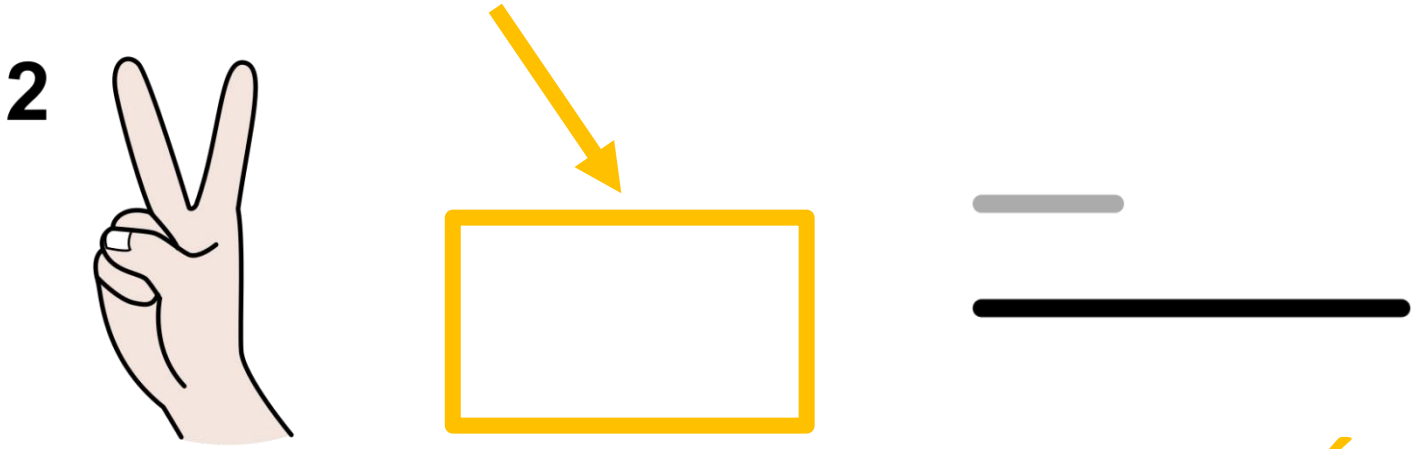

DVĚ STRANY DLOUHÉ

Autor pictogramas: *Sergio Palao* ***Procedencia:*** *ARASAAC (http://arasaac.org)* ***Licencia:*** *CC (BY-NC-SA)*
Autor: *Ignacio Cornejo*

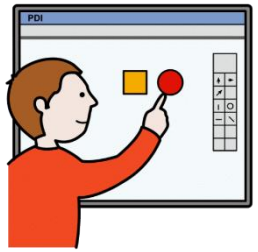

TROJÚHELNÍK

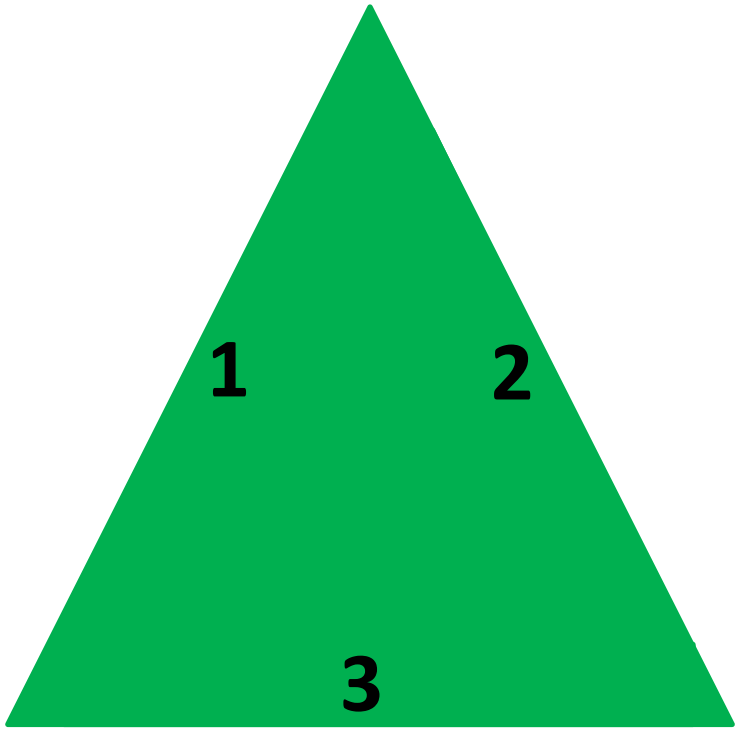

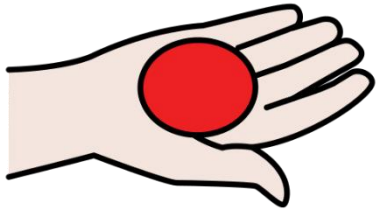

MÁ

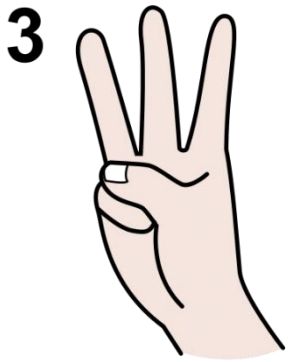

TŘI

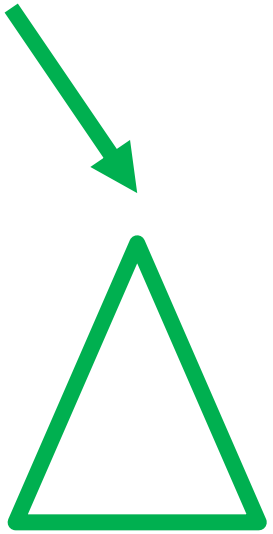

STRANY

Autor pictogramas: *Sergio Palao* ***Procedencia:*** *ARASAAC (http://arasaac.org)* ***Licencia:*** *CC (BY-NC-SA)*
Autor: *Ignacio Cornejo*

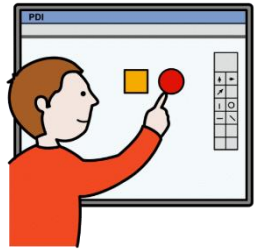

KRUH

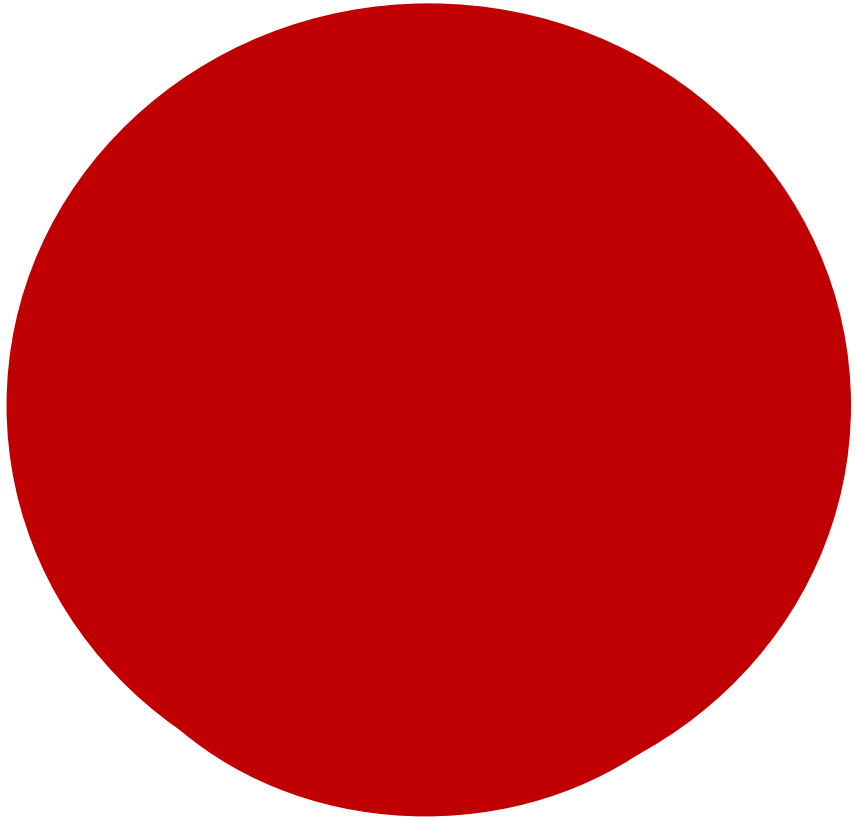

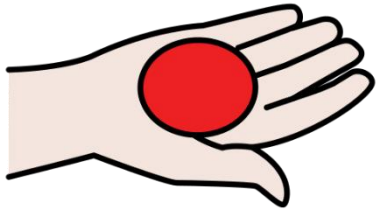

MÁ

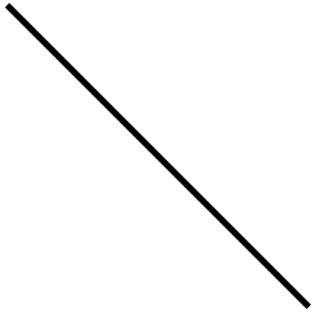

ČÁRY

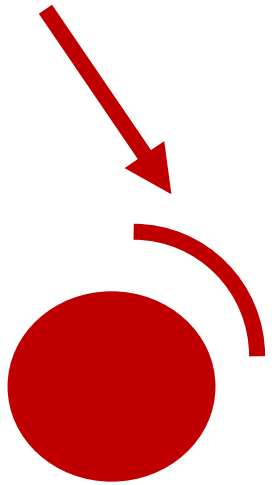

KŘIVÉ

Autor pictogramas: *Sergio Palao* ***Procedencia:*** *ARASAAC (http://arasaac.org)* ***Licencia:*** *CC (BY-NC-SA)*
Autor: *Ignacio Cornejo*

POJĎME TO PROCVIČIT!

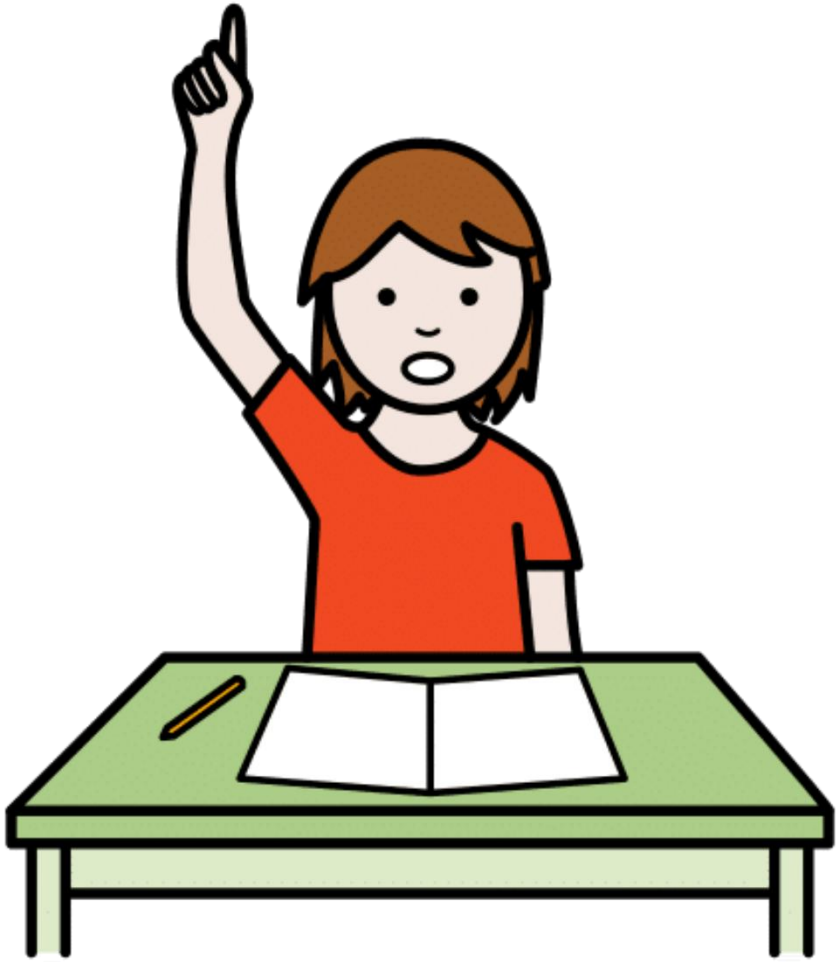

Autor pictogramas: *Sergio Palao* ***Procedencia:*** *ARASAAC (http://arasaac.org)* ***Licencia:*** *CC (BY-NC-SA)*
Autor: *Ignacio Cornejo*

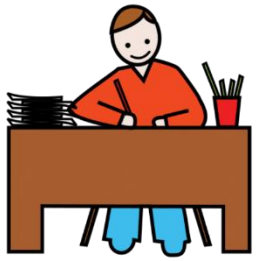

PŘIŘAĎ K PŘEDMĚTU SPRÁVNÝ TVAR

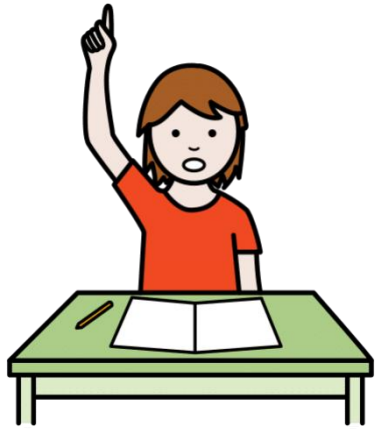

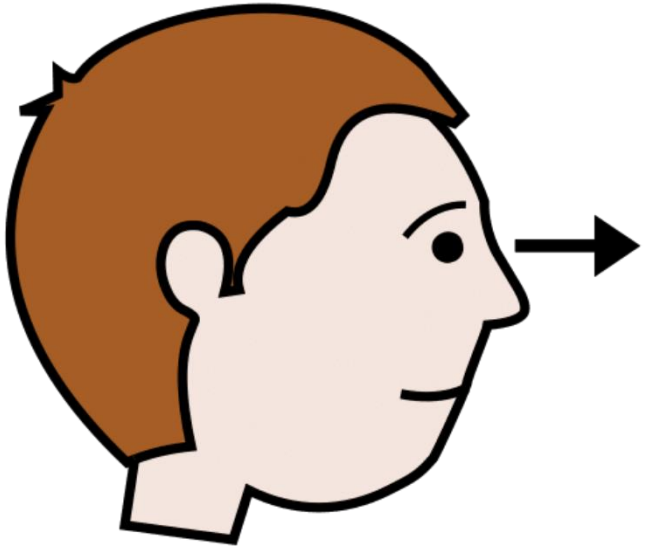

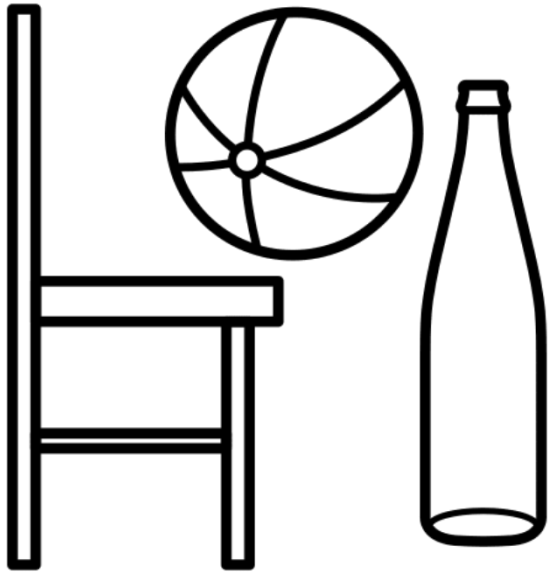

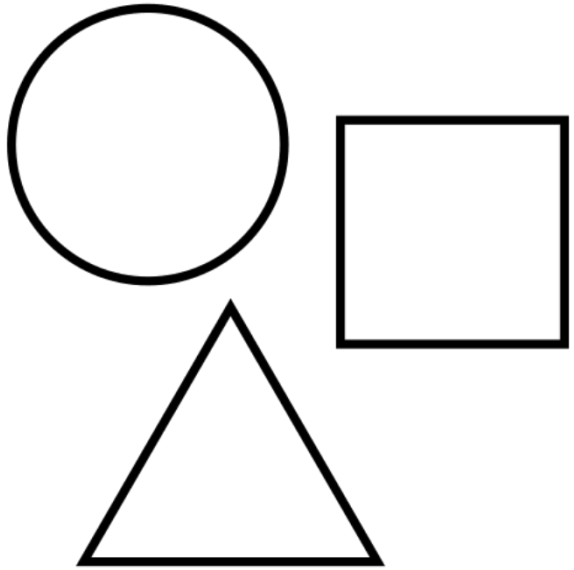

Autor pictogramas: Sergio Palao Procedencia: ARASAAC (http://arasaac.org) Licencia: CC (BY-NC-SA) Autor: Ignacio Cornejo

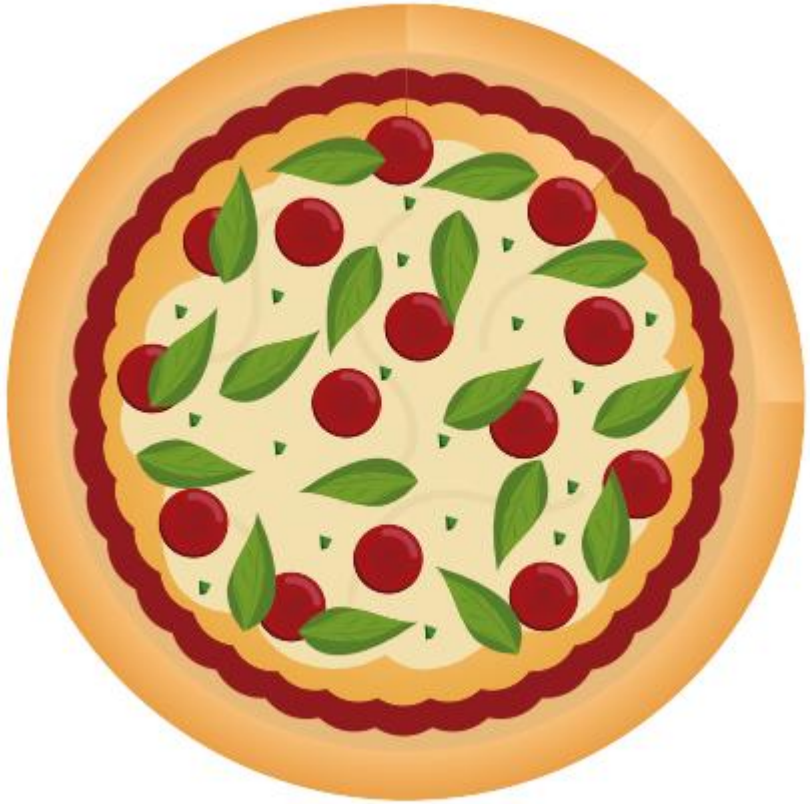

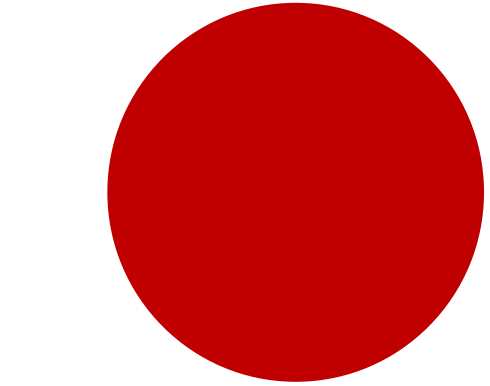

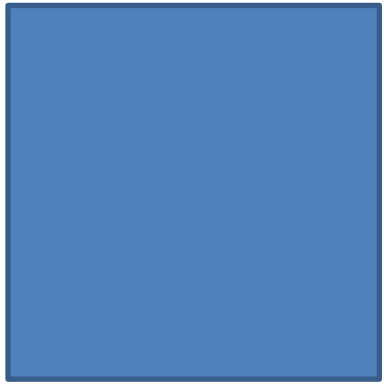

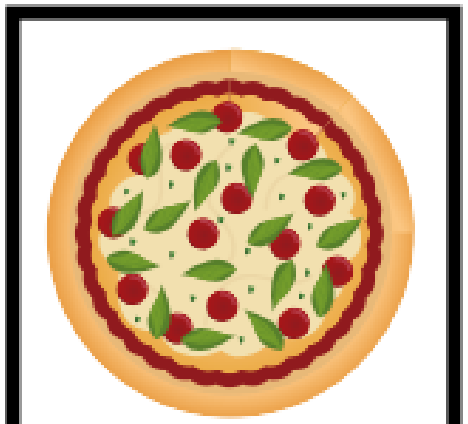

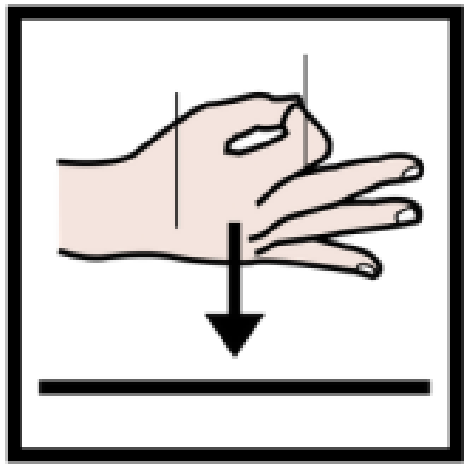

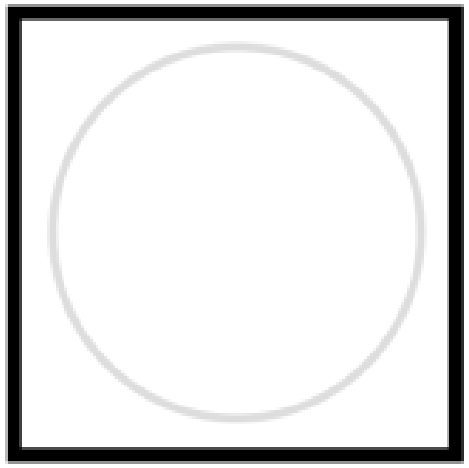

Autor pictogramas: *Sergio Palao* ***Procedencia:*** *ARASAAC (http://arasaac.org)* ***Licencia:*** *CC (BY-NC-SA)*
Autor: *Ignacio Cornejo*

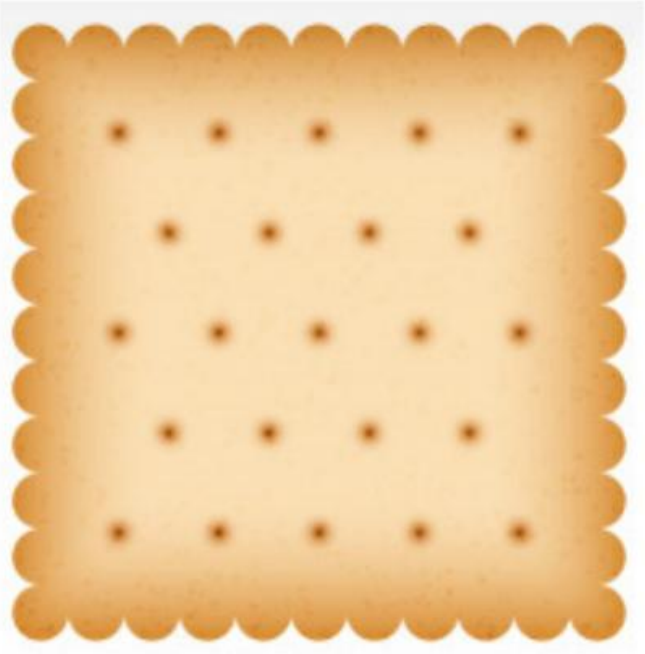

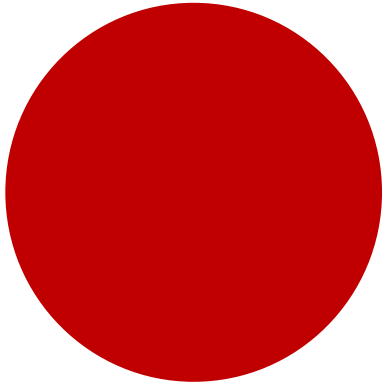

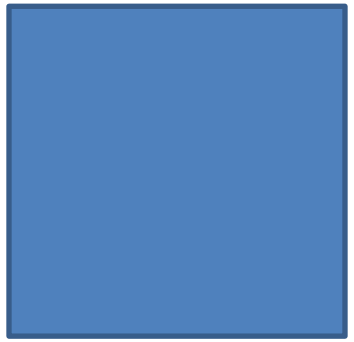

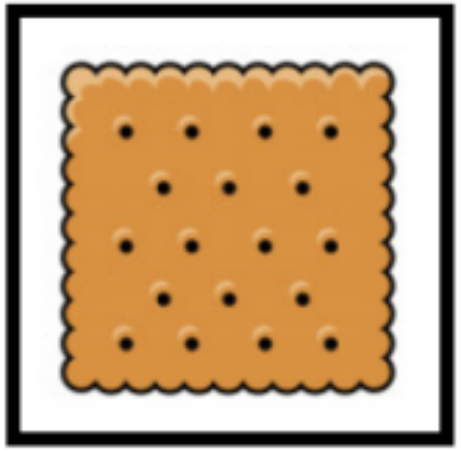

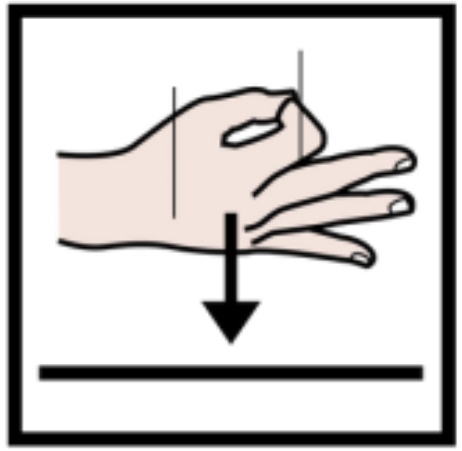

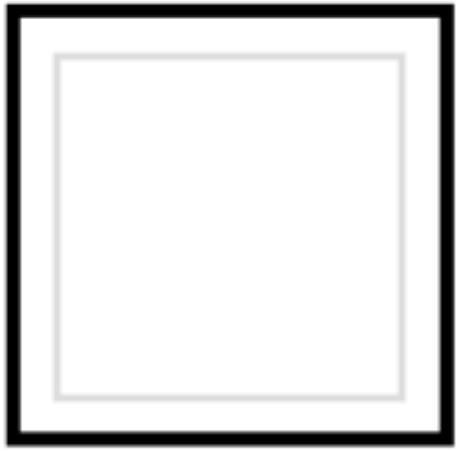

Autor pictogramas: *Sergio Palao* ***Procedencia:*** *ARASAAC (http://arasaac.org)* ***Licencia:*** *CC (BY-NC-SA)*
Autor: *Ignacio Cornejo*

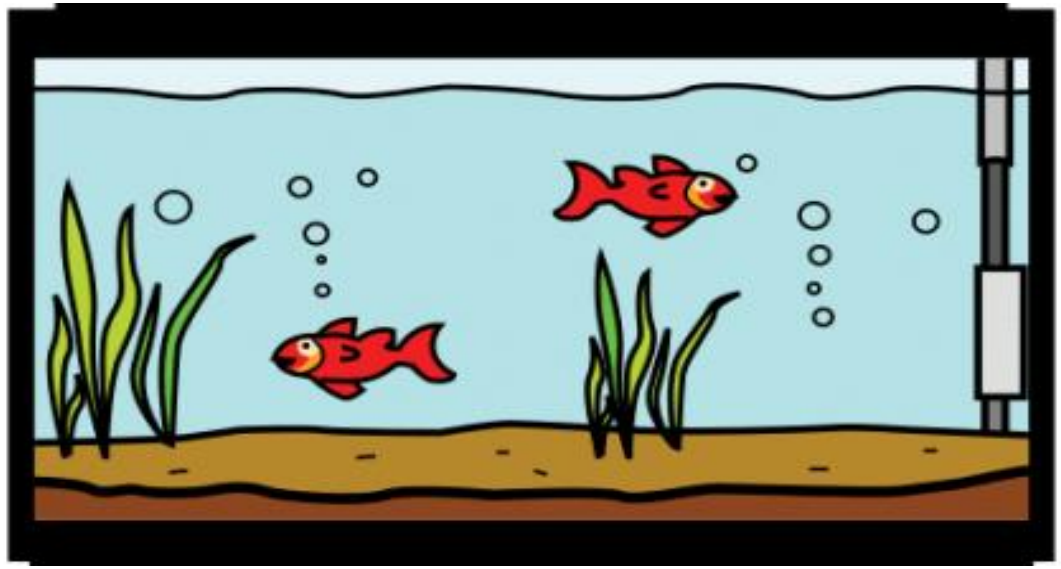

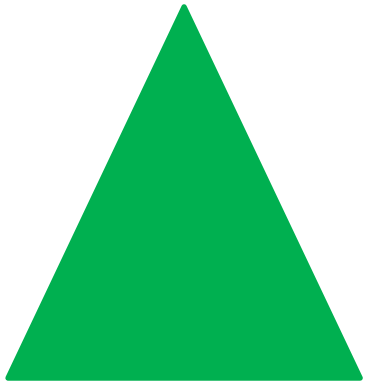

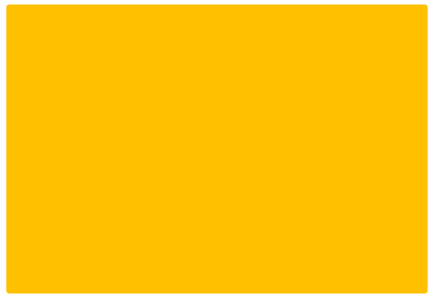

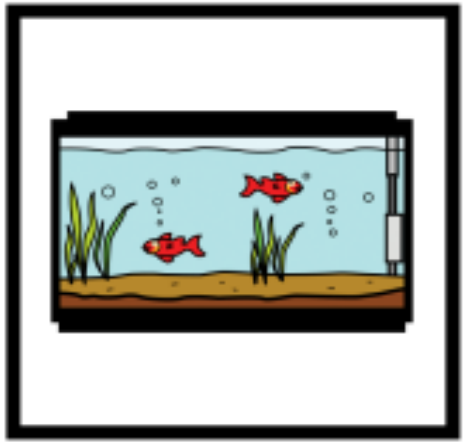

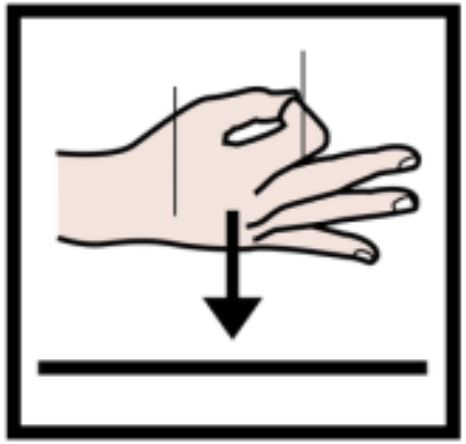

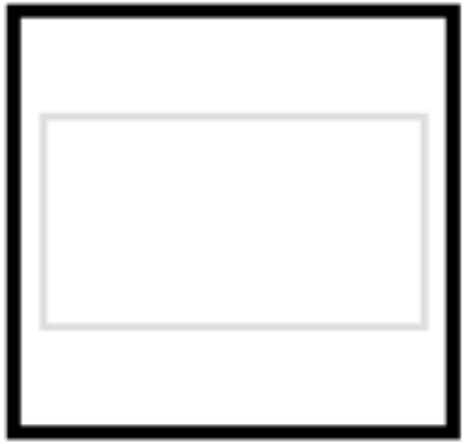

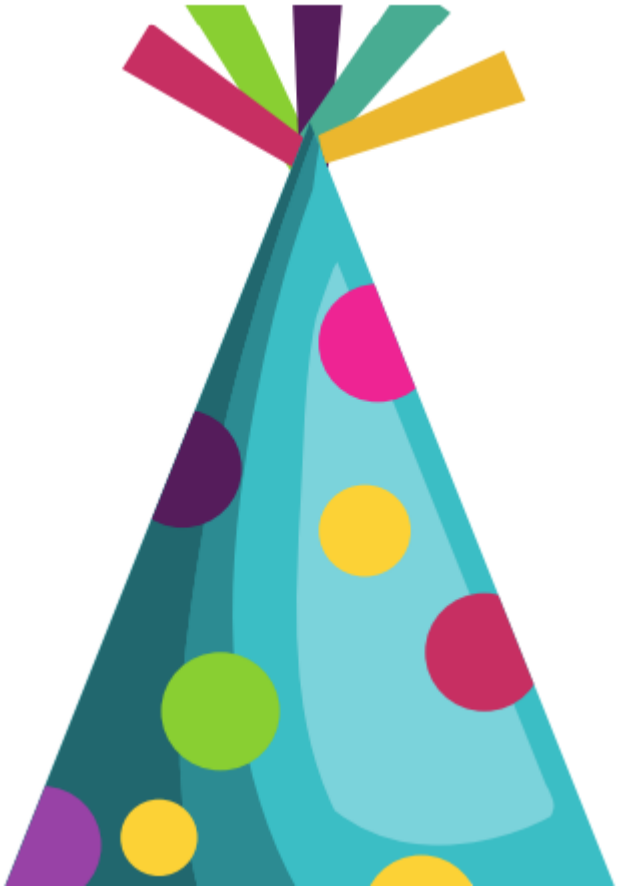

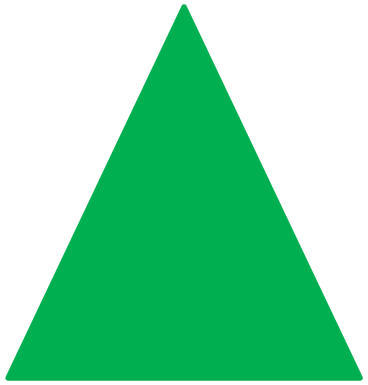

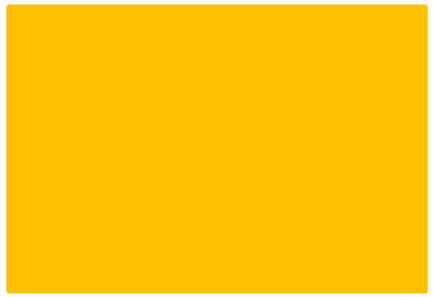

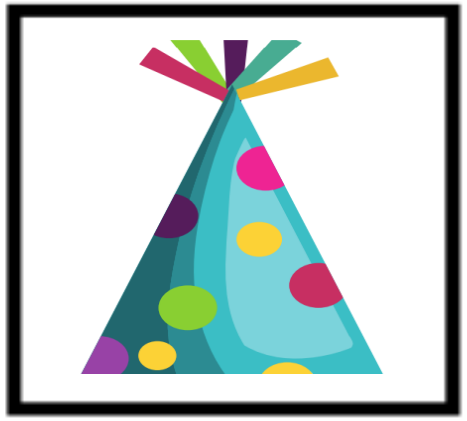

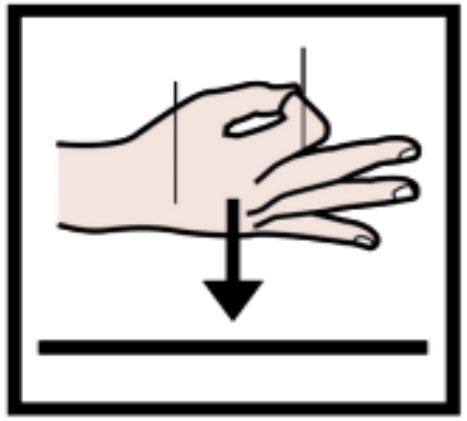

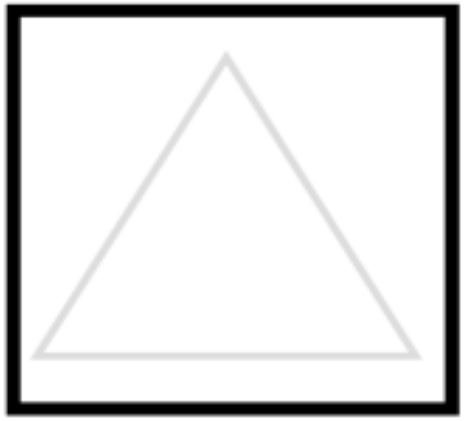

Autor pictogramas: *Sergio Palao* ***Procedencia:*** *ARASAAC (http://arasaac.org)* ***Licencia:*** *CC (BY-NC-SA)*
Autor: *Ignacio Cornejo*

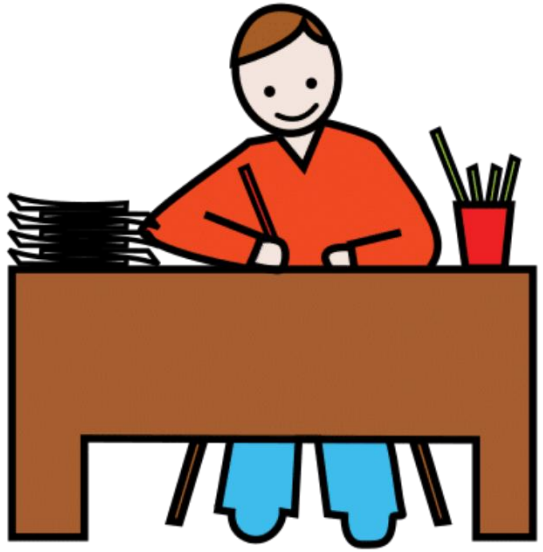

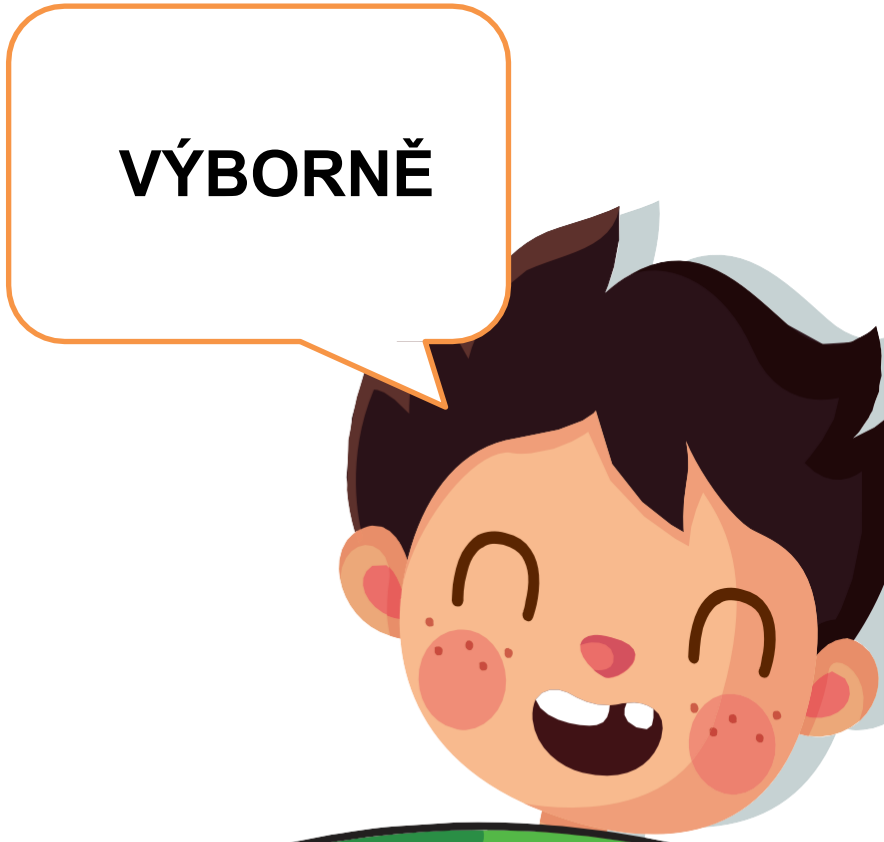

Autor pictogramas: *Sergio Palao* ***Procedencia:*** *ARASAAC (http://arasaac.org)* ***Licencia:*** *CC (BY-NC-SA)*
Autor: *Ignacio Cornejo*

VÝBORNĚ