@teacherinapuros

MI LIBRO DE APRENDIZAJE SOBRE LA EDAD ANTIGUA

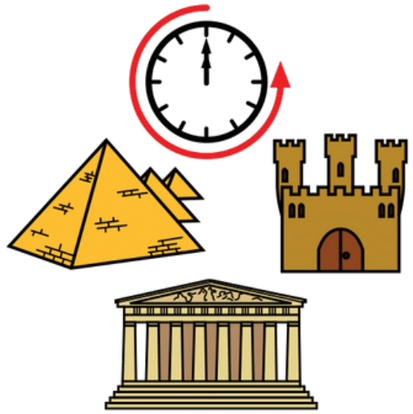

NOMBRE

Autora: @teacherinapuros Autor pictogramas: Sergio Palao. Origen: ARASAAC (http://www.arasaac.org). Licencia: CC (BY-NC-SA). Propiedad: Gobierno de Aragón (España)

casa
amor
mano

Repasa las palabras

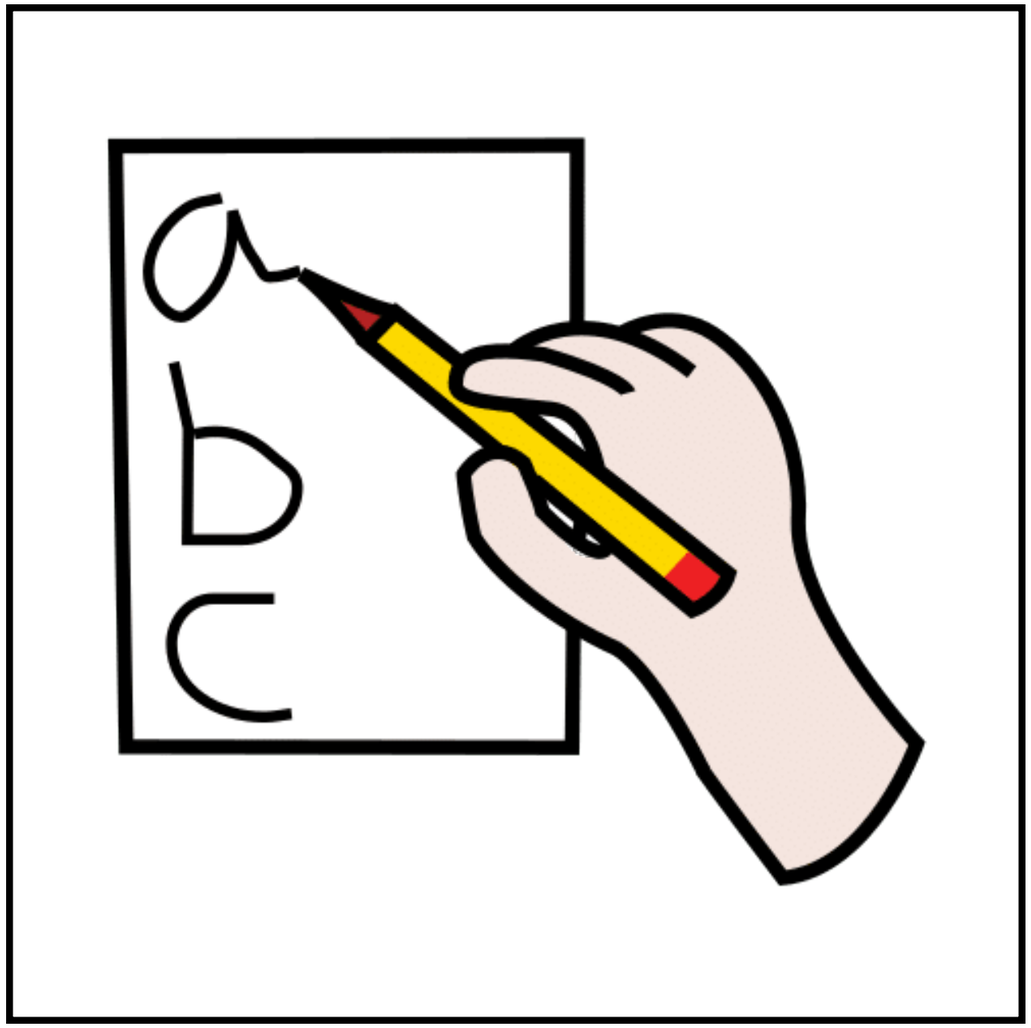

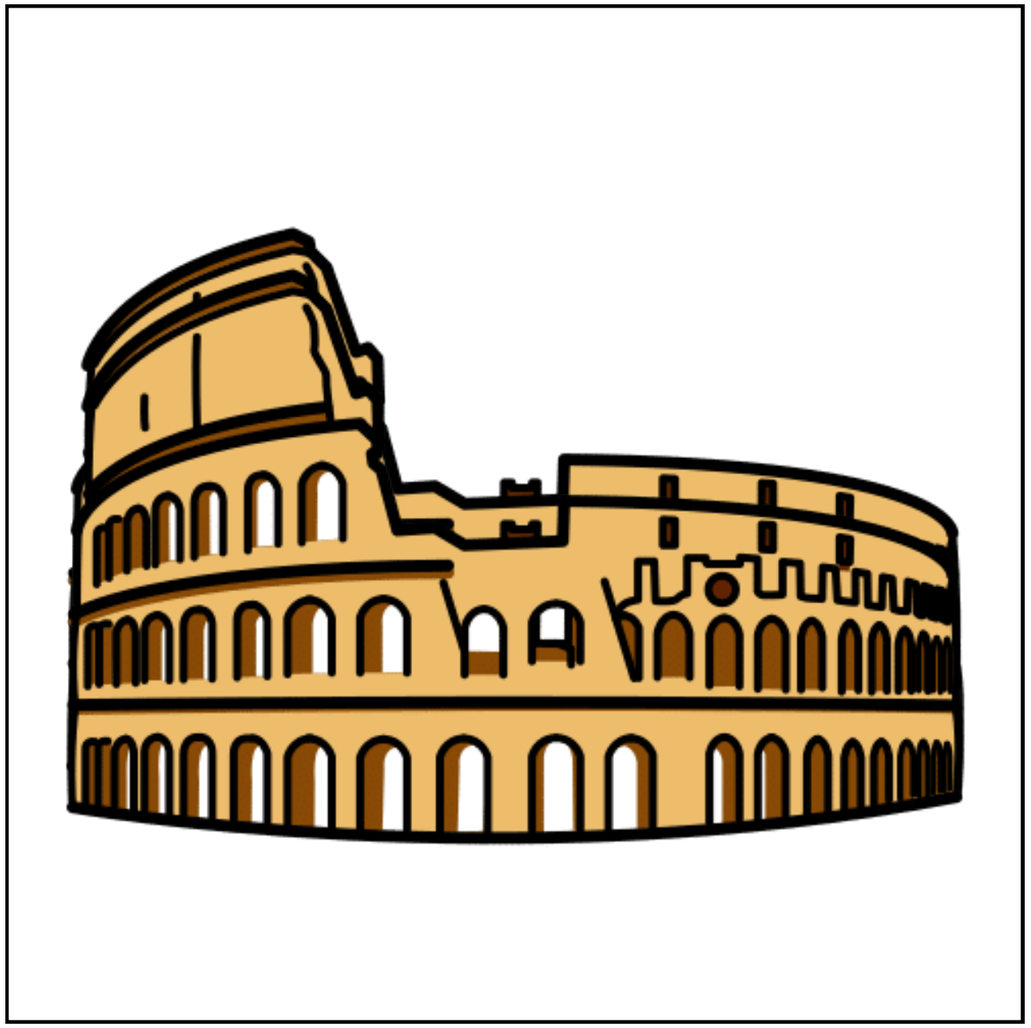

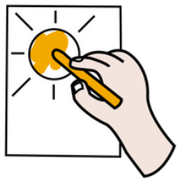

ESCRITURA

COLISEO

Autora: @teacherinapuros Autor pictogramas: Sergio Palao. Origen: ARASAAC (http://www.arasaac.org). Licencia: CC (BY-NC-SA). Propiedad: Gobierno de Aragón (España)

Colorea la pirámide

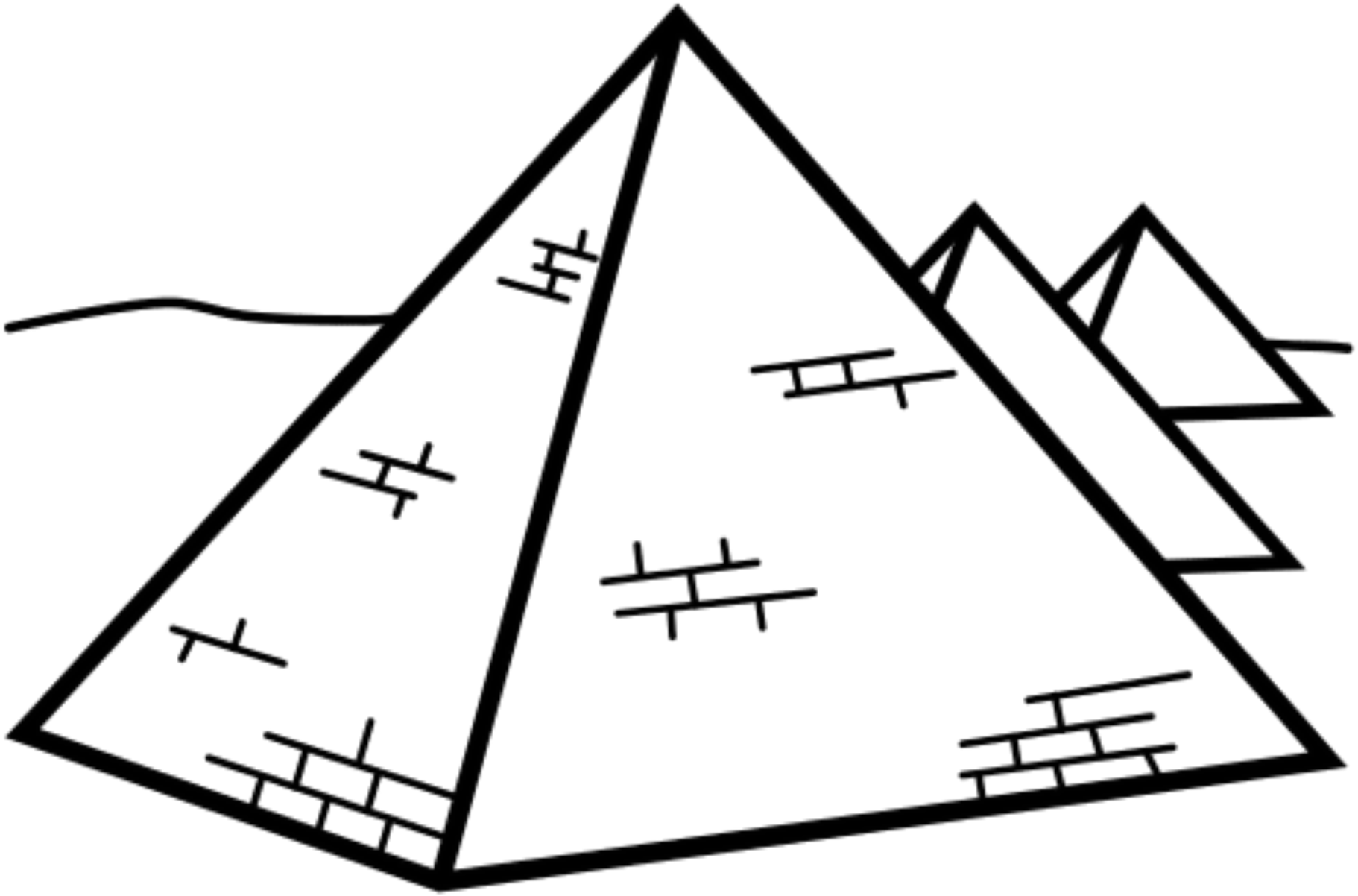

Autora: @teacherinapuros Autor pictogramas: Sergio Palao. Origen: ARASAAC (http://www.arasaac.org). Licencia: CC (BY-NC-SA). Propiedad: Gobierno de Aragón (España)

8+2 Realiza las siguientes sumas

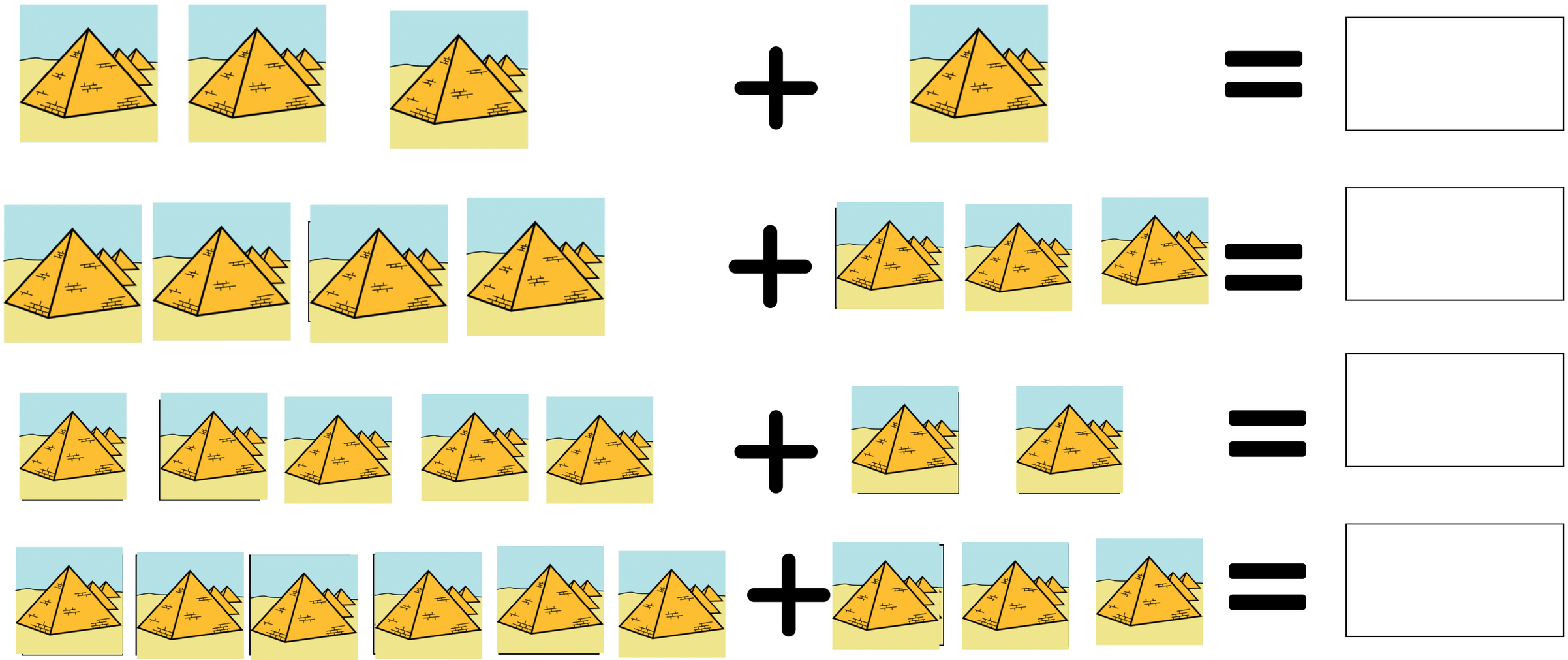

Autora: @teacherinapuros Autor pictogramas: Sergio Palao. Origen: ARASAAC (http://www.arasaac.org). Licencia: CC (BY-NC-SA). Propiedad: Gobierno de Aragón (España)

casa
amor
mano

Repasa las palabras

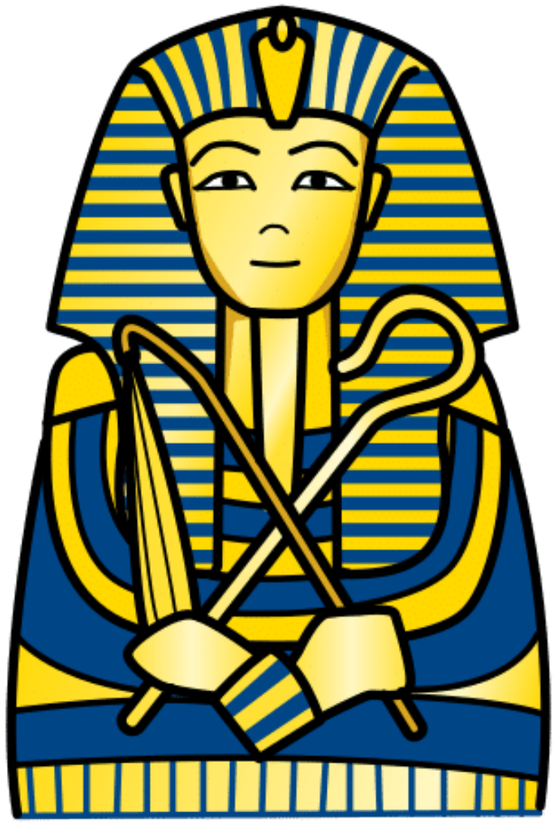

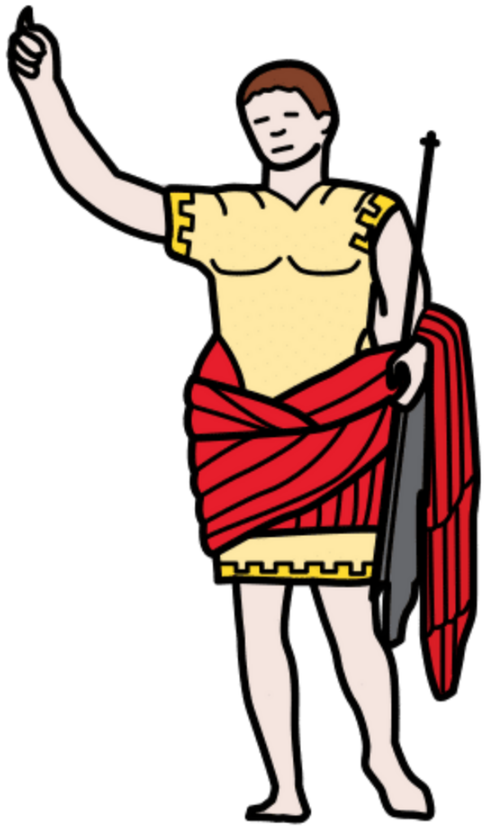

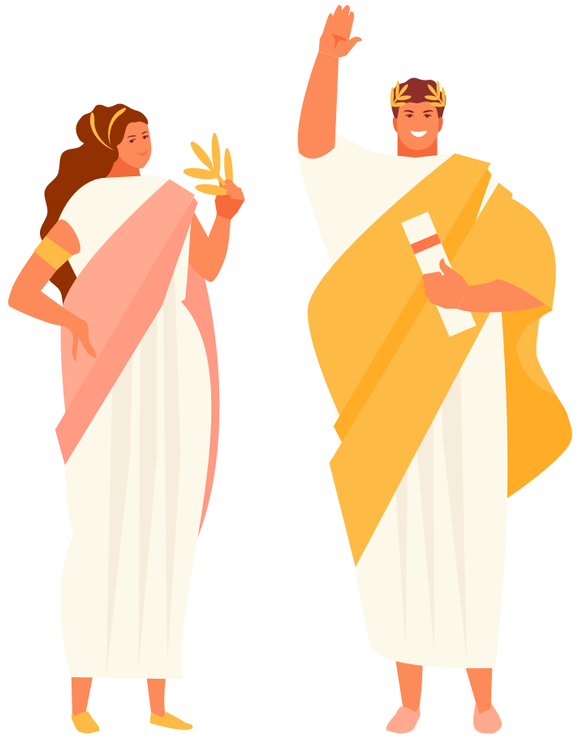

EGIPCIO

ROMANO

GRIEGO

Autora: @teacherinapuros Autor pictogramas: Sergio Palao. Origen: ARASAAC (http://www.arasaac.org). Licencia: CC (BY-NC-SA). Propiedad: Gobierno de Aragón (España)

8 – 2 Realiza las siguientes restas

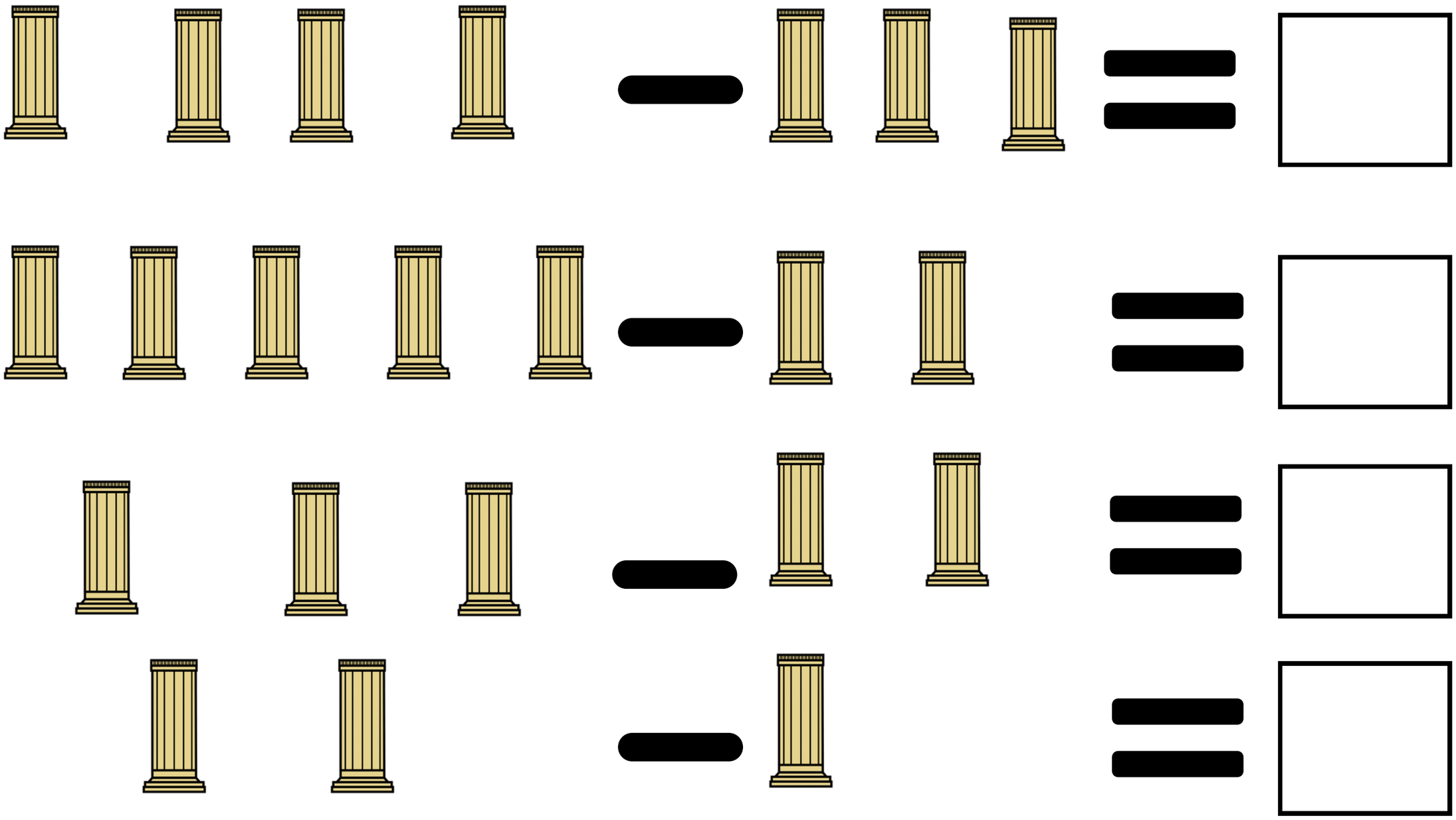

Autora: @teacherinapuros Autor pictogramas: Sergio Palao. Origen: ARASAAC (http://www.arasaac.org). Licencia: CC (BY-NC-SA). Propiedad: Gobierno de Aragón (España)

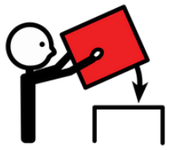

Completa con las vocales que faltan sobre la Antigua Grecia

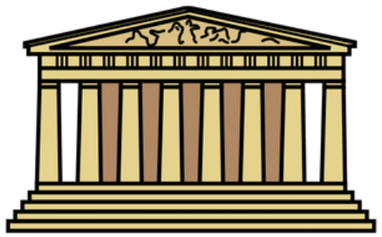

T __ M P L __

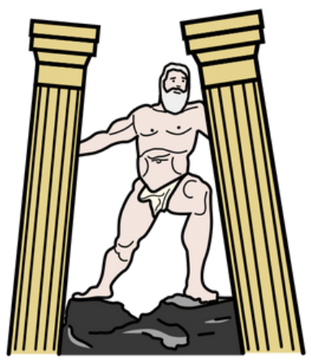

H __ R C __ L __ S

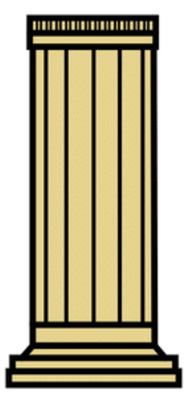

C __ L __ M N __

Autora: @teacherinapuros Autor pictogramas: Sergio Palao. Origen: ARASAAC (http://www.arasaac.org). Licencia: CC (BY-NC-SA). Propiedad: Gobierno de Aragón (España)

Completa con las vocales que faltan sobre el Antiguo Egipto

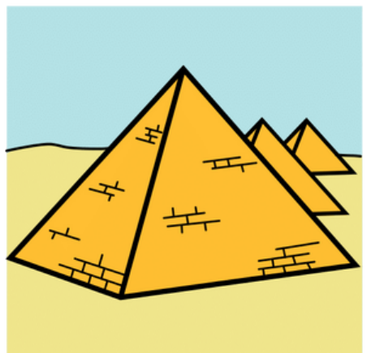

P __ R __ M __ D __

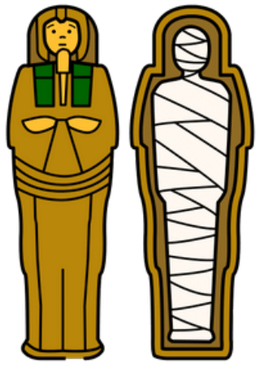

M __ M __ __

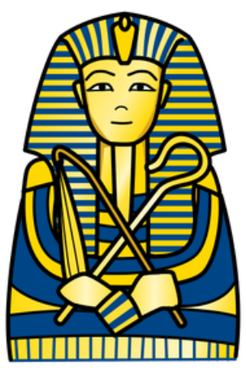

F __ R __ __ N

Autora: @teacherinapuros Autor pictogramas: Sergio Palao. Origen: ARASAAC (http://www.arasaac.org). Licencia: CC (BY-NC-SA). Propiedad: Gobierno de Aragón (España)

Completa con las vocales que faltan sobre el Imperio Romano

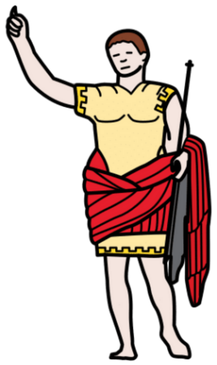

R __ M __ N __

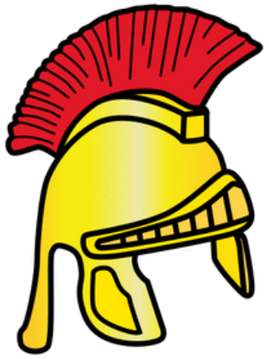

C __ S C ___

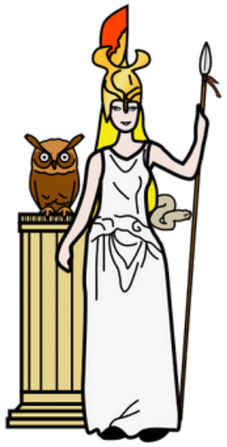

D __ ___ S __

Autora: @teacherinapuros Autor pictogramas: Sergio Palao. Origen: ARASAAC (http://www.arasaac.org). Licencia: CC (BY-NC-SA). Propiedad: Gobierno de Aragón (España)

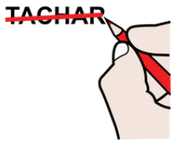

Tacha el elemento diferente de cada serie

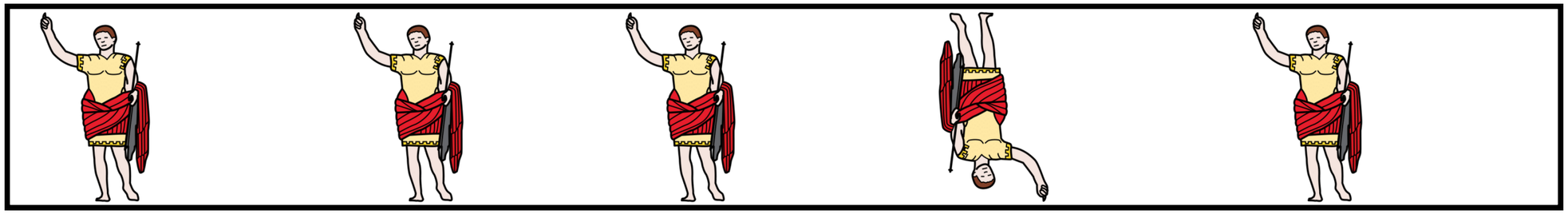

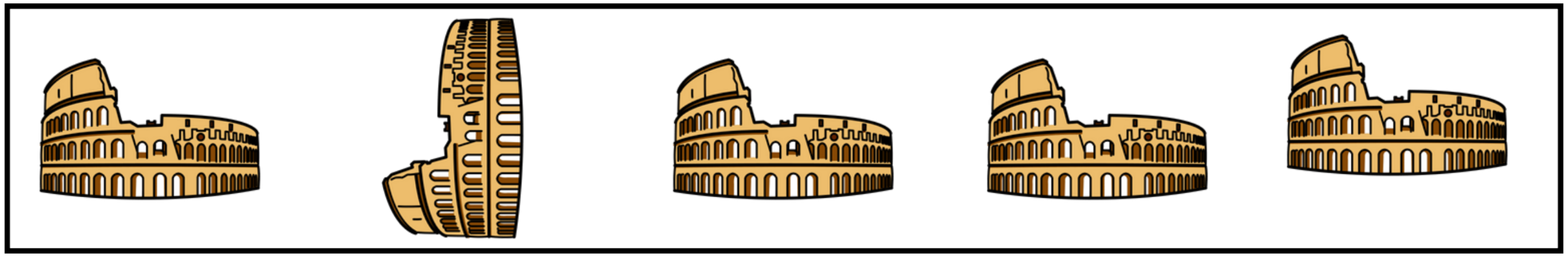

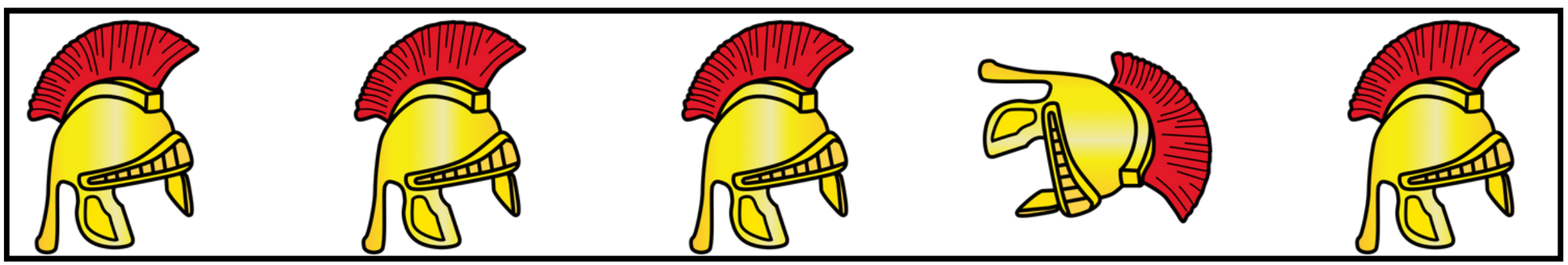

Autora: @teacherinapuros Autor pictogramas: Sergio Palao. Origen: ARASAAC (http://www.arasaac.org). Licencia: CC (BY-NC-SA). Propiedad: Gobierno de Aragón (España)

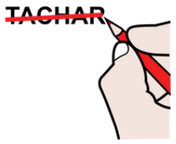

Tacha el elemento diferente de cada serie

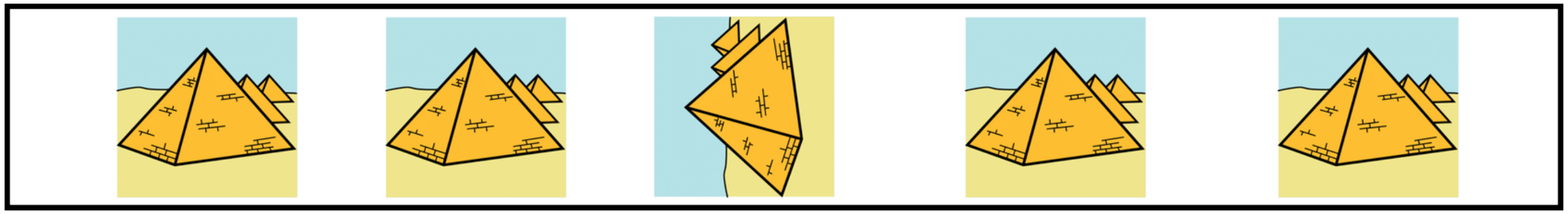

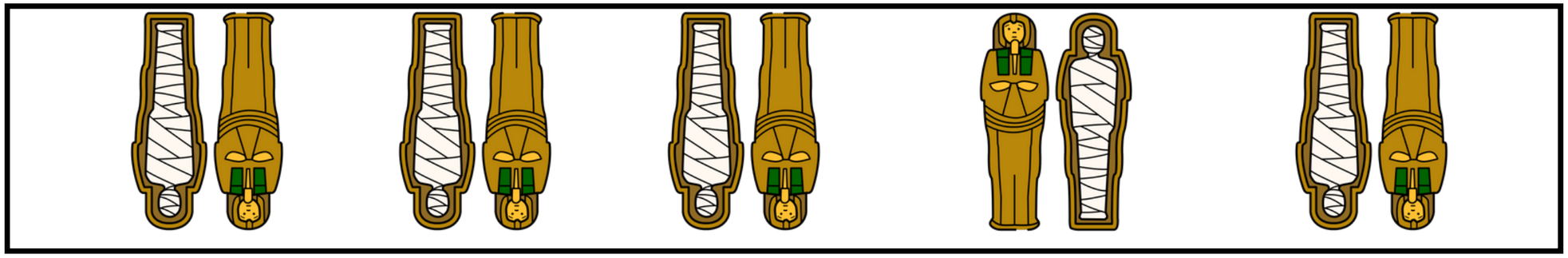

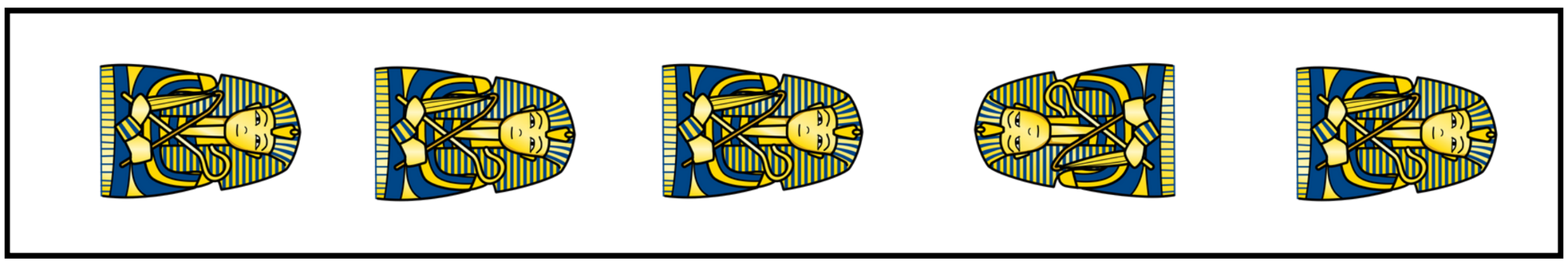

Autora: @teacherinapuros Autor pictogramas: Sergio Palao. Origen: ARASAAC (http://www.arasaac.org). Licencia: CC (BY-NC-SA). Propiedad: Gobierno de Aragón (España)

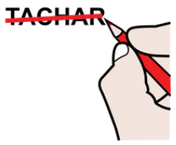

Tacha el elemento diferente de cada serie

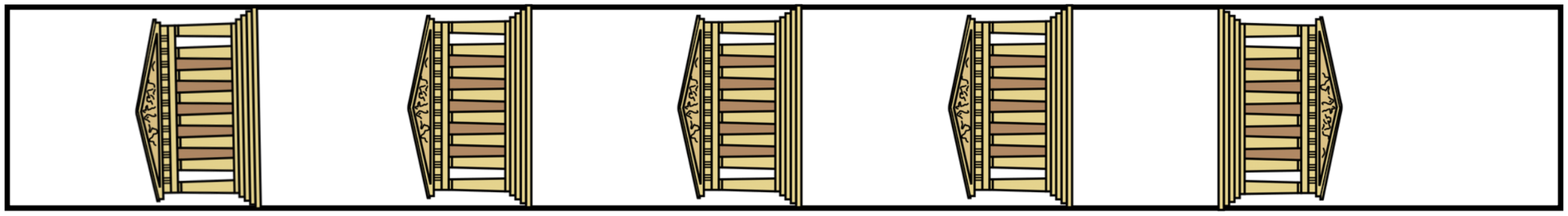

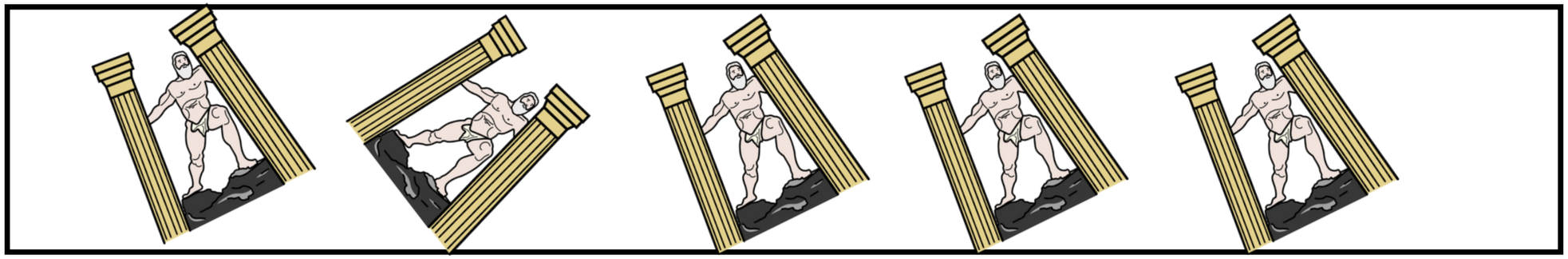

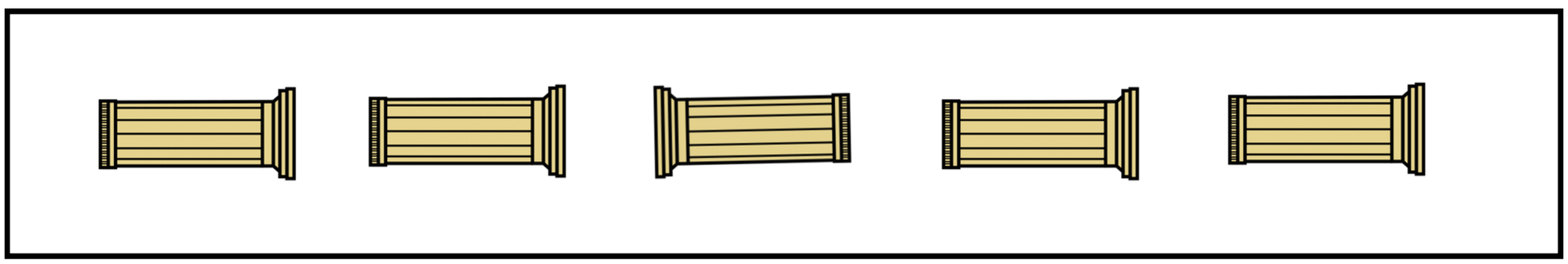

Autora: @teacherinapuros Autor pictogramas: Sergio Palao. Origen: ARASAAC (http://www.arasaac.org). Licencia: CC (BY-NC-SA). Propiedad: Gobierno de Aragón (España)

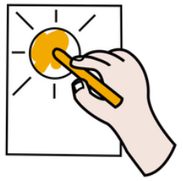

Colorea el Templo

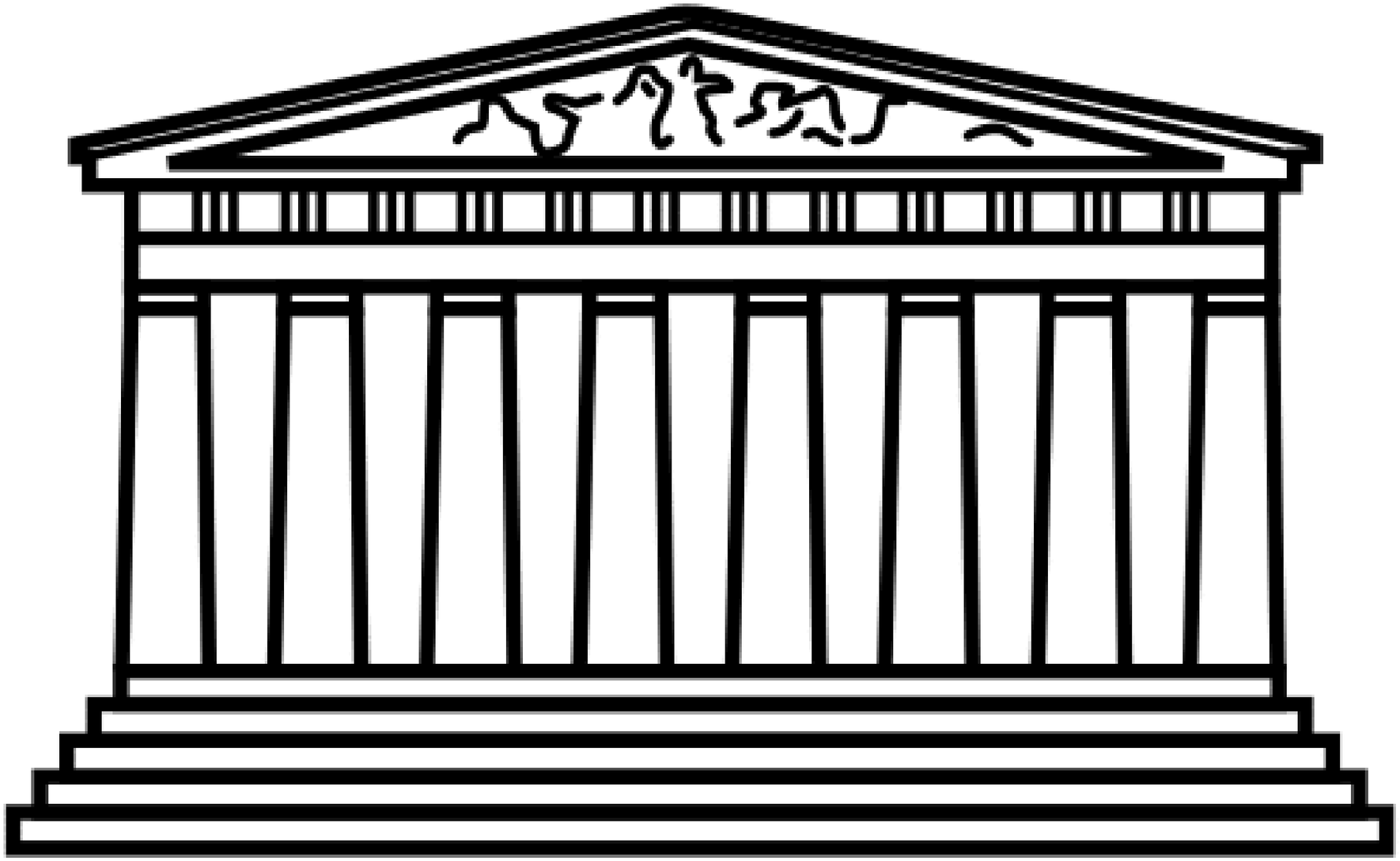

Autora: @teacherinapuros Autor pictogramas: Sergio Palao. Origen: ARASAAC (http://www.arasaac.org). Licencia: CC (BY-NC-SA). Propiedad: Gobierno de Aragón (España)

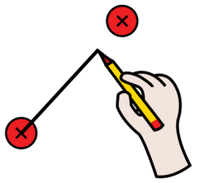

Une los iguales

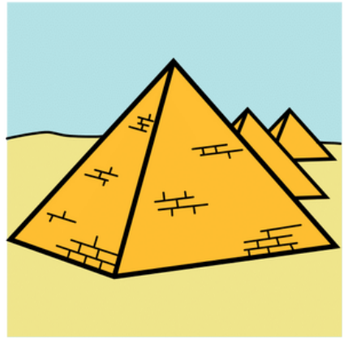

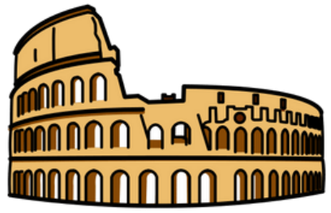

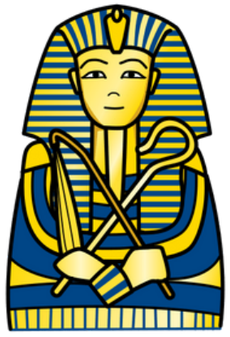

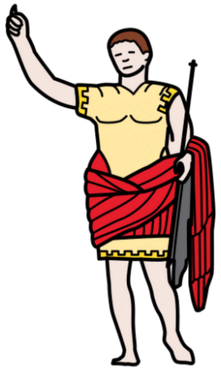

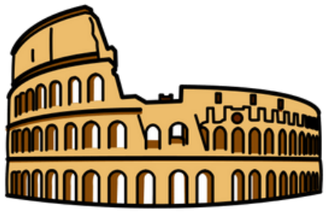

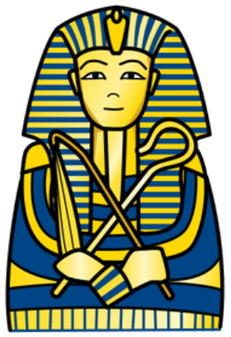

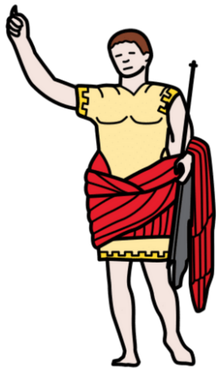

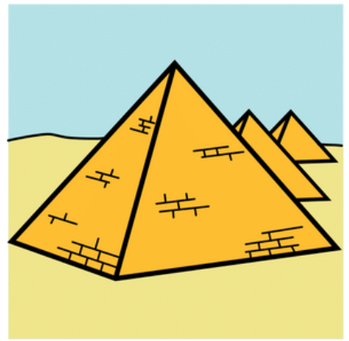

Autora: @teacherinapuros Autor pictogramas: Sergio Palao. Origen: ARASAAC (http://www.arasaac.org). Licencia: CC (BY-NC-SA). Propiedad: Gobierno de Aragón (España)

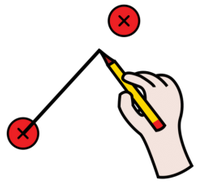

Une los iguales

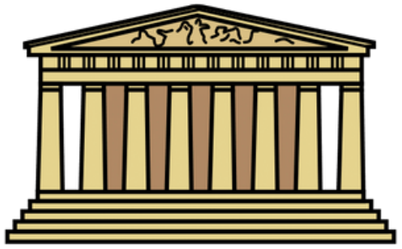

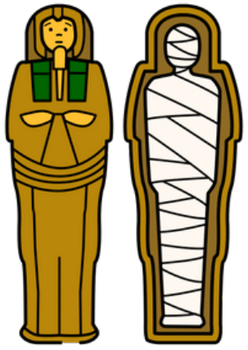

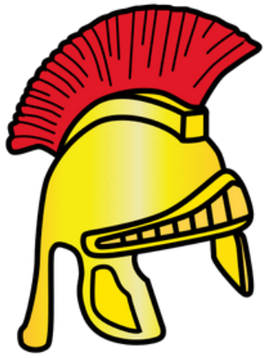

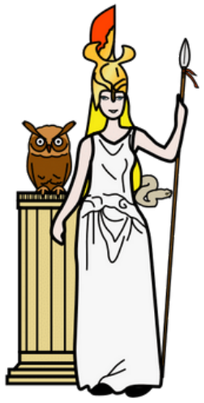

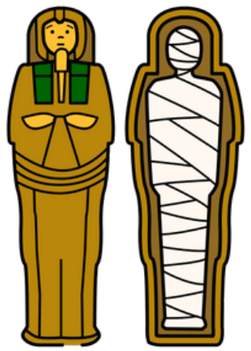

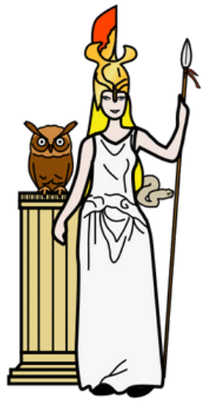

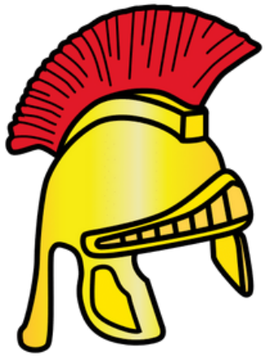

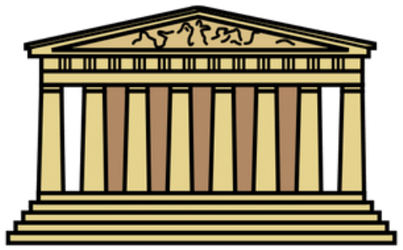

Autora: @teacherinapuros Autor pictogramas: Sergio Palao. Origen: ARASAAC (http://www.arasaac.org). Licencia: CC (BY-NC-SA). Propiedad: Gobierno de Aragón (España)

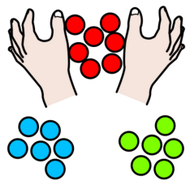

Agrupa los cascos romanos según el número y el color

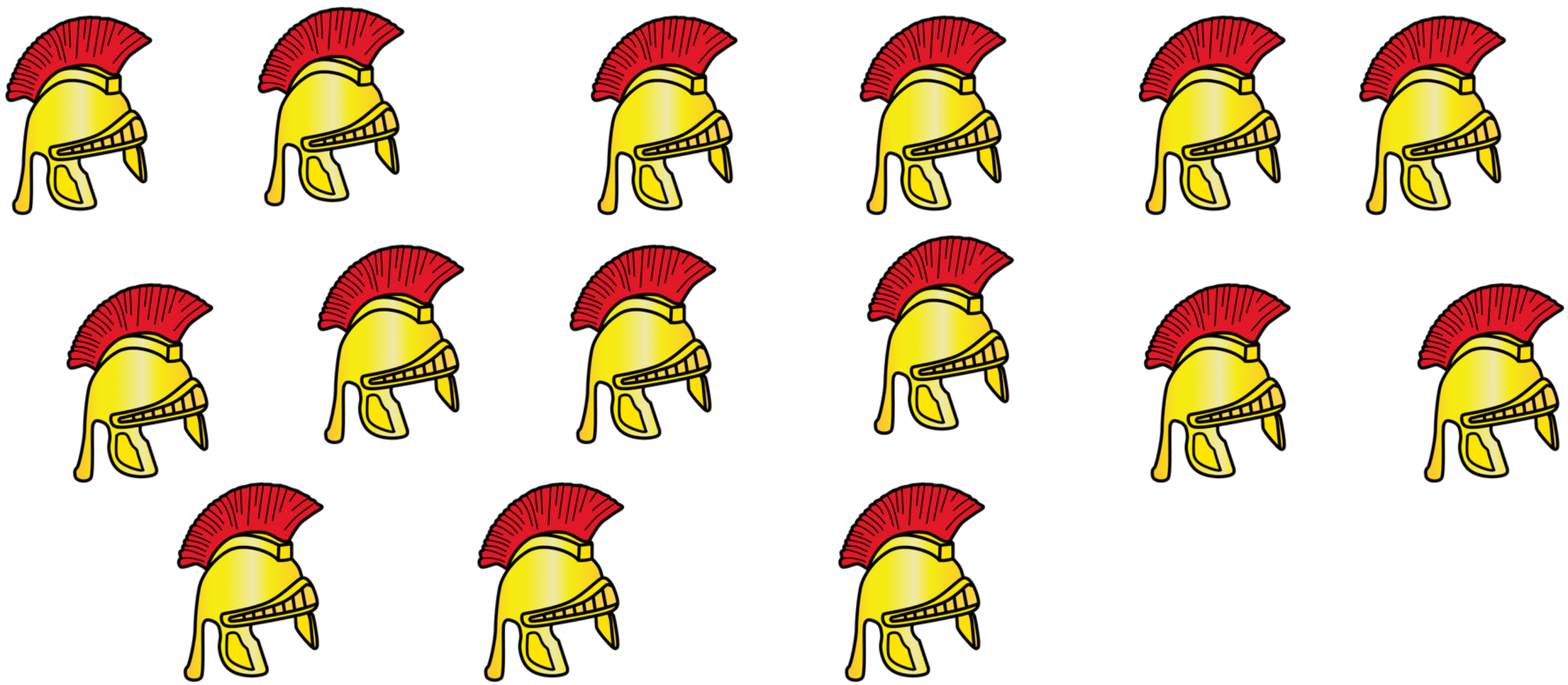

4 3 2 5 1

Autora: @teacherinapuros Autor pictogramas: Sergio Palao. Origen: ARASAAC (http://www.arasaac.org). Licencia: CC (BY-NC-SA). Propiedad: Gobierno de Aragón (España)

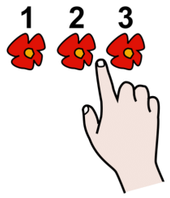

Cuenta cuántos hay de cada

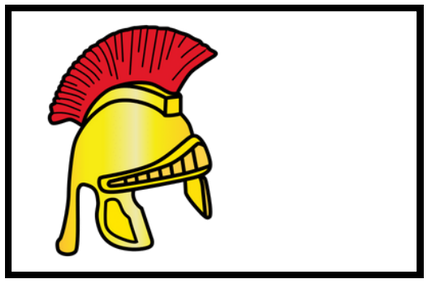

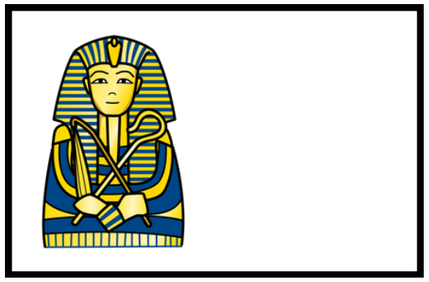

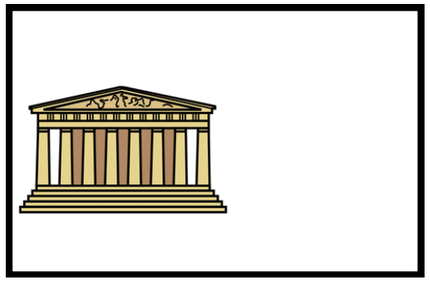

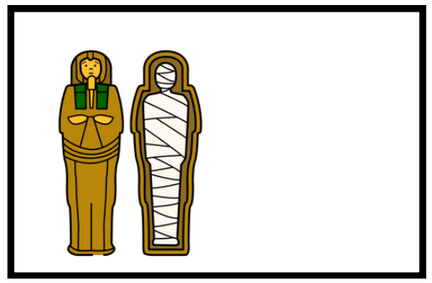

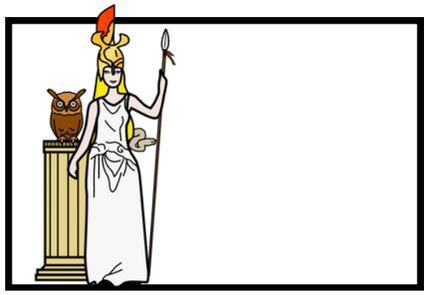

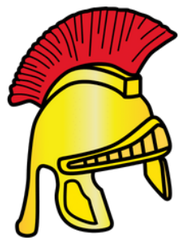

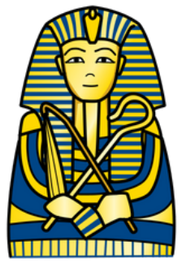

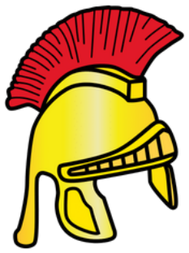

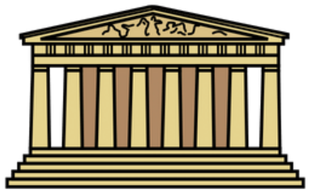

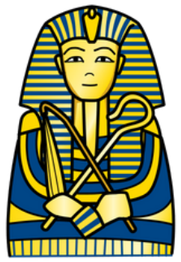

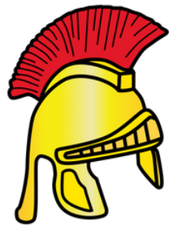

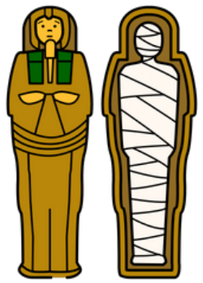

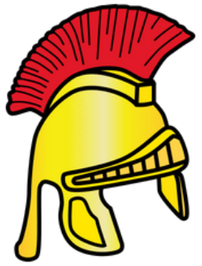

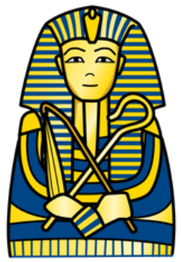

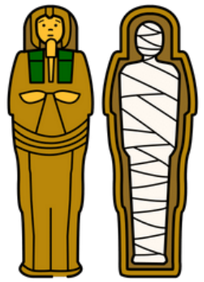

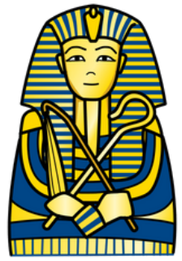

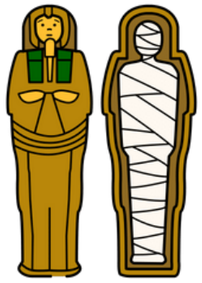

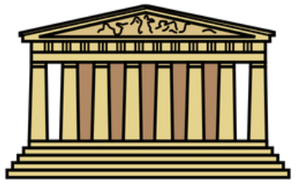

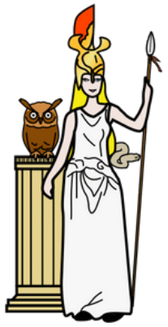

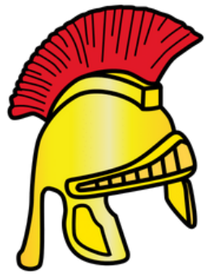

Autora: @teacherinapuros Autor pictogramas: Sergio Palao. Origen: ARASAAC (http://www.arasaac.org). Licencia: CC (BY-NC-SA). Propiedad: Gobierno de Aragón (España)

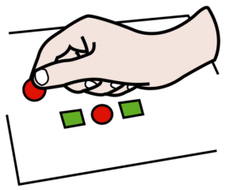

Decora el casco romano con gomets

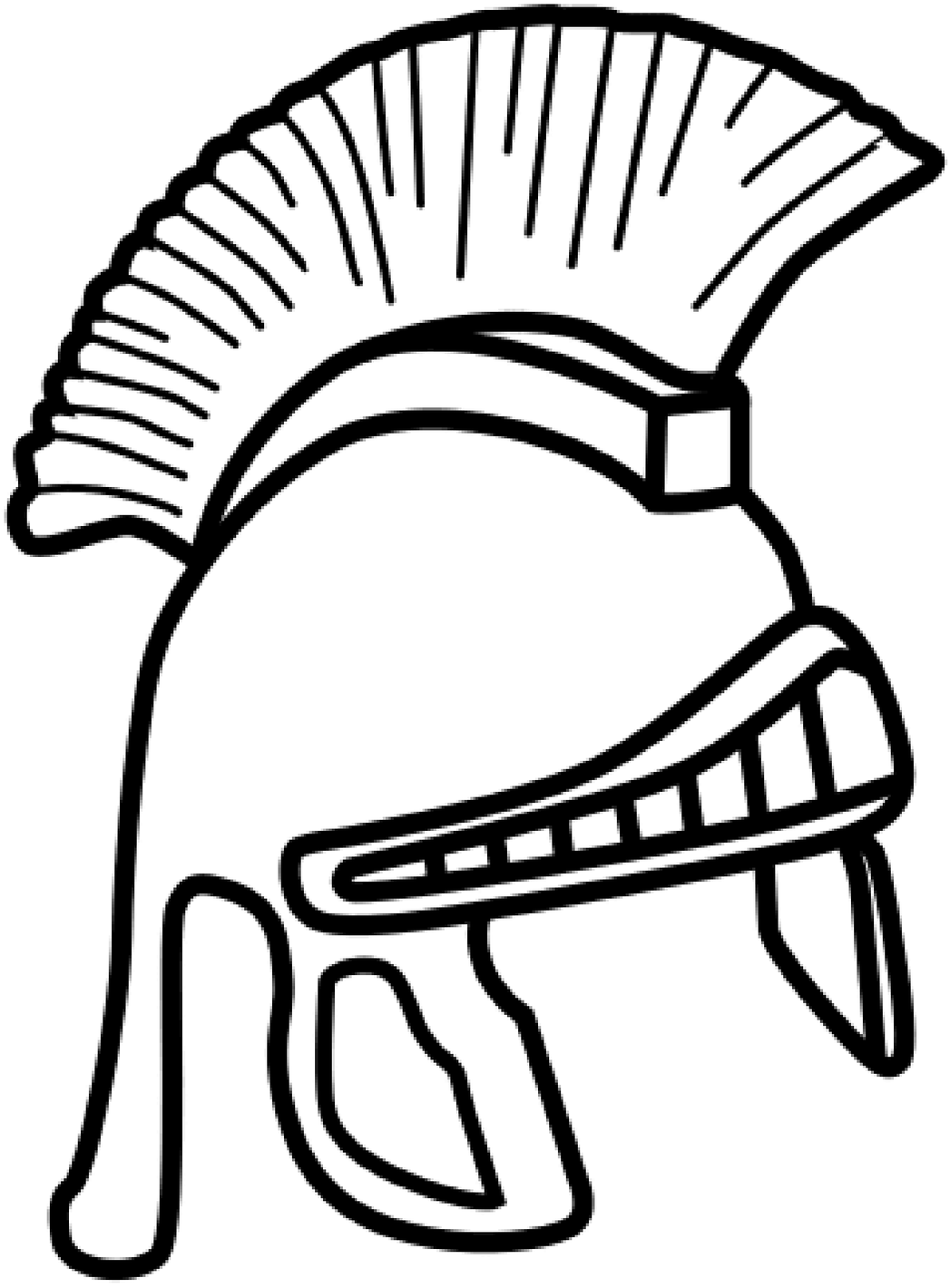

Autora: @teacherinapuros Autor pictogramas: Sergio Palao. Origen: ARASAAC (http://www.arasaac.org). Licencia: CC (BY-NC-SA). Propiedad: Gobierno de Aragón (España)

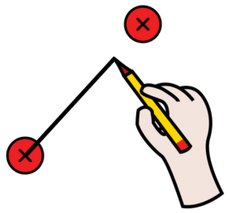

Une cada elemento con su pareja

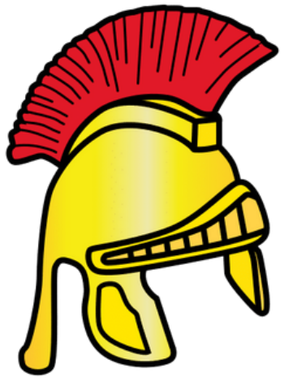

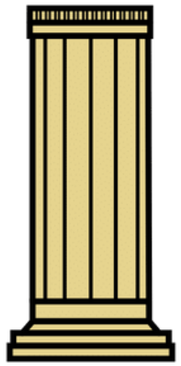

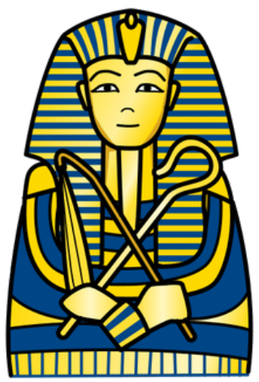

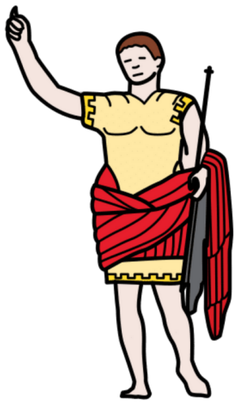

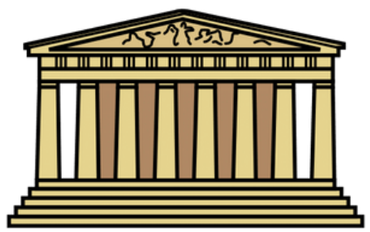

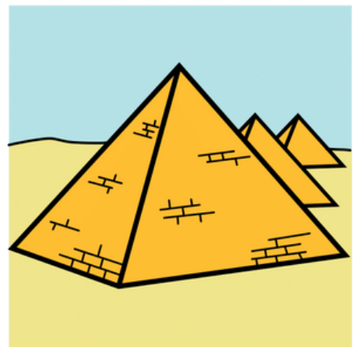

Autora: @teacherinapuros Autor pictogramas: Sergio Palao. Origen: ARASAAC (http://www.arasaac.org). Licencia: CC (BY-NC-SA). Propiedad: Gobierno de Aragón (España)

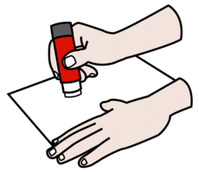

Pega las palabras dónde corresponda

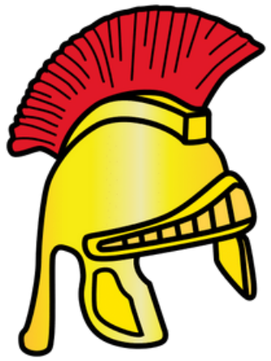

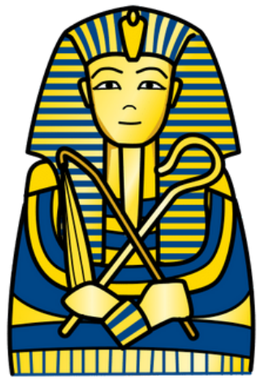

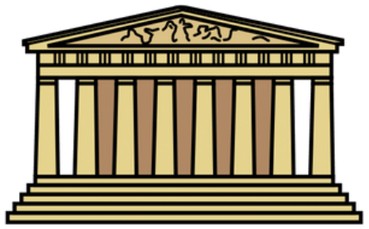

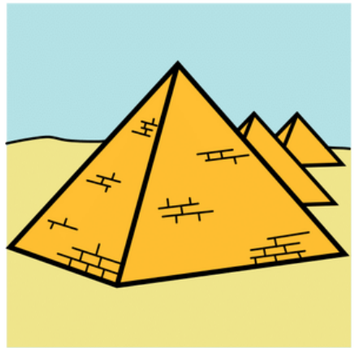

Autora: @teacherinapuros Autor pictogramas: Sergio Palao. Origen: ARASAAC (http://www.arasaac.org). Licencia: CC (BY-NC-SA). Propiedad: Gobierno de Aragón (España)

Pega las palabras dónde corresponda

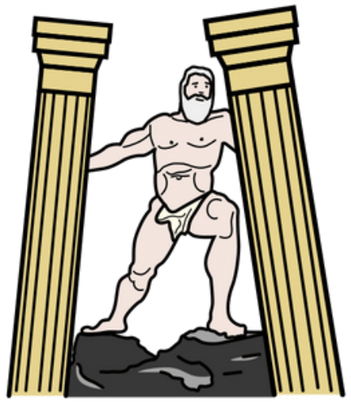

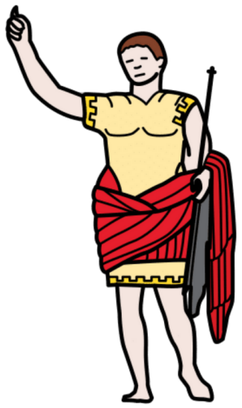

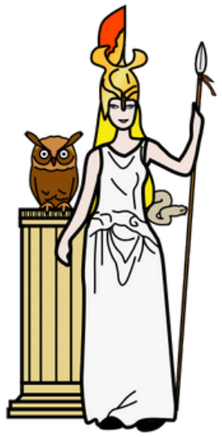

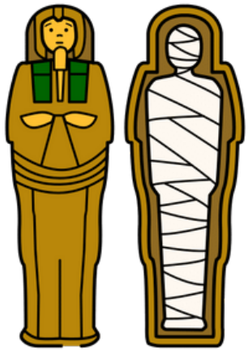

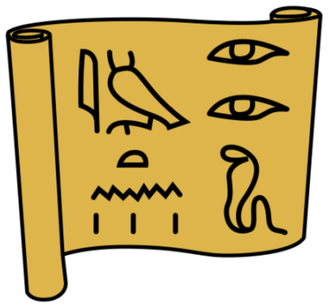

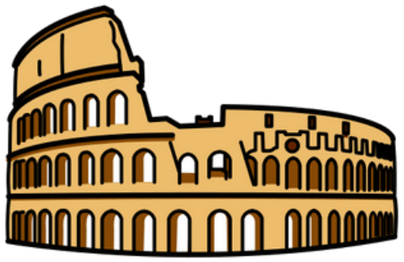

Autora: @teacherinapuros Autor pictogramas: Sergio Palao. Origen: ARASAAC (http://www.arasaac.org). Licencia: CC (BY-NC-SA). Propiedad: Gobierno de Aragón (España)

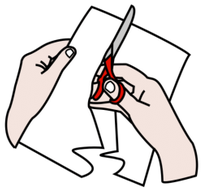

Recorta las palabras

PIRÁMIDE	COLISEO
ROMANO	FARAÓN
JEROGLÍFICO	TEMPLO
MOMIA	DIOSA
DIOS GRIEGO	CASCO ROMANO

Autora: @teacherinapuros Autor pictogramas: Sergio Palao. Origen: ARASAAC (http://www.arasaac.org). Licencia: CC (BY-NC-SA). Propiedad: Gobierno de Aragón (España)

Monta el puzzle

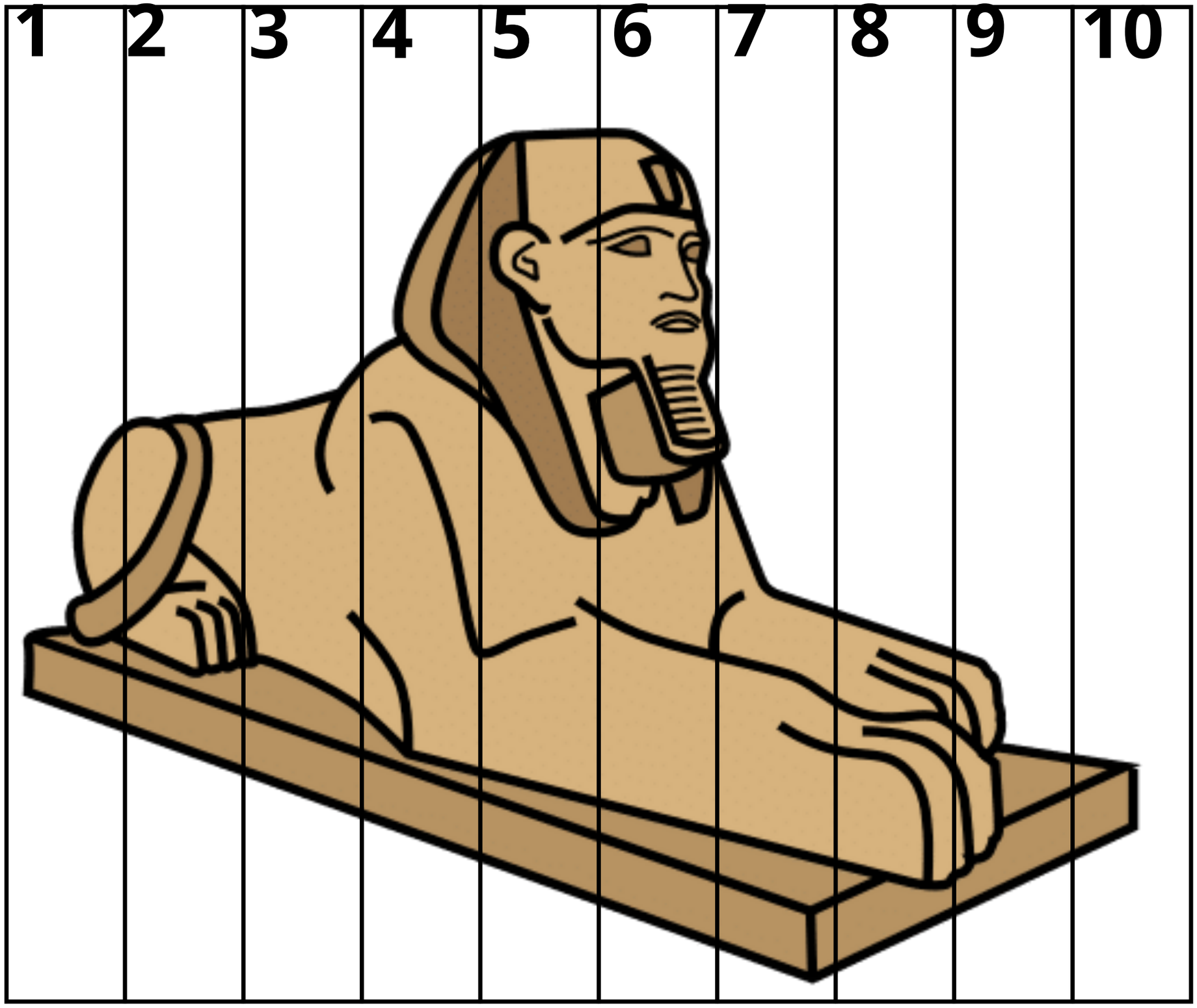

Autora: @teacherinapuros Autor pictogramas: Sergio Palao. Origen: ARASAAC (http://www.arasaac.org). Licencia: CC (BY-NC-SA). Propiedad: Gobierno de Aragón (España)

Autora: @teacherinapuros Autor pictogramas: Sergio Palao. Origen: ARASAAC (http://www.arasaac.org). Licencia: CC (BY-NC-SA). Propiedad: Gobierno de Aragón (España)